Name : _____

Skip Count - 6s to 12s

Sheet 5

Skip count to fill in the missing numbers.

1)

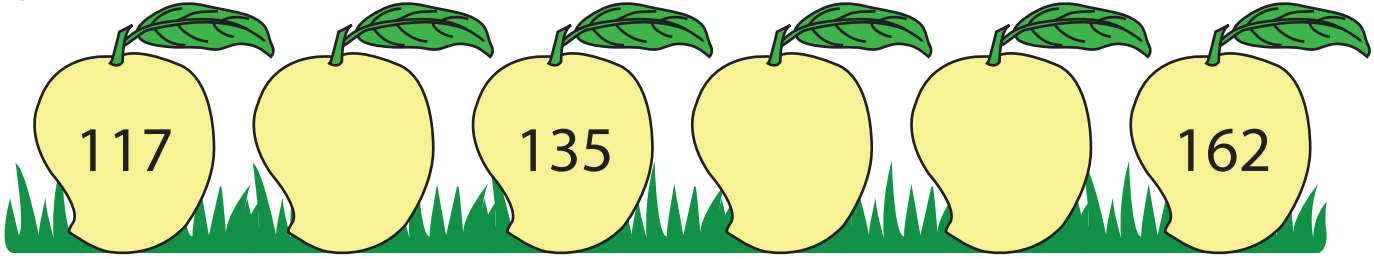

2)

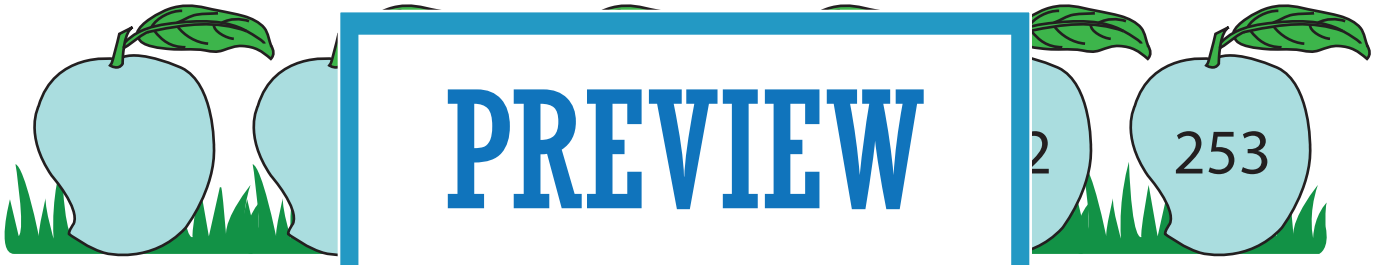

3)

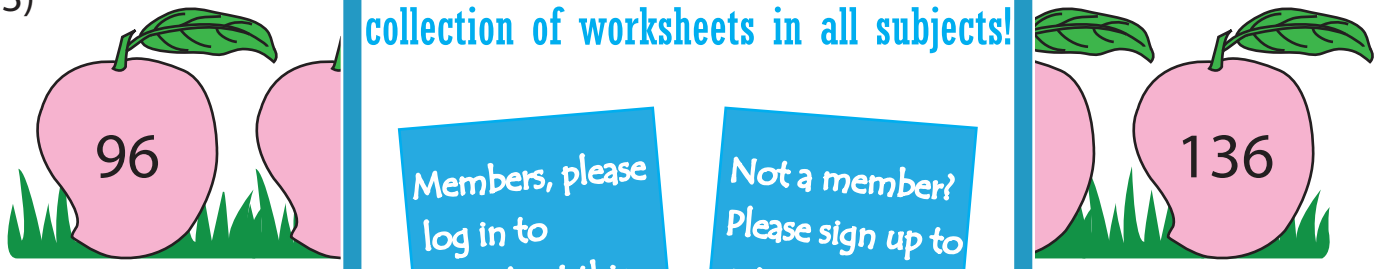

4)

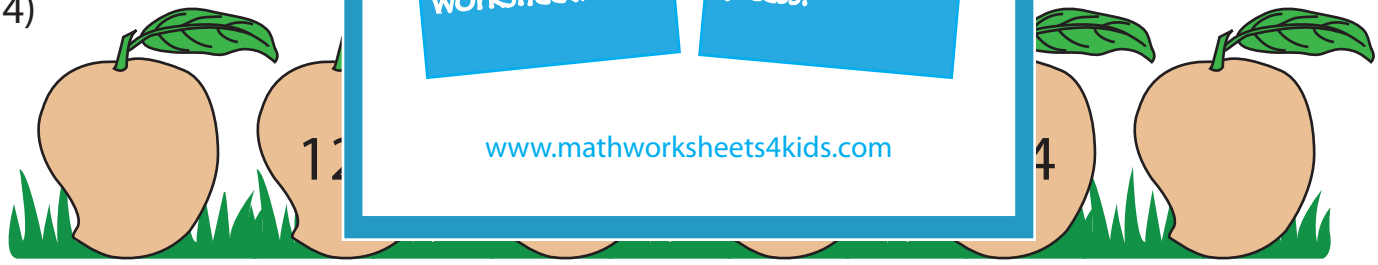

5)

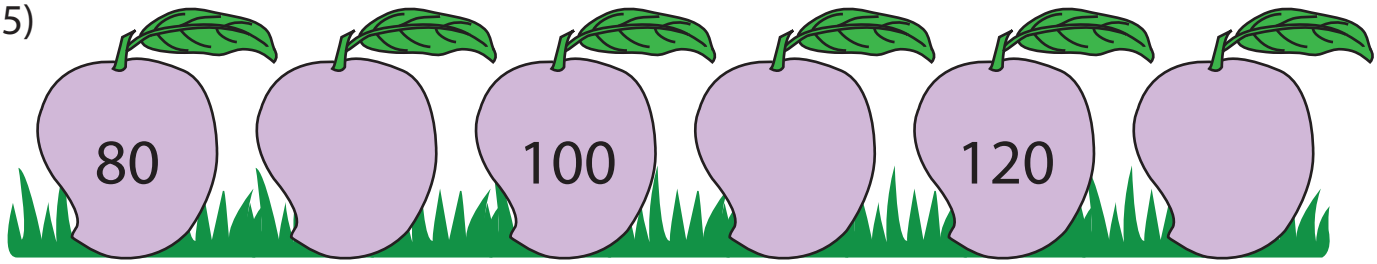

PREVIEW

Gain complete access to the largest collection of worksheets in all subjects!

Members, please log in to download this worksheet.

Not a member? Please sign up to gain complete access.

www.mathworksheets4kids.com

Name : _____

Answer Key

Skip Count - 6s to 12s

Sheet 5

Skip count to fill in the missing numbers.

1)

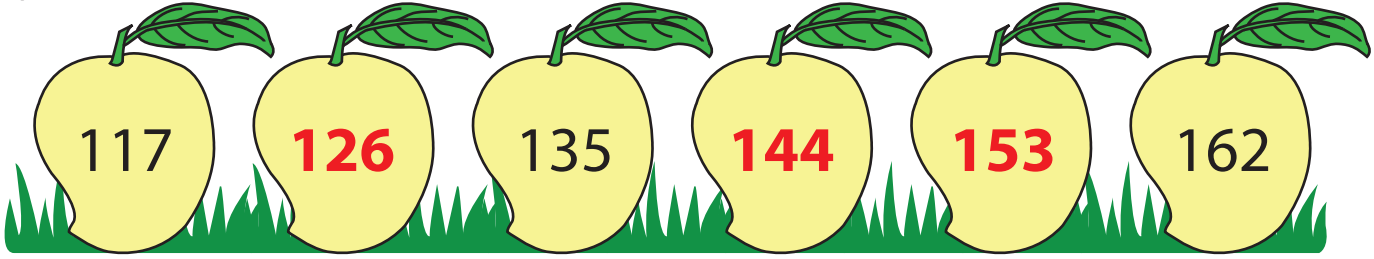

2)

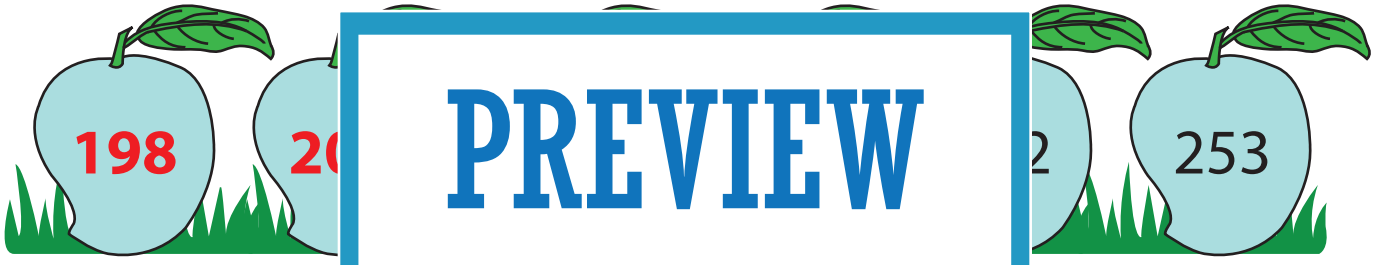

3)

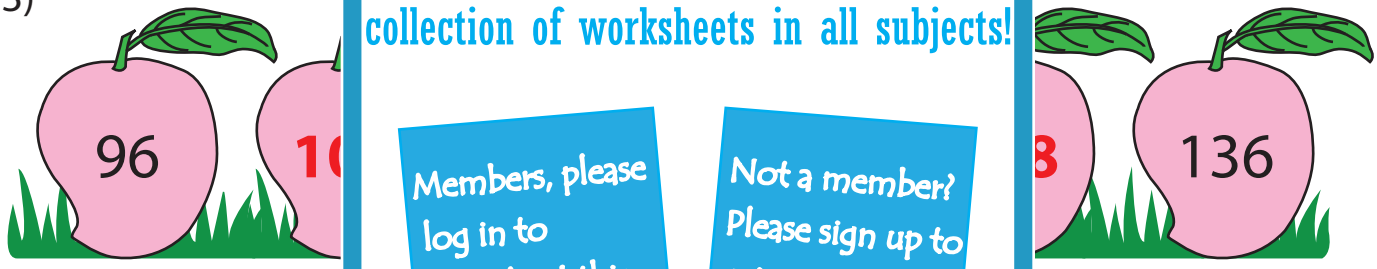

4)

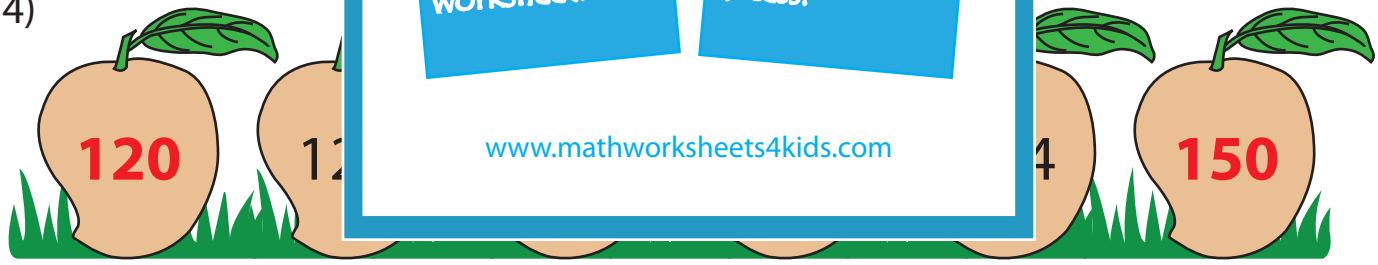

5)

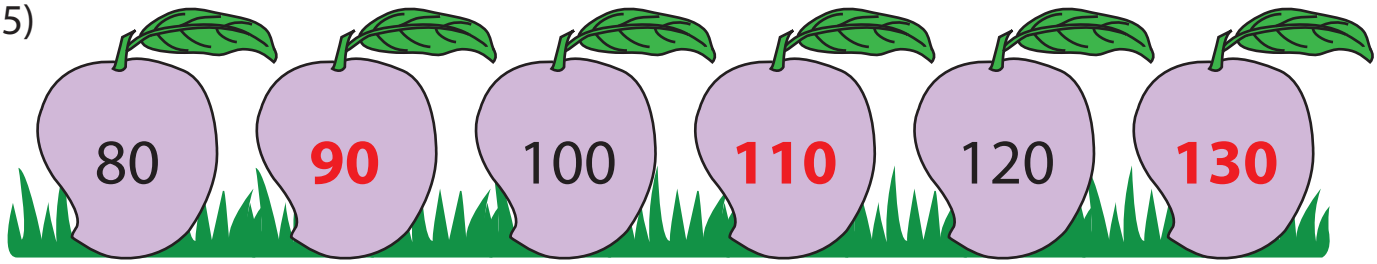

PREVIEW

Gain complete access to the largest collection of worksheets in all subjects!

Members, please log in to download this worksheet.

Not a member? Please sign up to gain complete access.

www.mathworksheets4kids.com