Name : _____

# Faces, Edges, and Vertices

Complete the table.

| Shapes | Number of Faces | Number of Edges | Number of Vertices |
|---|---|---|---|
| 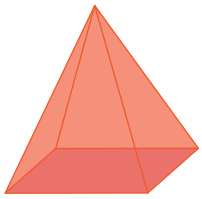 rectangular pyramid | | | |
| 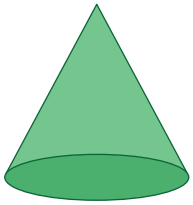 cone | | | |
| 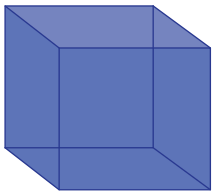 cube | | | |
| 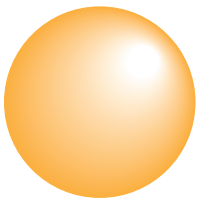 sphere | | | |
| 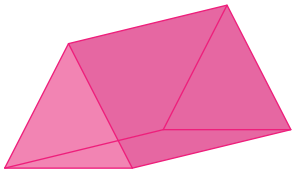 triangular prism | | | |
| 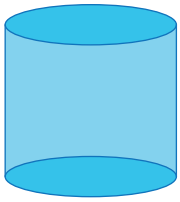 cylinder | | | |

Answer key

# Faces, Edges, and Vertices

Complete the table.

| Shapes | Number of Faces | Number of Edges | Number of Vertices |
|---|---|---|---|
| 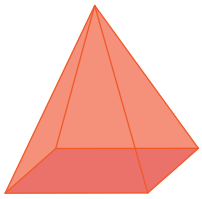 rectangular pyramid | 5 | 8 | 5 |
| 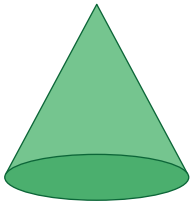 cone | 2 | 1 | 1 |
| 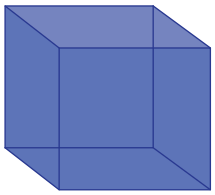 cube | 6 | 12 | 8 |
| 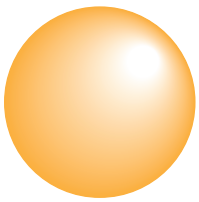 sphere | 1 | 0 | 0 |
| 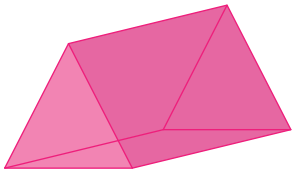 triangular prism | 5 | 9 | 6 |
| 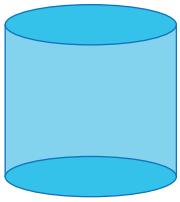 cylinder | 3 | 2 | 0 |