Name : _____

# Using Perspective

Shade the front view, top view, and side view (right or left) of each solid shape.

1)

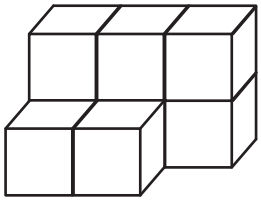

| Front View | Top View | Right Side View |
|---|---|---|
| | | |

2)

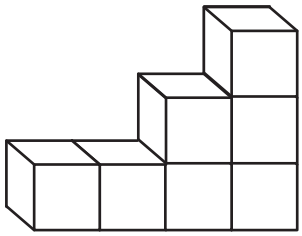

| Top View |
|---|
| |

3)

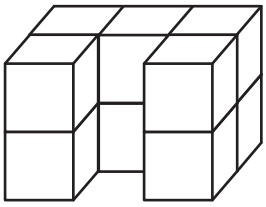

| Right side View |
|---|
| |

4)

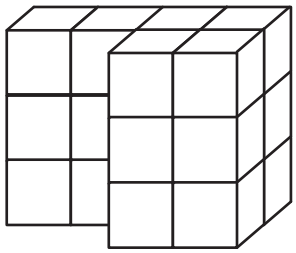

| Right side View | Top View | Front View |
|---|---|---|
| | | |

PREVIEW

Gain complete access to the largest collection of worksheets in all subjects!

Members, please log in to download this worksheet.

Not a member? Please sign up to gain complete access.

www.mathworksheets4kids.com

Name : _____

**Answer key**

# Using Perspective

Shade the front view, top view, and side view (right or left) of each solid shape.

1)

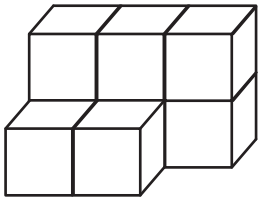

| Front View | Top View | Right Side View |
|---|---|---|
| 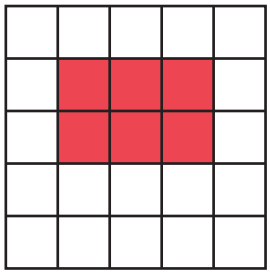 | 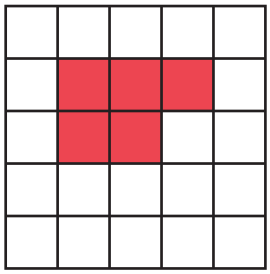 | 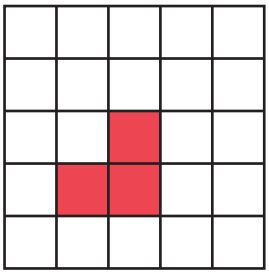 |

2)

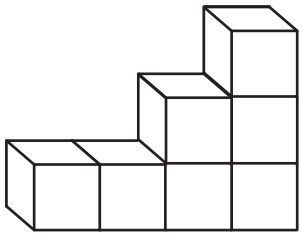

| Top View |
|---|
| 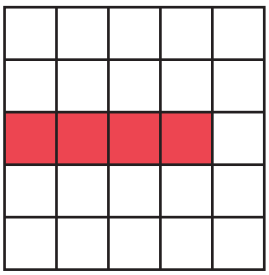 |

3)

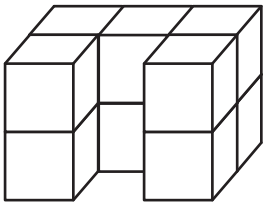

| Right side View |
|---|
| 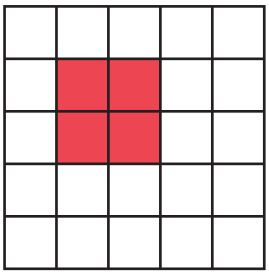 |


PREVIEW

Gain complete access to the largest collection of worksheets in all subjects!

Members, please log in to download this worksheet.

Not a member? Please sign up to gain complete access.

www.mathworksheets4kids.com


4)

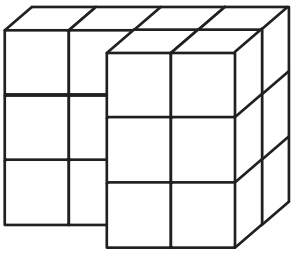

| Right side View | Top View | Front View |
|---|---|---|
| 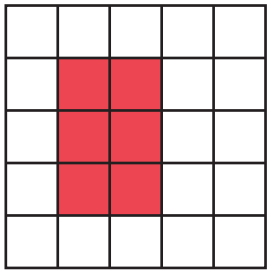 | 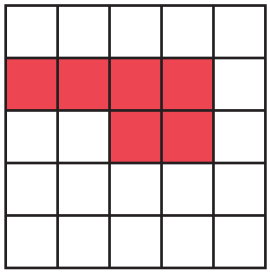 | 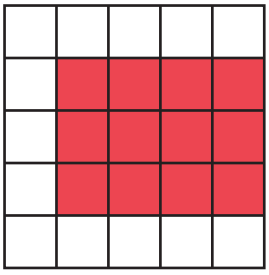 |