Name : _____ Score : _____

Multiple Responses

Sheet 1

Identify the correct subtraction sentences that equal the number displayed on each star.

1)

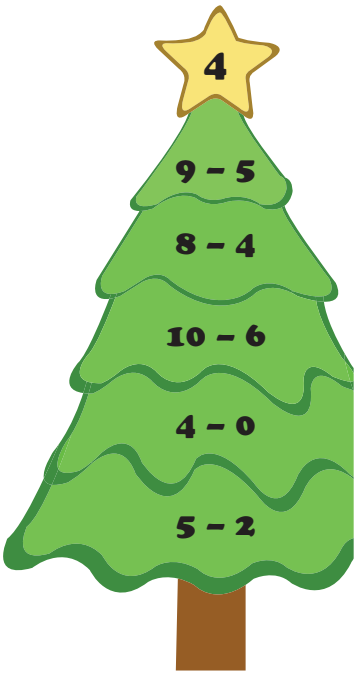

2)

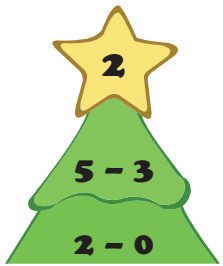

3)

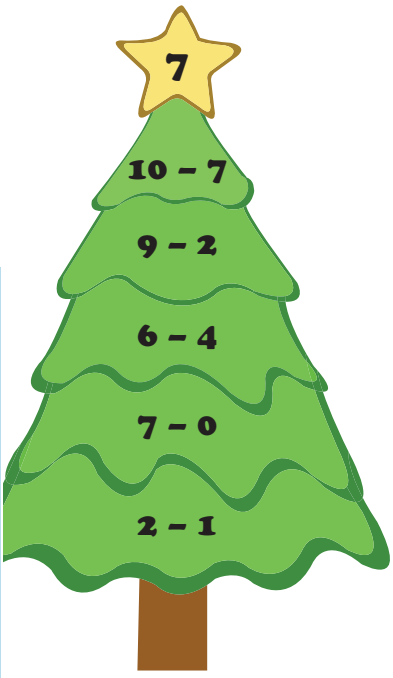

PREVIEW

Gain complete access to the largest collection of worksheets in all subjects!

Members, please log in to download this worksheet.

Not a member? Please sign up to gain complete access.

www.mathworksheets4kids.com

4)

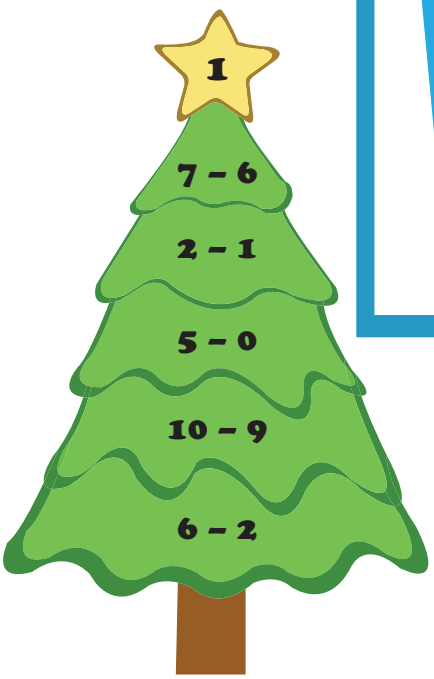

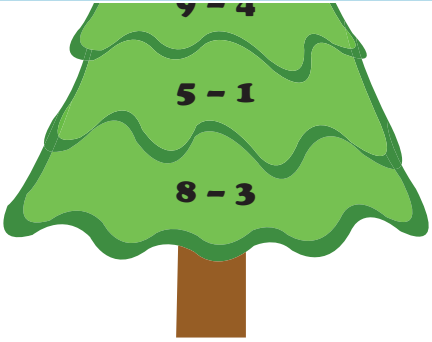

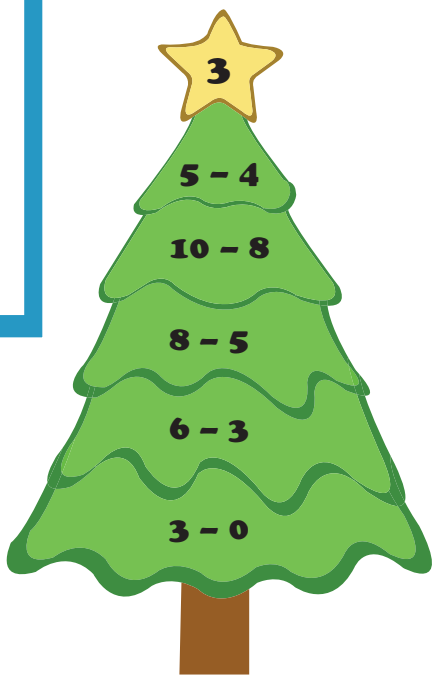

Name : _____ Score : _____

Answer key

Multiple Responses

Sheet 1

Identify the correct subtraction sentences that equal the number displayed on each star.

1)

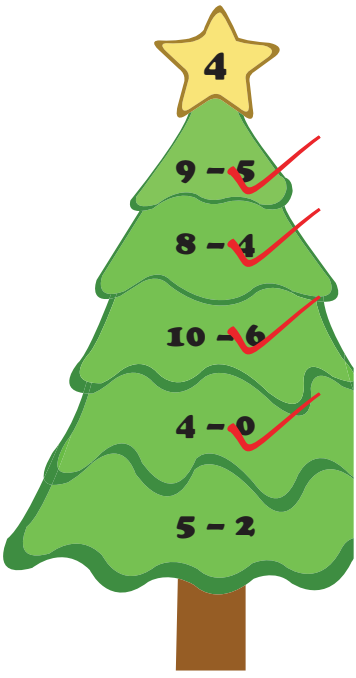

2)

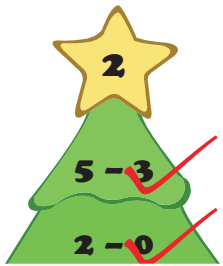

3)

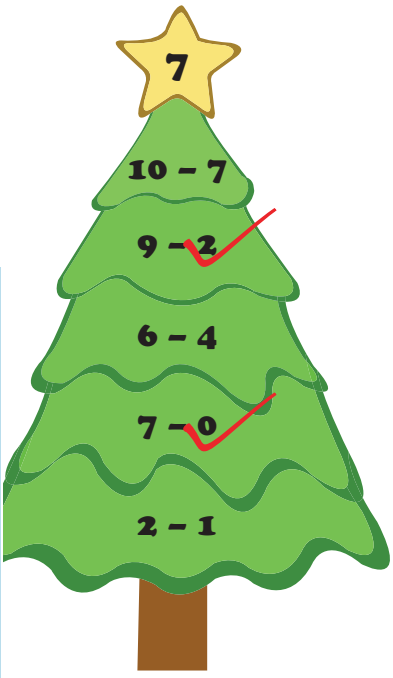

PREVIEW

Gain complete access to the largest collection of worksheets in all subjects!

Members, please log in to download this worksheet.

Not a member? Please sign up to gain complete access.

www.mathworksheets4kids.com

4)

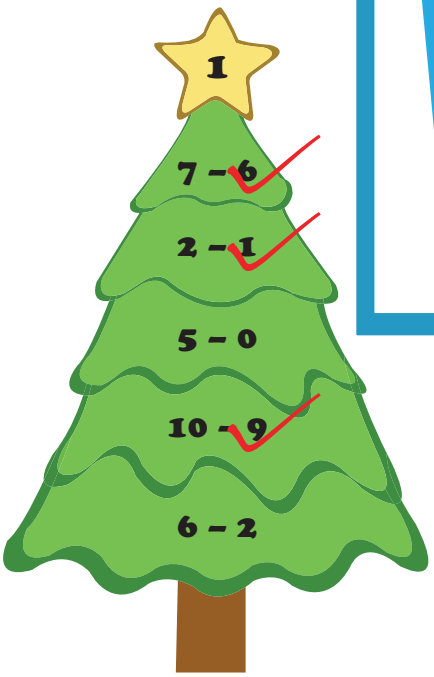

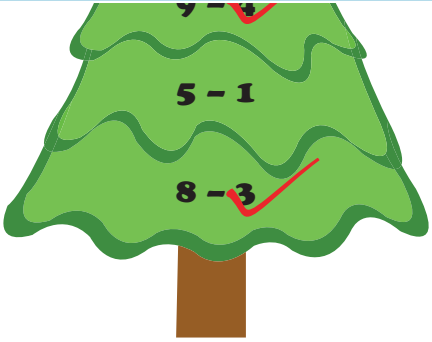

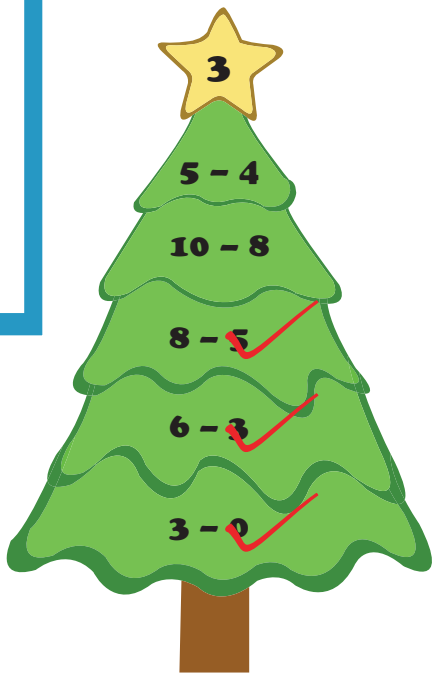