Name : _____ Score : _____

Subtraction Facts

Sheet 2

Write any 6 subtraction sentences that equals the numbers displayed on each flower.

1)

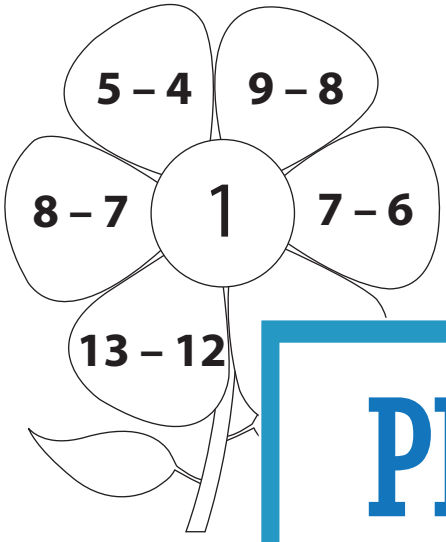

2)

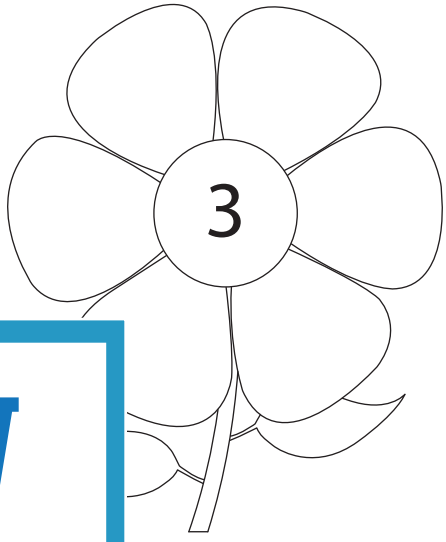

3)

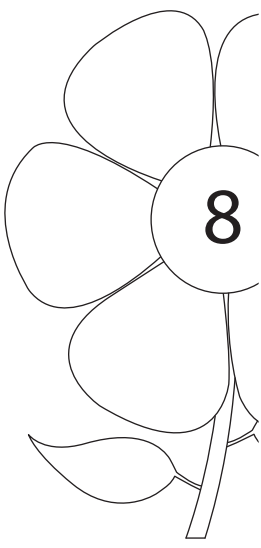

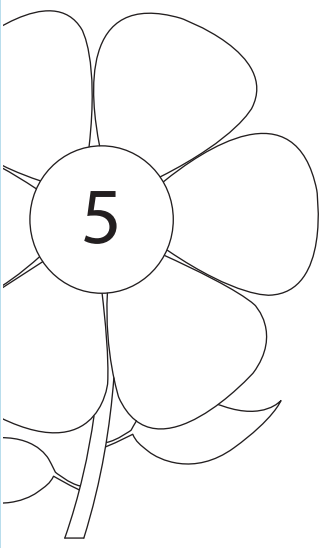

5)

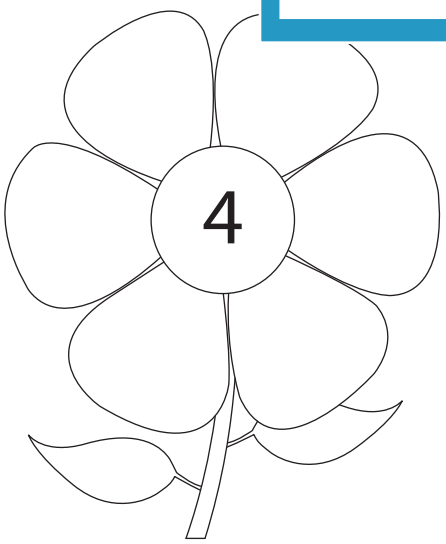

6)

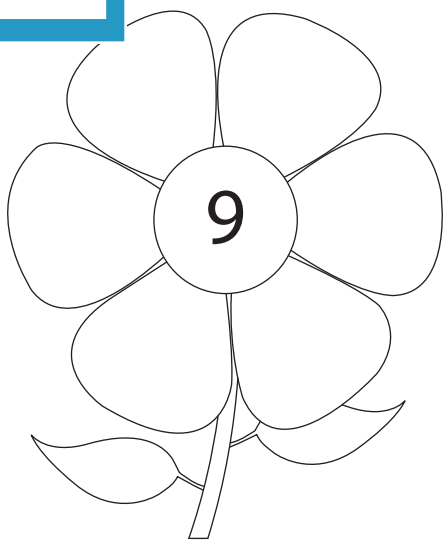

PREVIEW

Gain complete access to the largest collection of worksheets in all subjects!

Members, please log in to download this worksheet.

Not a member? Please sign up to gain complete access.

www.mathworksheets4kids.com

Name : _____ **Answer key** Score : _____

Subtraction Facts

Sheet 2

Write any 6 subtraction sentences that equals the numbers displayed on each flower. (Answers may vary)

1)

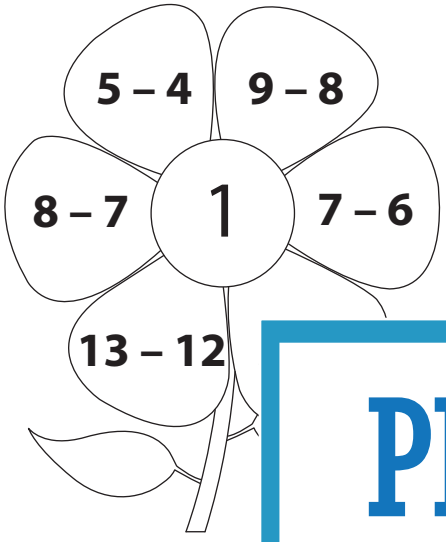

2)

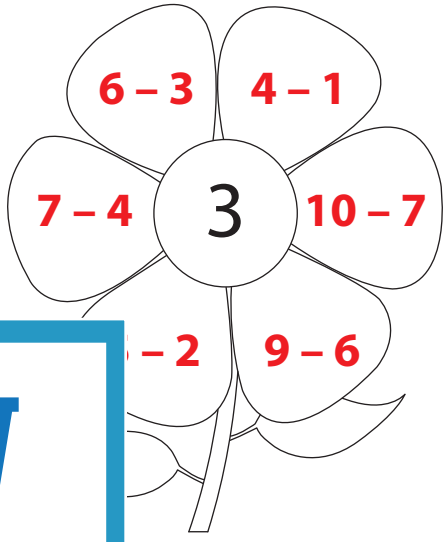

3)

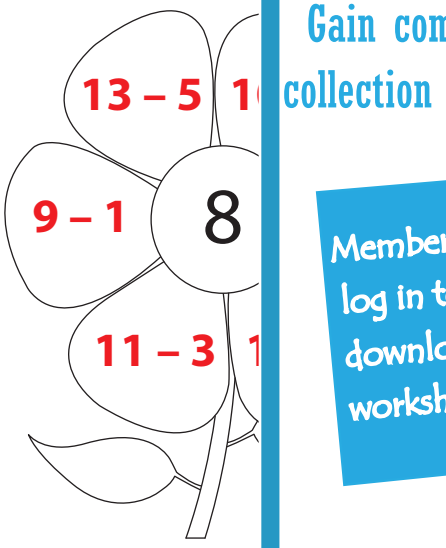

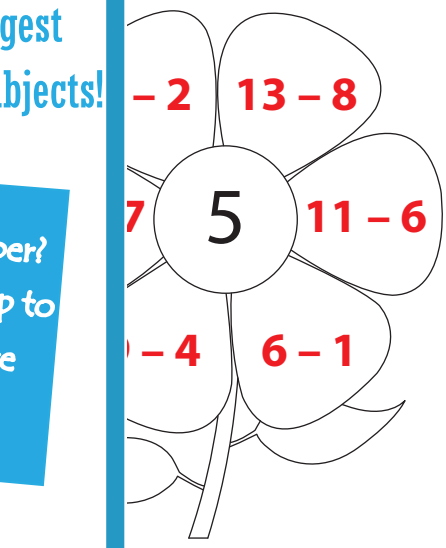

PREVIEW

Gain complete access to the largest collection of worksheets in all subjects!

Members, please log in to download this worksheet.

Not a member? Please sign up to gain complete access.

www.mathworksheets4kids.com

5)

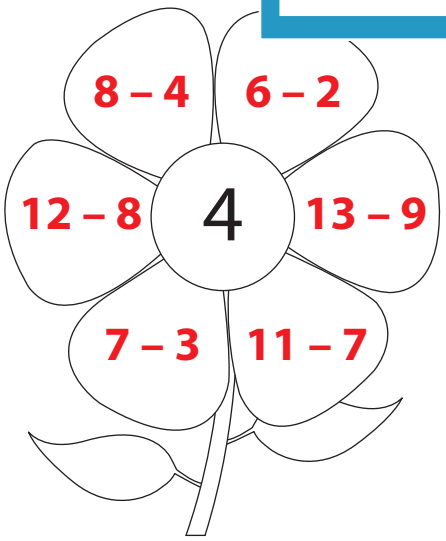

6)

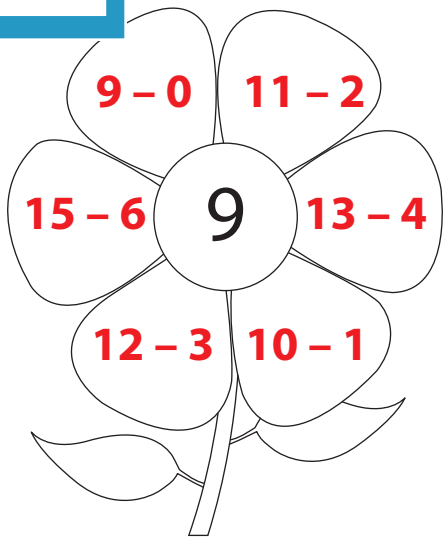