Name : _____ Score : _____

Subtraction Facts

Sheet 3

Write any 6 subtraction sentences that equals the numbers displayed on each flower.

1)

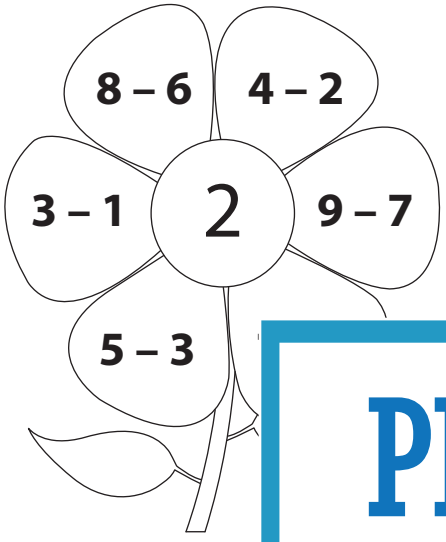

2)

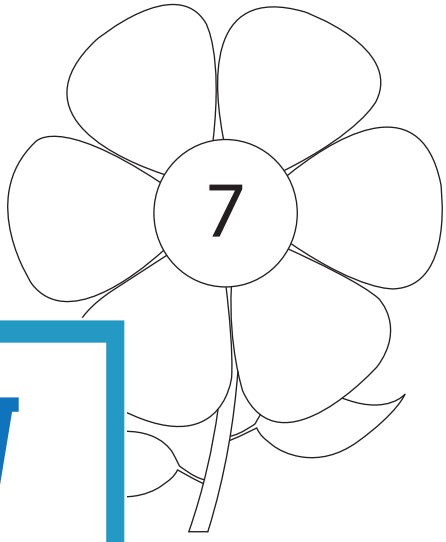

3)

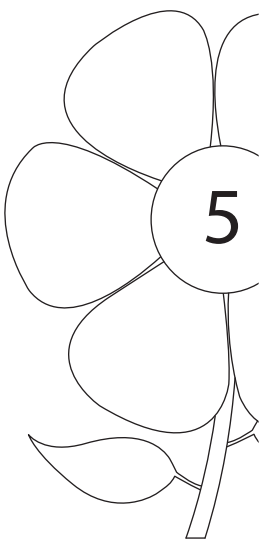

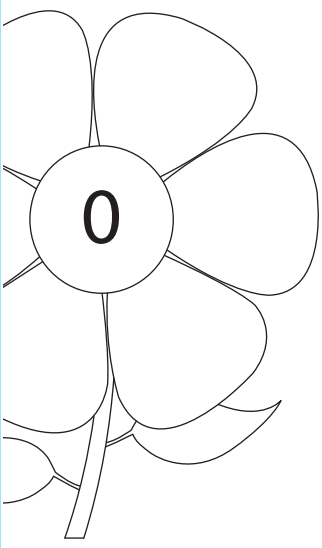

PREVIEW

Access the largest collection of worksheets for just $19.95 per year!

Members, please log in to download this worksheet.

Log in

Not a member? Please sign up to gain complete access.

Sign up

www.mathworksheets4kids.com

5)

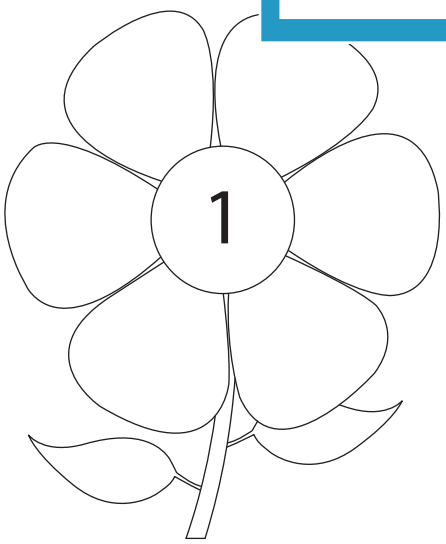

6)

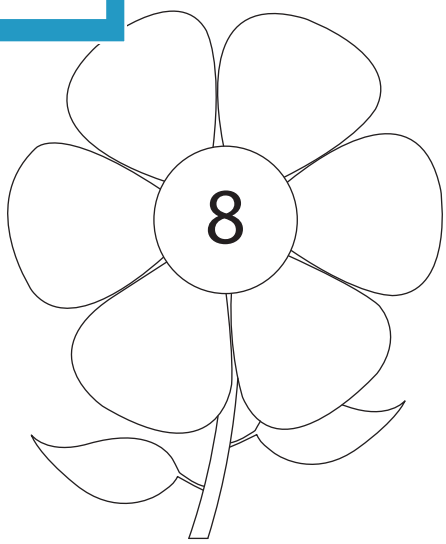

Name : _____ **Answer key** Score : _____

Subtraction Facts

Sheet 3

Write any 6 subtraction sentences that equals the numbers displayed on each flower. (Answers may vary)

1)

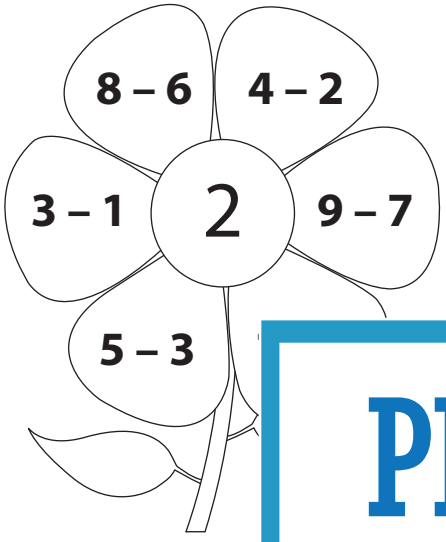

2)

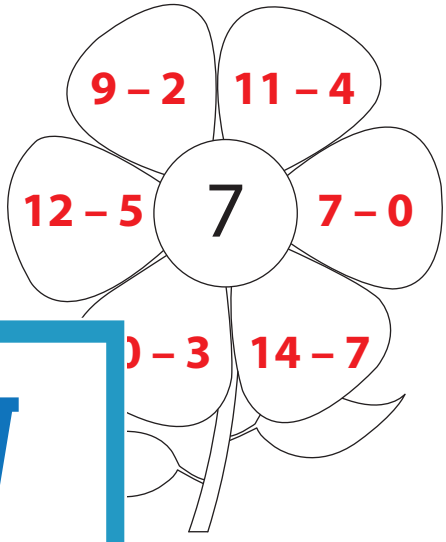

3)

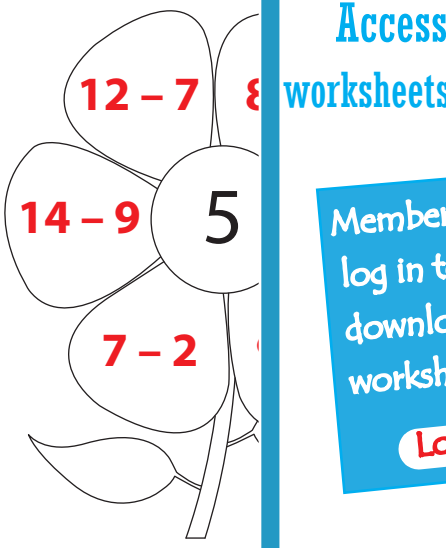

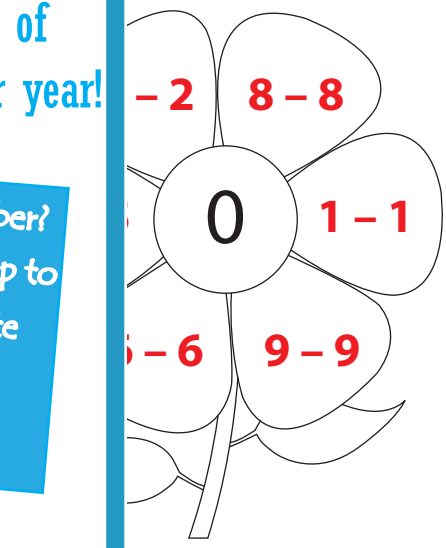

PREVIEW

Access the largest collection of worksheets for just **$19.95** per year!

Members, please log in to download this worksheet.

Log in

Not a member? Please sign up to gain complete access.

Sign up

www.mathworksheets4kids.com

5)

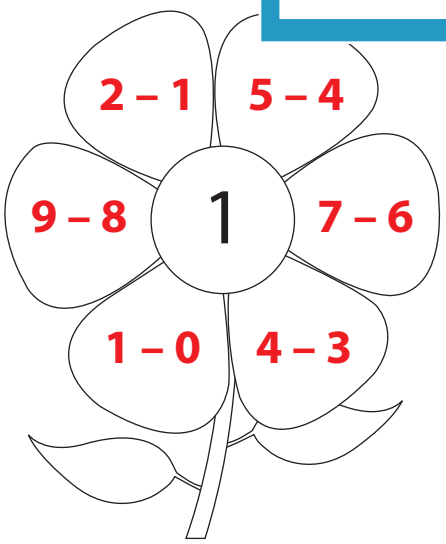

6)

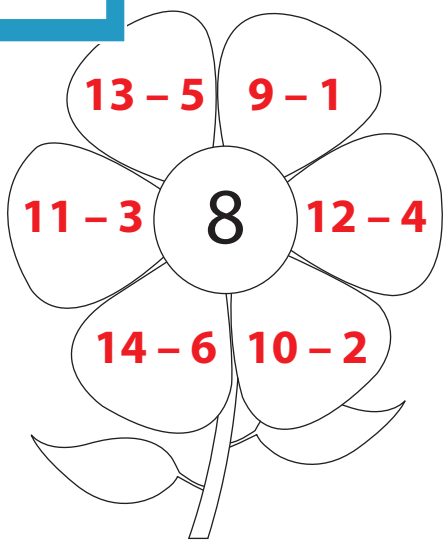