Name : _____ Score : _____

Subtraction Sentence

Subtraction within 10: S1

Write subtraction sentences based on the number of items displayed in each row.

1) 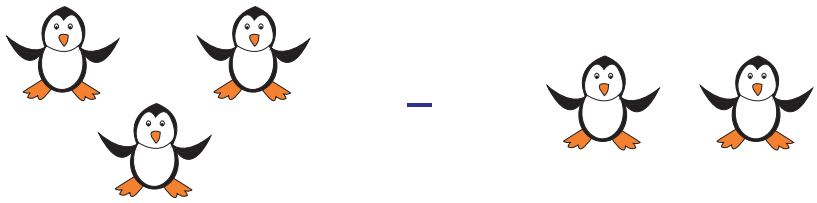

_____ − _____ − _____ = _____

2) 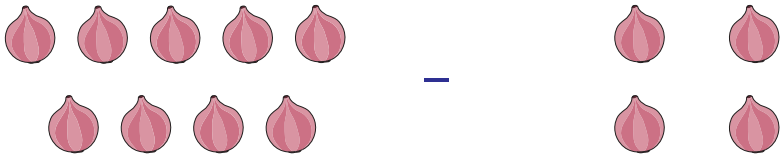

_____ − _____ − _____ = _____

3) 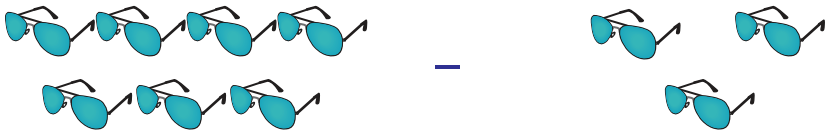

_____ − _____ − _____ = _____

4) 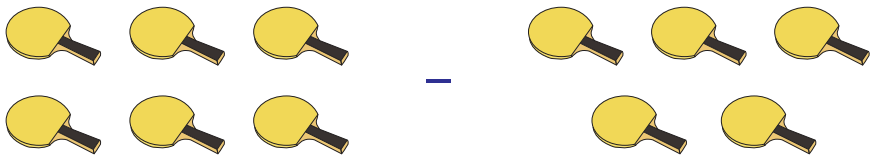

_____ − _____ − _____ = _____

5) 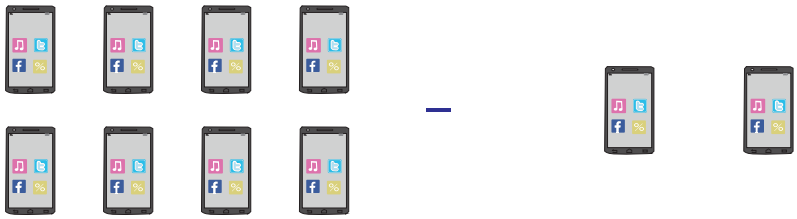

_____ − _____ − _____ = _____

Name : _____ Score : _____

Answer key

Subtraction Sentence

Subtraction within 10: S1

Write subtraction sentences based on the number of items displayed in each row.

1) 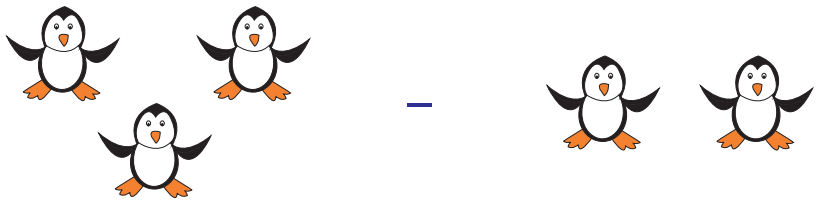

3 – 2 = 1

2) 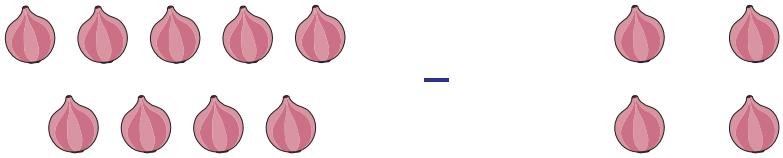

9 – 4 = 5

3) 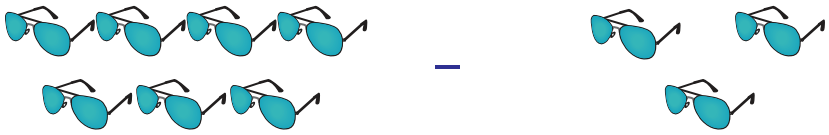

7 – 3 = 4

4) 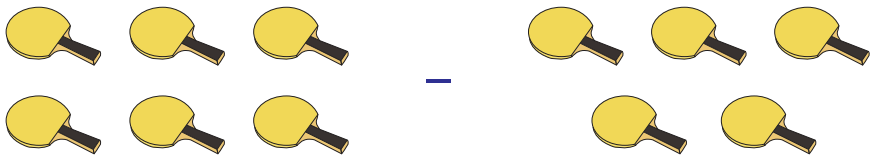

6 – 5 = 1

5) 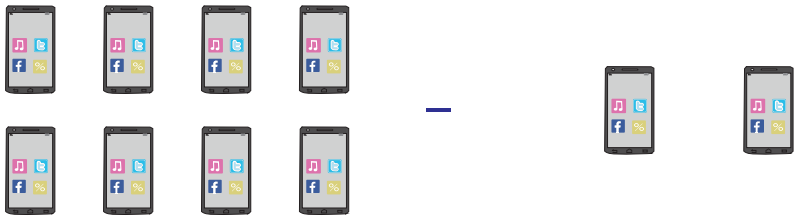

8 – 2 = 6