Name : _____ Score : _____

Subtraction Sentence

Subtraction within 20: S3

Write subtraction sentences based on the number of items displayed in each row.

1) 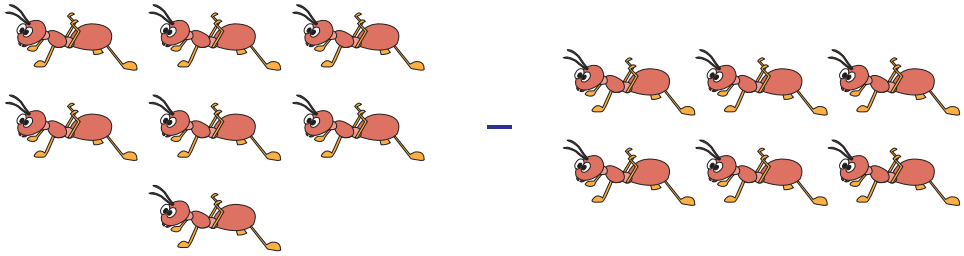

_____ – _____ = _____

2) 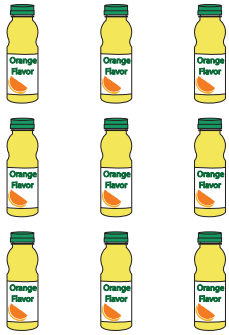

_____ = _____

3) 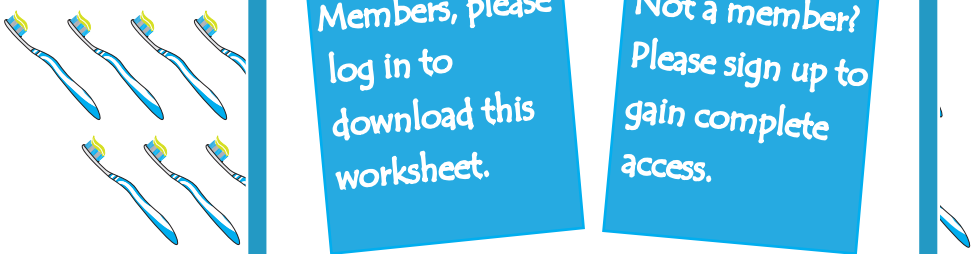

_____ = _____

PREVIEW

Gain complete access to the largest collection of worksheets in all subjects!

Members, please log in to download this worksheet.

Not a member? Please sign up to gain complete access.

www.mathworksheets4kids.com

4) 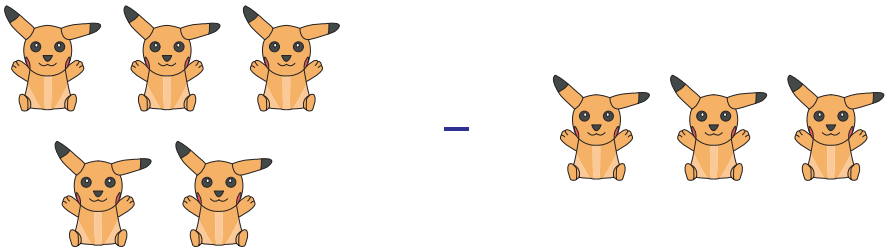

_____ – _____ = _____