Name : _____ Score : _____

Picture Subtraction

Fact6: S1

Cross out six items from each set given below. How many are left?

1)

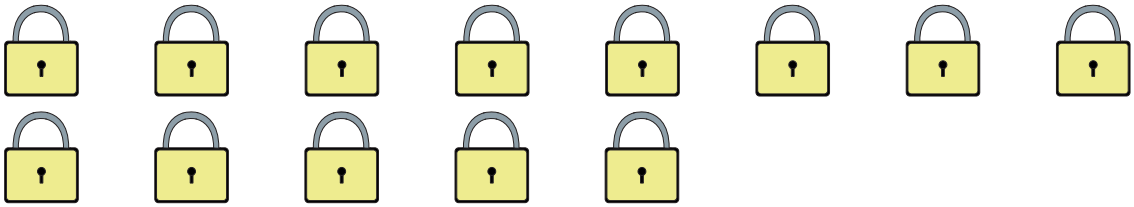

13 – 6 = _____

2)

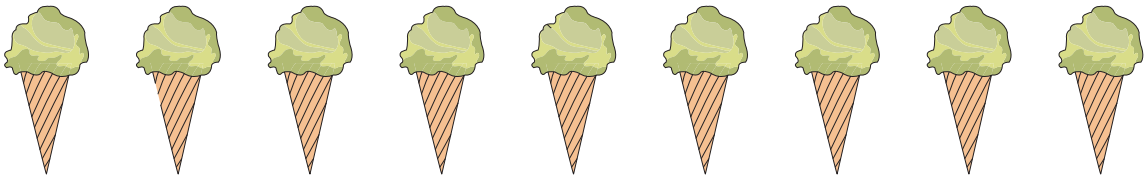

9 – 6 = _____

3)

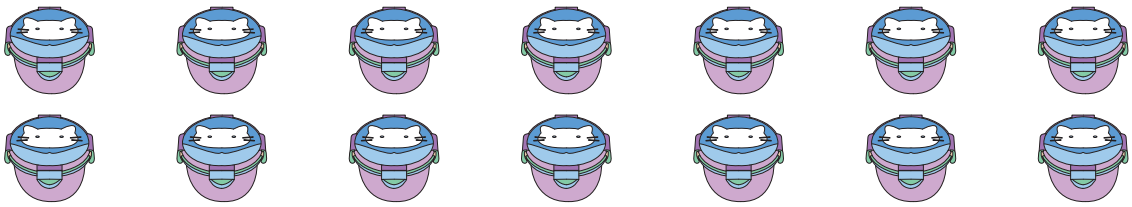

14 – 6 = _____

4)

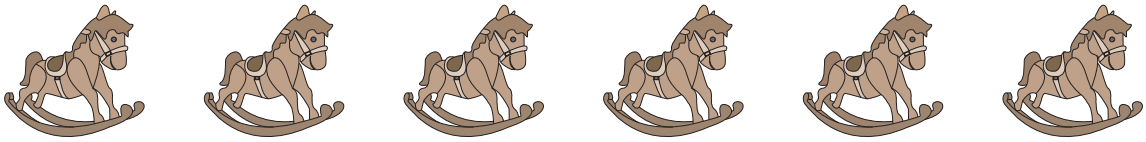

6 – 6 = _____

5)

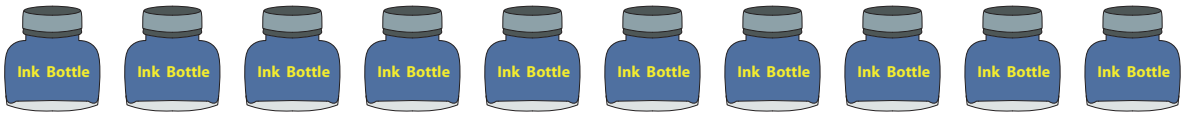

10 – 6 = _____

Name : _____ Score : _____

Answer key

Picture Subtraction

Fact6: S1

Cross out six items from each set given below. How many are left?

1)

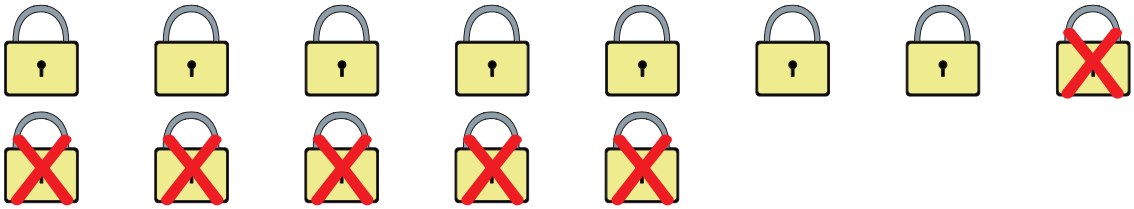

13 – 6 = **7**

2)

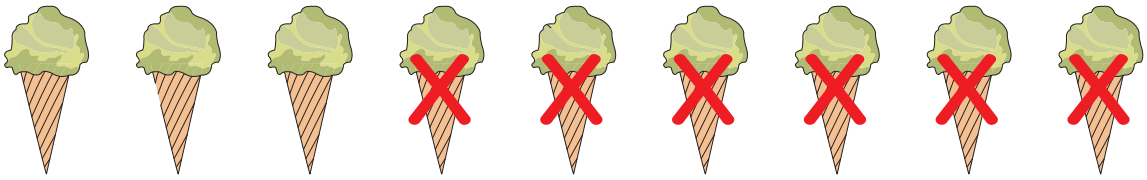

9 – 6 = **3**

3)

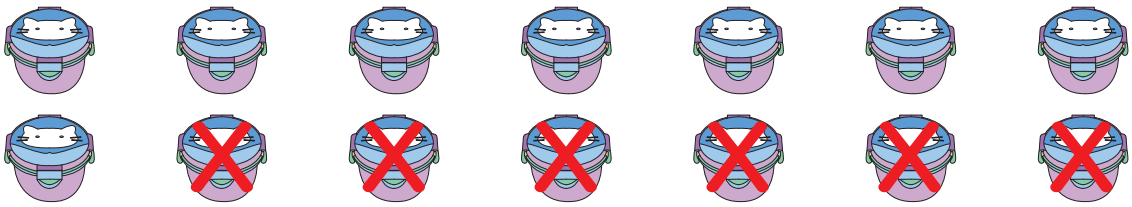

14 – 6 = **8**

4)

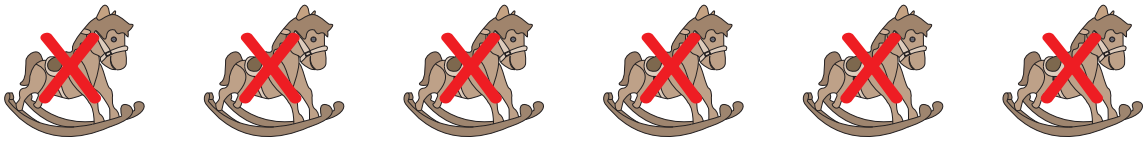

6 – 6 = **0**

5)

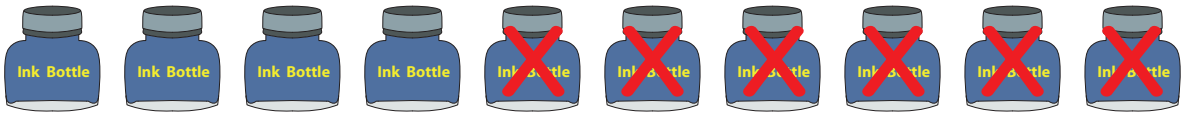

10 – 6 = **4**