Name : _____

Surface Area - Counting Squares

Sheet 2

Find the surface area of each prism by counting the unit squares. ☐ = 1 yd²

1)

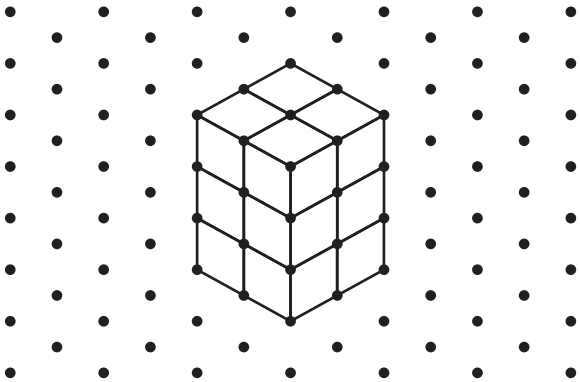

Surface Area = _____

2)

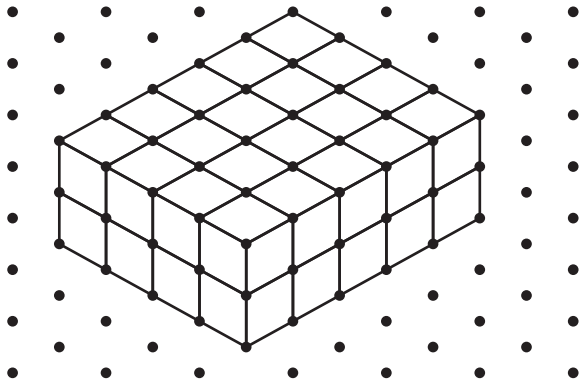

Surface Area = _____

3)

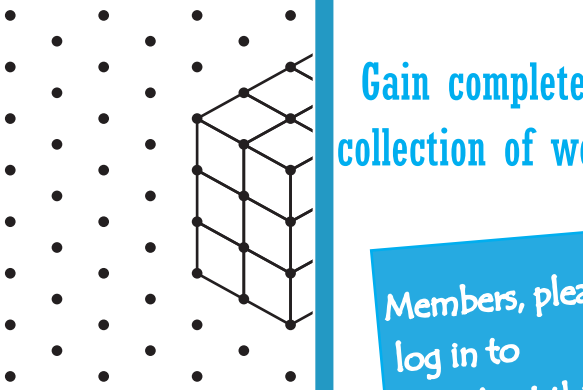

Surface Area = _____

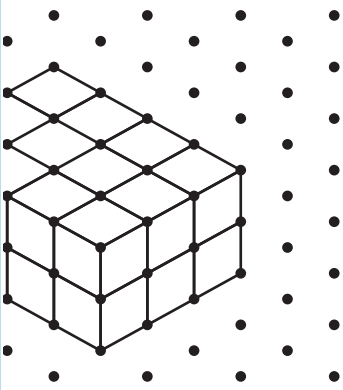

Surface Area = _____

5)

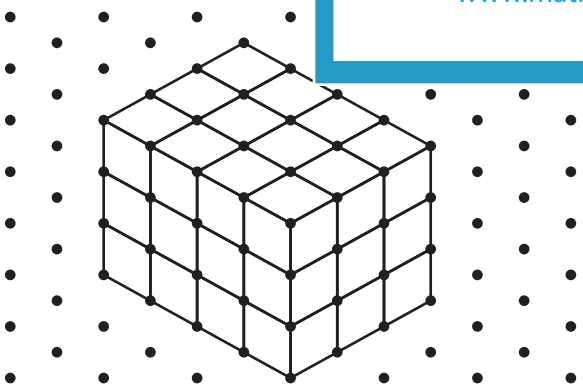

Surface Area = _____

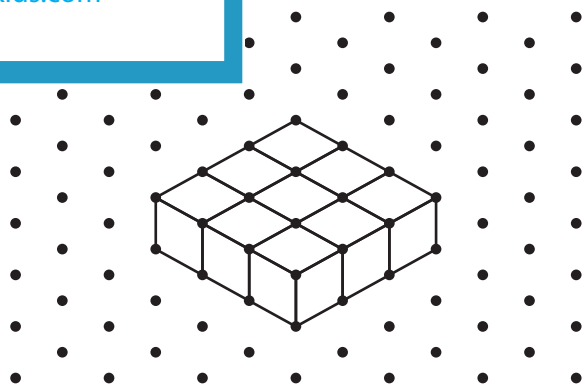

Surface Area = _____

PREVIEW

Gain complete access to the largest collection of worksheets in all subjects!

Members, please log in to download this worksheet.

Not a member? Please sign up to gain complete access.

www.mathworksheets4kids.com

Answer key

Name : _____

Surface Area - Counting Squares

Sheet 2

Find the surface area of each prism by counting the unit squares. ☐ = 1 yd²

1)

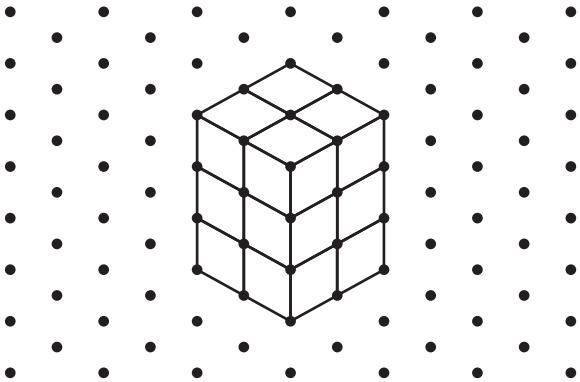

Surface Area = _____

2)

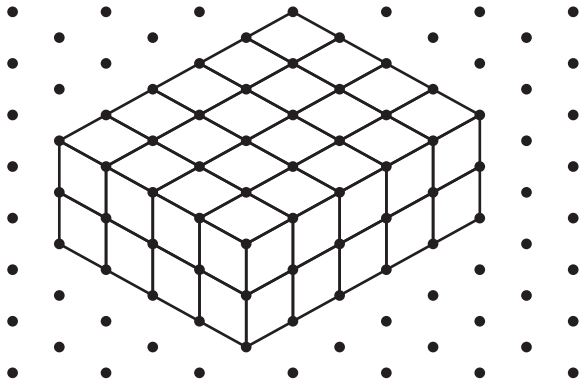

Surface Area = 76 yd²

3)

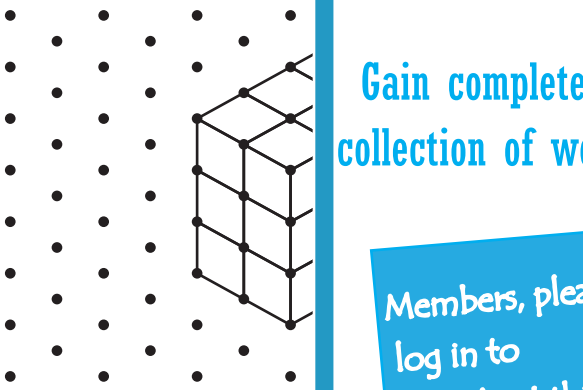

Surface Area = _____

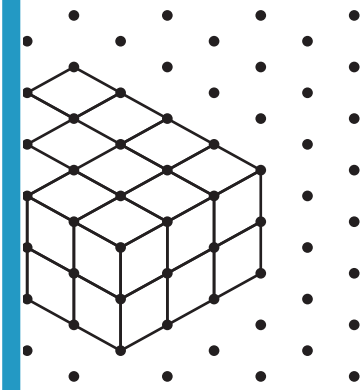

Surface Area = 52 yd²

5)

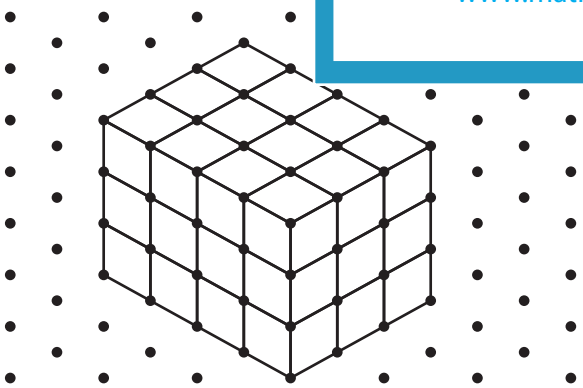

Surface Area = 66 yd²

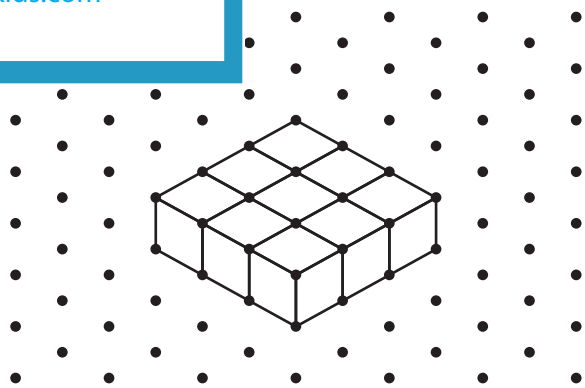

Surface Area = 30 yd²

PREVIEW

Gain complete access to the largest collection of worksheets in all subjects!

Members, please log in to download this worksheet.

Not a member? Please sign up to gain complete access.

www.mathworksheets4kids.com