Name : _____ Score : _____

Lines of Symmetry

Sheet 1

Draw lines of symmetry on each shape. Count and write the lines of symmetry you see.

1)

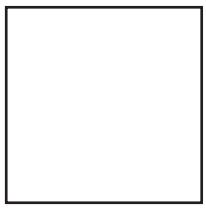

_____

2)

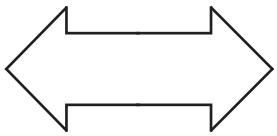

_____

3)

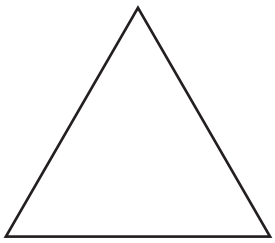

_____

4)

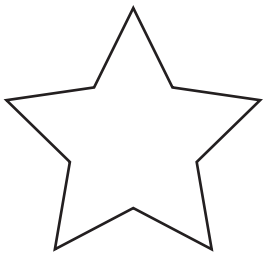

_____

5)

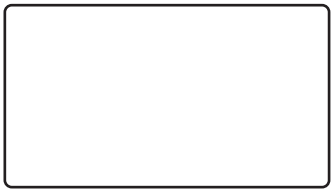

_____

6)

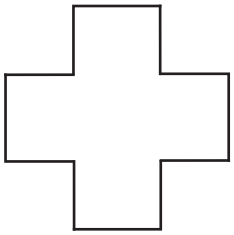

_____

7)

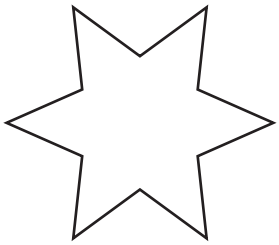

_____

8)

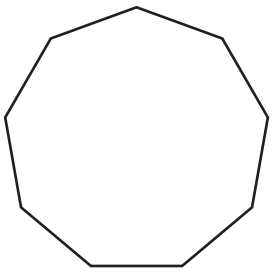

_____

Name : _____ Score : _____

Answer key

Lines of Symmetry

Sheet 1

Draw lines of symmetry on each shape. Count and write the lines of symmetry you see.

1)

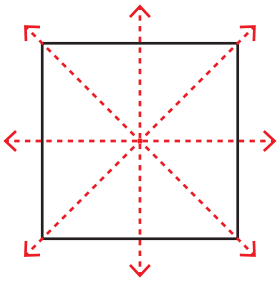

4

2)

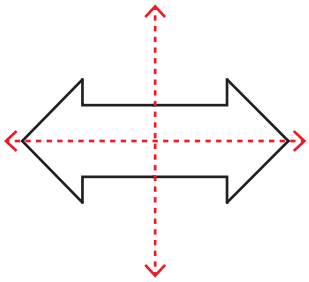

2

3)

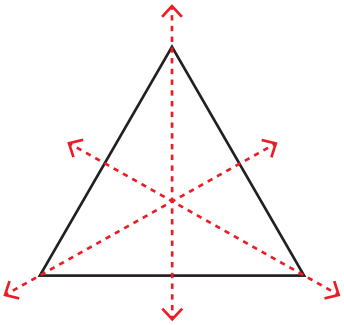

3

4)

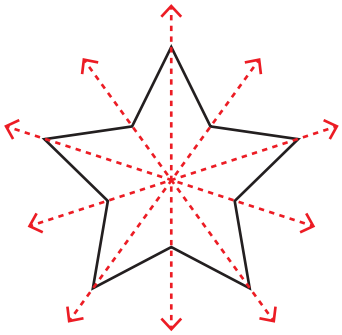

5

5)

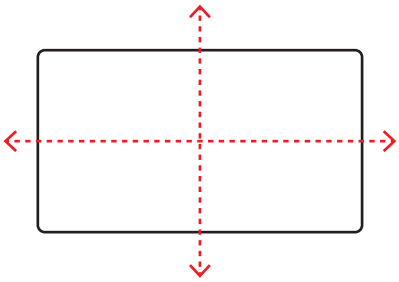

2

6)

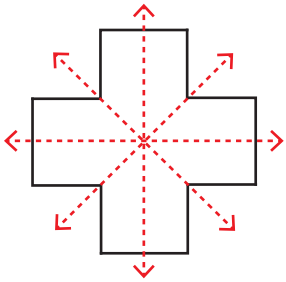

4

7)

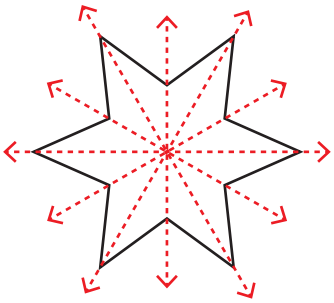

6

8)

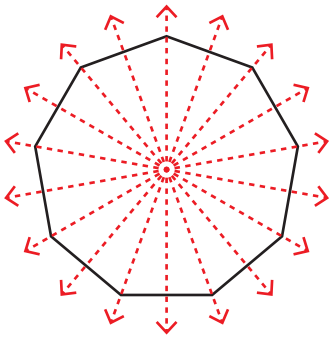

9