Name : _____

Tall vs Short

Sheet 1

1)

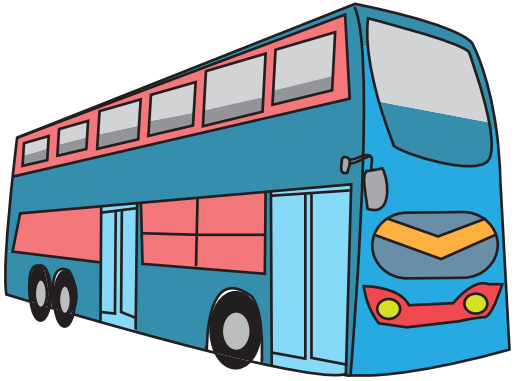

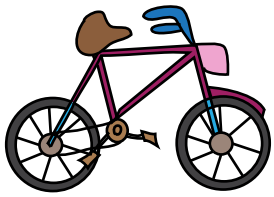

Which is taller?

2)

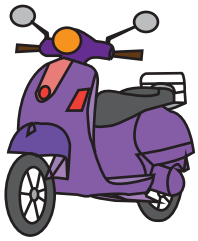

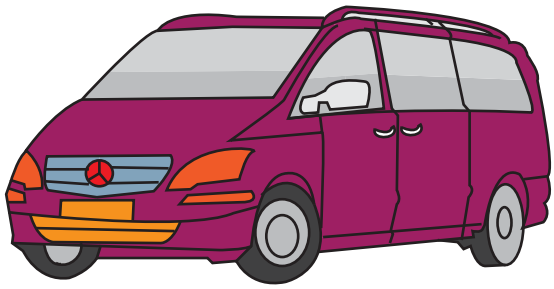

Which is shorter?

3)

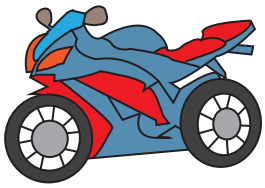

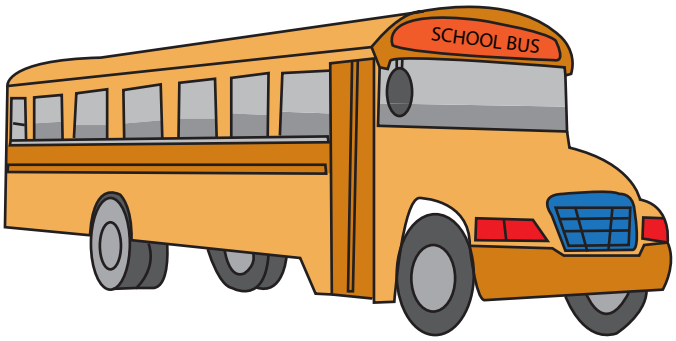

Which is taller?

4)

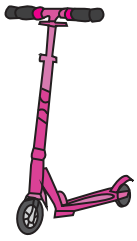

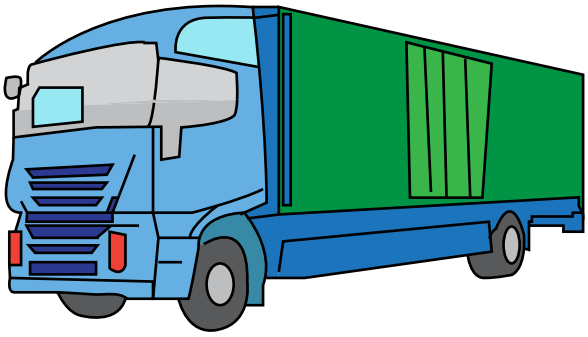

Which is shorter?

Name : _____

Answer Key

Tall vs Short

Sheet 1

1)

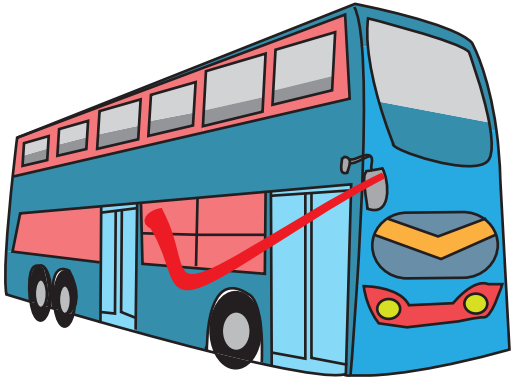

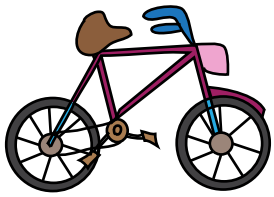

Which is taller?

2)

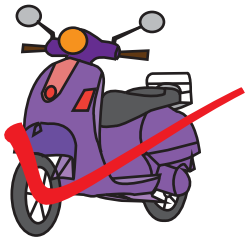

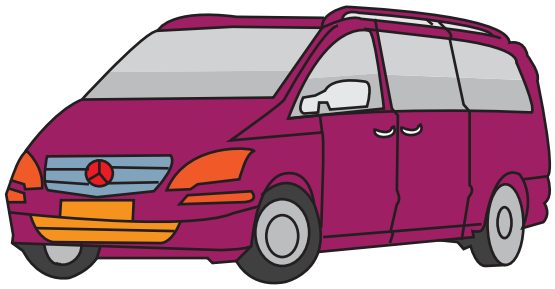

Which is shorter?

3)

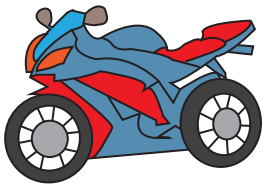

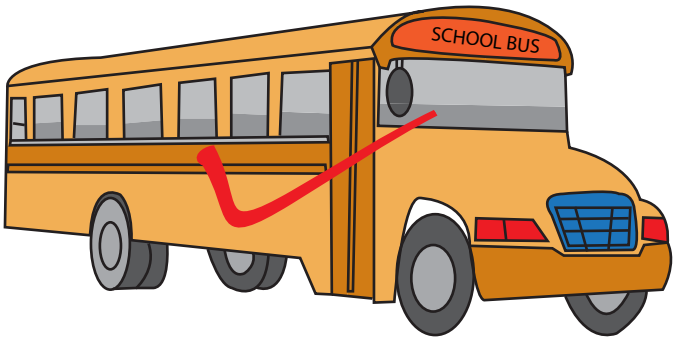

Which is taller?

4)

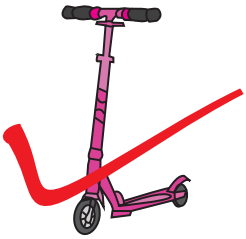

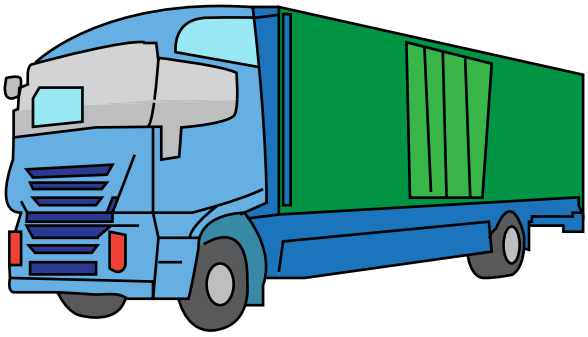

Which is shorter?