Name : _____

Tally the Ships and Boats

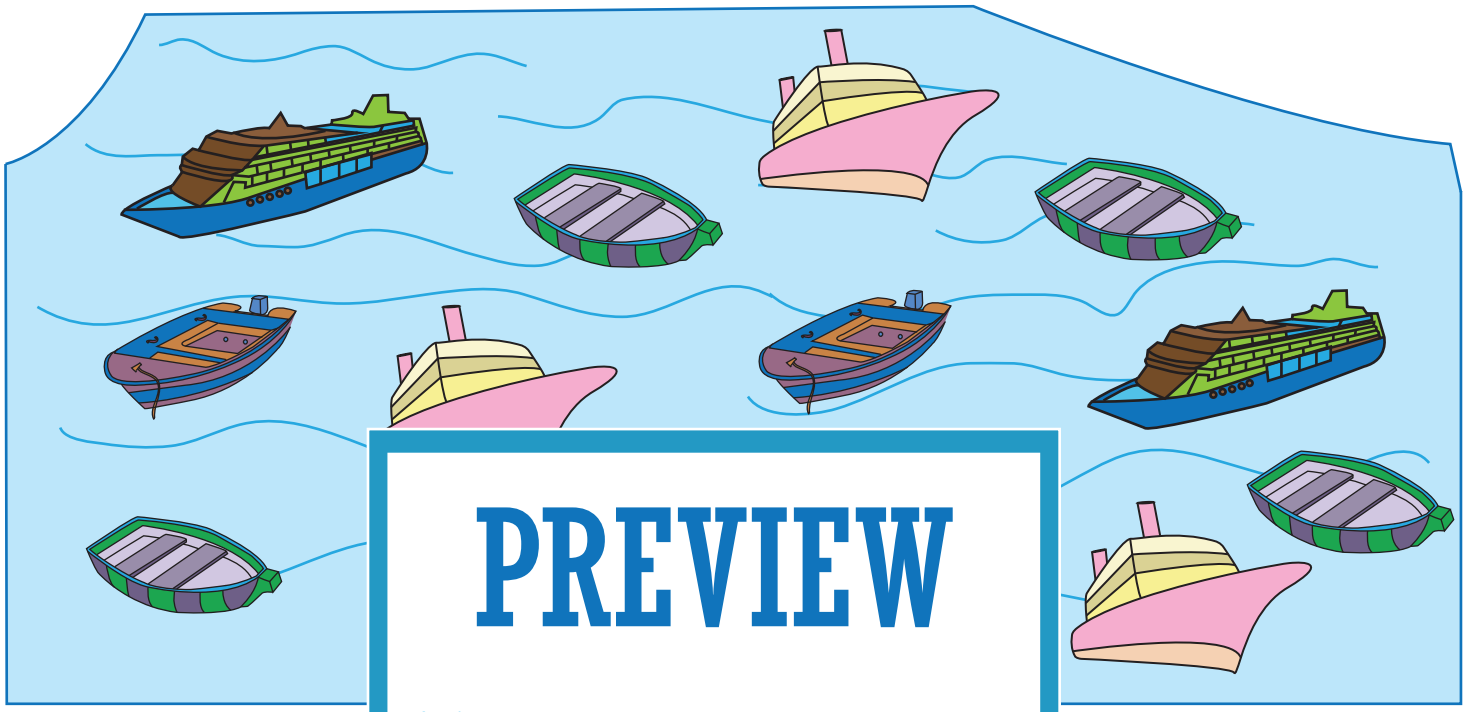

Sheet 4

PREVIEW

Gain complete access to the largest collection of worksheets in all subjects!

Members, please log in to download this worksheet.

Not a member? Please sign up to gain complete access.

www.mathworksheets4kids.com

Draw tally marks to kee te the number.

Ships and Boats		Number
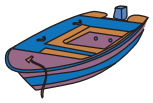		
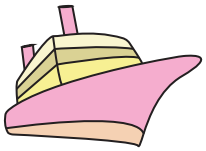		
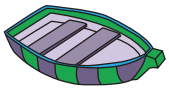		
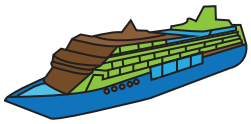		

Total

Name : _____

Answer Key

Tally the Ships and Boats

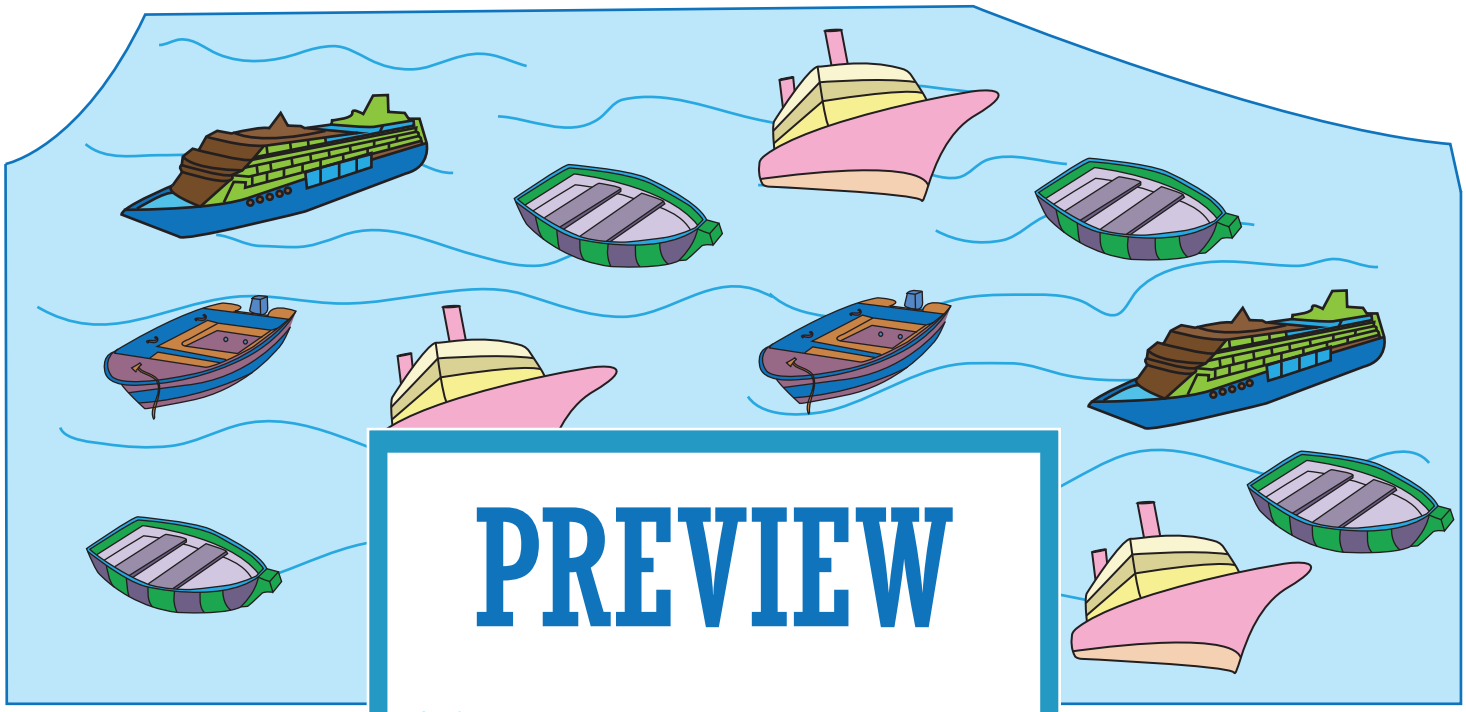

Sheet 4

PREVIEW

Gain complete access to the largest collection of worksheets in all subjects!

Members, please log in to download this worksheet.

Not a member? Please sign up to gain complete access.

www.mathworksheets4kids.com

Draw tally marks to kee te the number.

Ships and Boats		Number
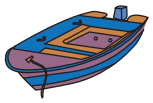		4
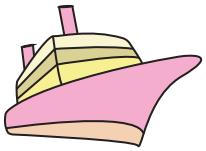		3
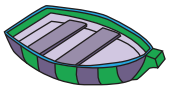	𝍸	5
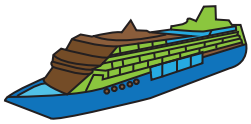	||	2

Total **14**