Name : _____

Ordering Temperatures

Coldest to Warmest: S3

Read the thermometers and arrange the temperatures from the coldest to the warmest.

1)

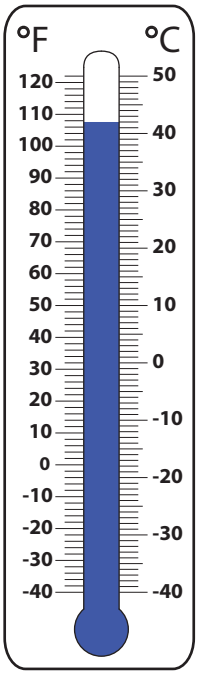

°C

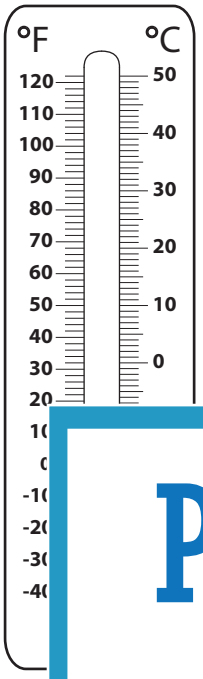

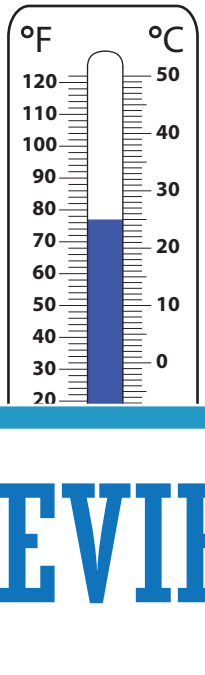

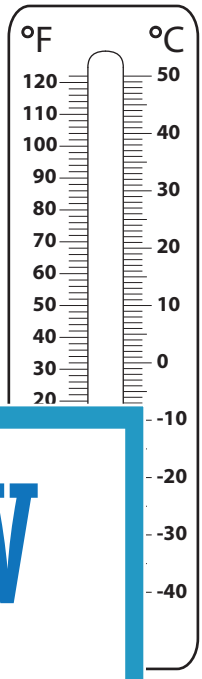

°C

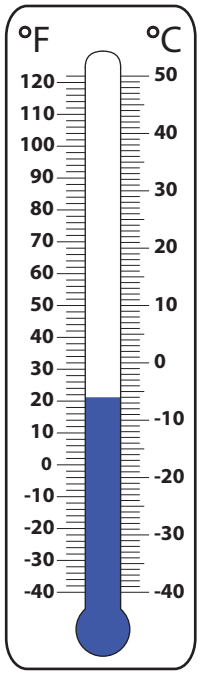

°C

2)

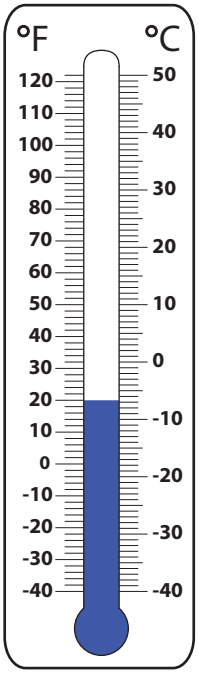

°F

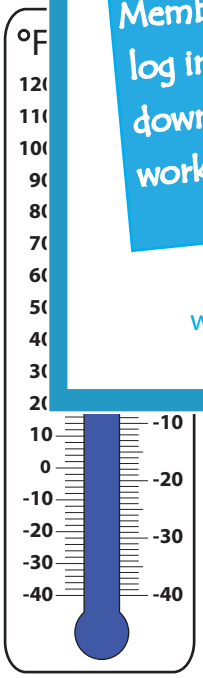

°F

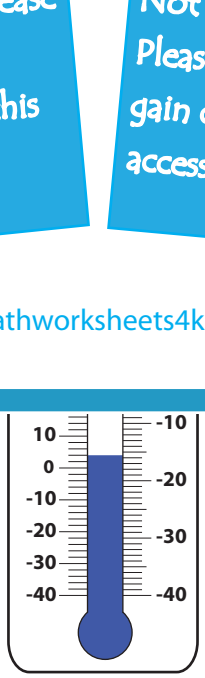

°F

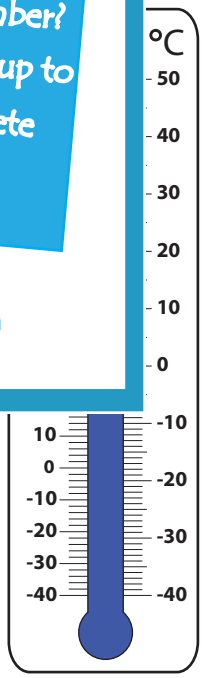

°F

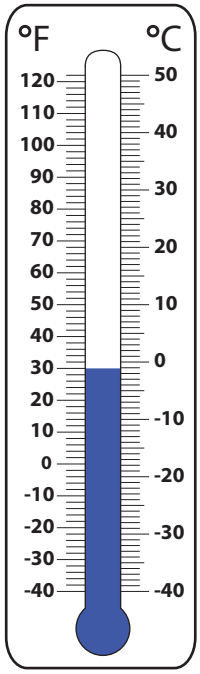

°F

PREVIEW

Gain complete access to the largest collection of worksheets in all subjects!

Members, please log in to download this worksheet.

Not a member? Please sign up to gain complete access.

www.mathworksheets4kids.com

Answer Key

Name : _____

Ordering Temperatures

Coldest to Warmest: S3

Read the thermometers and arrange the temperatures from the coldest to the warmest.

1)

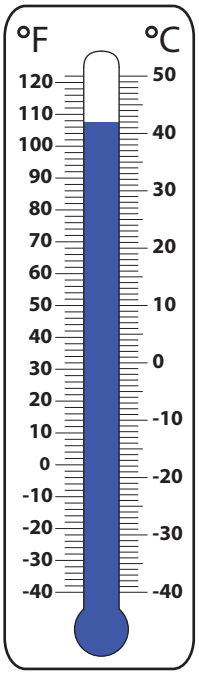

42 °C

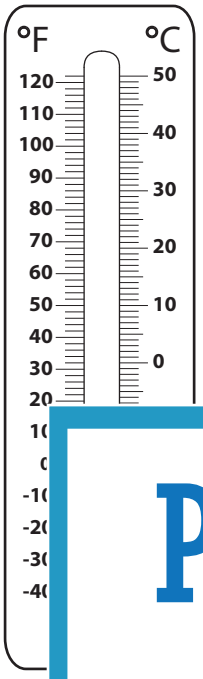

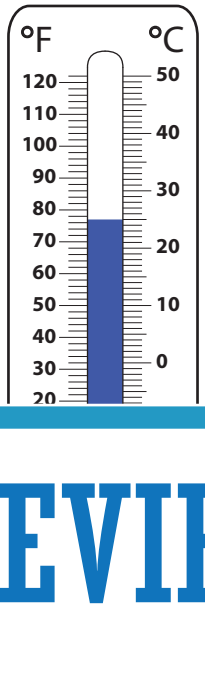

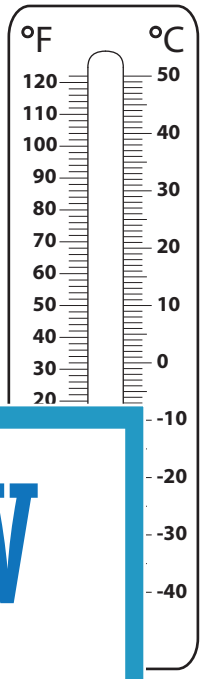

°C

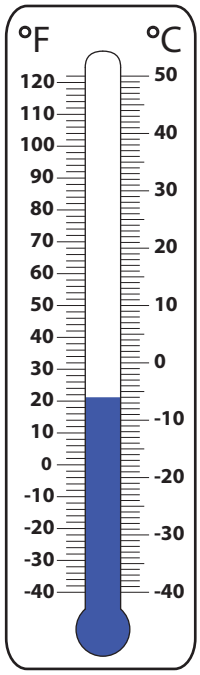

–6 °C

2)

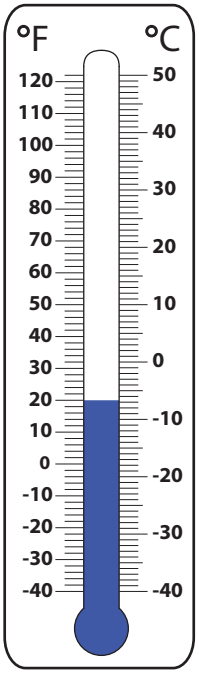

20 °F

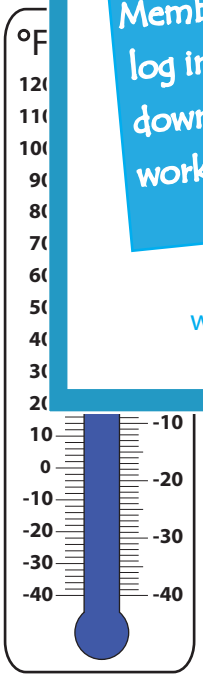

62 °F

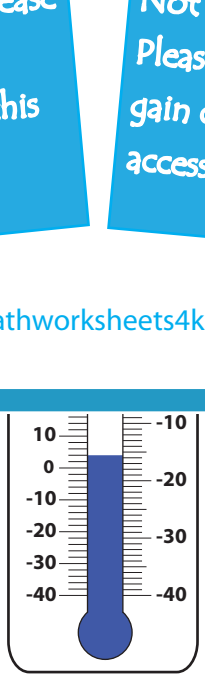

4 °F

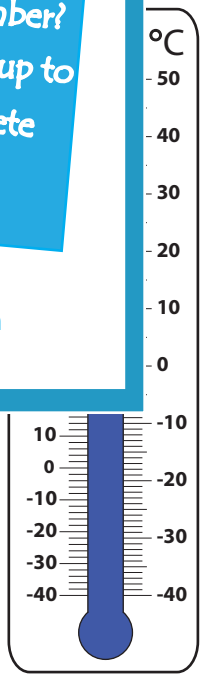

78 °F

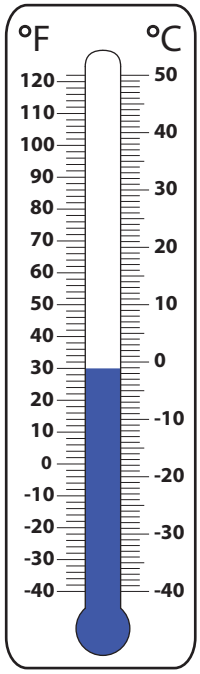

30 °F

4 °F, 20 °F, 30 °F, 62 °F, and 78 °F

PREVIEW

Gain complete access to the largest collection of worksheets in all subjects!

Members, please log in to download this worksheet.

Not a member? Please sign up to gain complete access.

www.mathworksheets4kids.com