Name: _____ Score: _____

**Reading Thermometers**

Celsius: DS1

Write the temperature shown on each thermometer:

1) 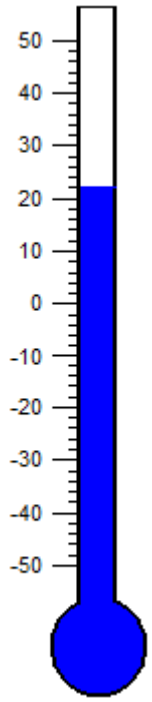


_____ °C

2) 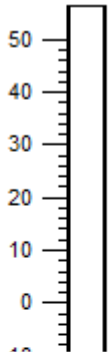


3) 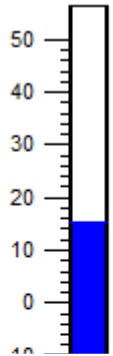


4) 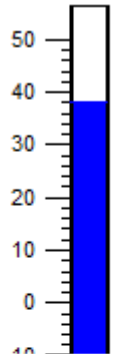


_____ °C

5) 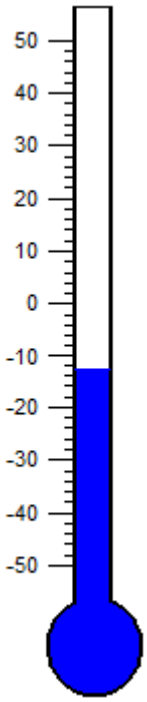


_____ °C


PREVIEW

Access the largest collection of worksheets for just $19.95 per year!

Members, please log in to download this worksheet.

Log in

Not a member? Please sign up to gain complete access.

Sign up

www.mathworksheets4kids.com


6) 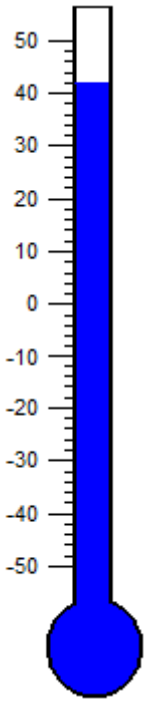


_____ °C

7) 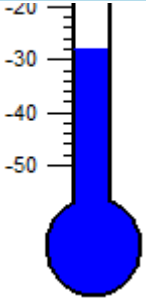


_____ °C

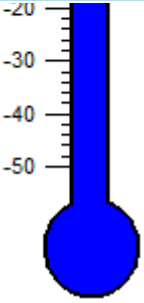


_____ °C

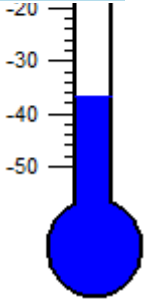


_____ °C

10) 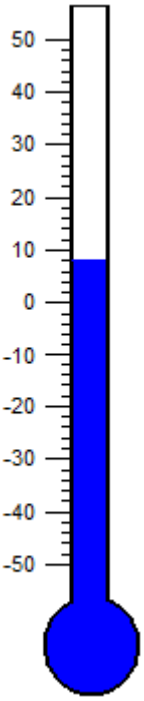


_____ °C

Name: _____ Score: _____

Answer key

**Reading Thermometers**

Celsius: DS1

Write the temperature shown on each thermometer:

1)

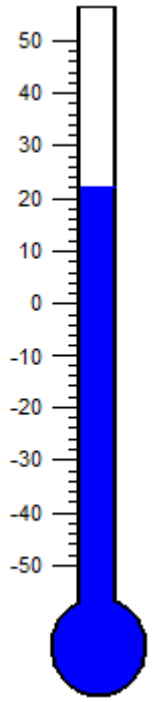


22 °C

2)

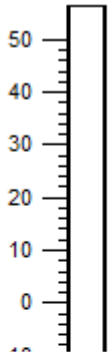


3)

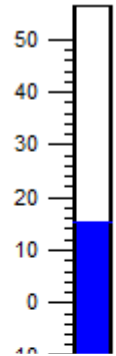


4)

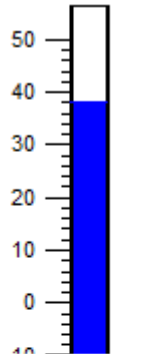


5)

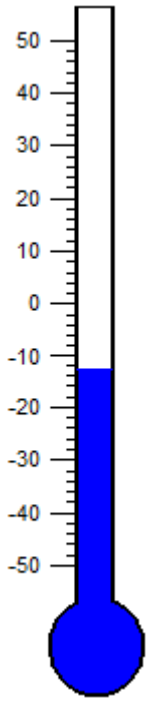


−13 °C


PREVIEW

Access the largest collection of worksheets for just $19.95 per year!

Members, please log in to download this worksheet.

Log in

Not a member? Please sign up to gain complete access.

Sign up

www.mathworksheets4kids.com


6)

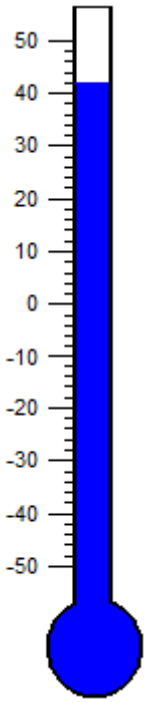


42 °C

7)

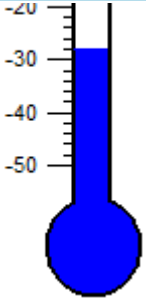


−28 °C

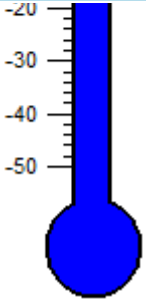


31 °C

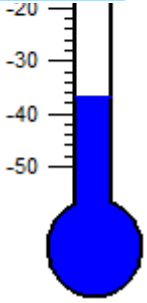


−37 °C

10)

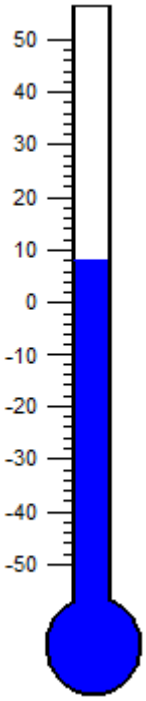


8 °C

Name: _____ Score: _____

**Reading Thermometers**

Celsius: DS2

Write the temperature shown on each thermometer:

1)

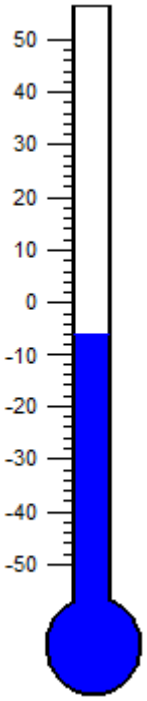


_____ °C

2)

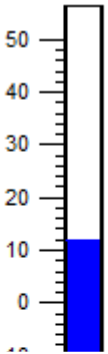


3)

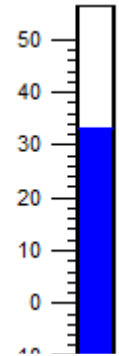


4)

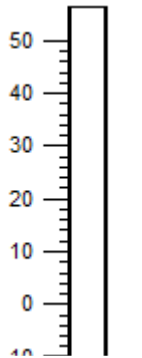


_____ °C

5)

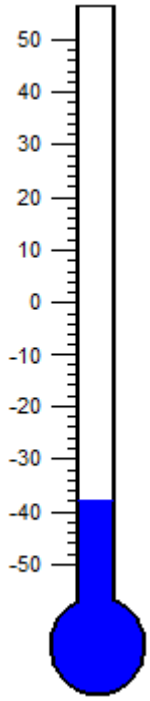


_____ °C

6)

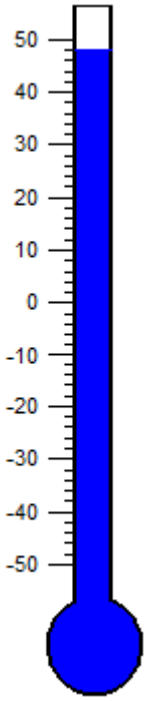


_____ °C

7)

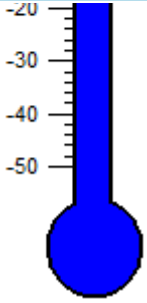


_____ °C

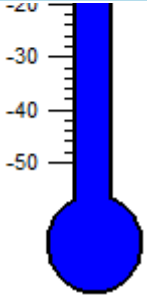


_____ °C

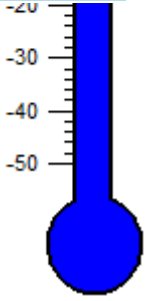


_____ °C

10)

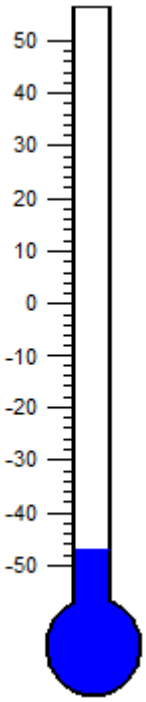


_____ °C


PREVIEW

Access the largest collection of worksheets for just $19.95 per year!

Members, please log in to download this worksheet.

Log in

Not a member? Please sign up to gain complete access.

Sign up

www.mathworksheets4kids.com

Name: _____ Score: _____

Answer key

**Reading Thermometers**

Celsius: DS2

Write the temperature shown on each thermometer:

1) 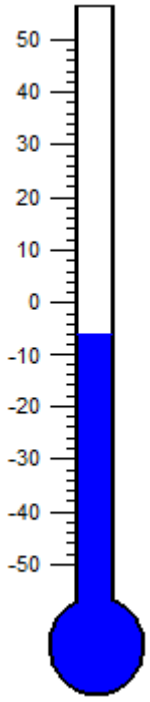


—6 °C

2) 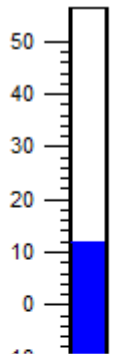


3) 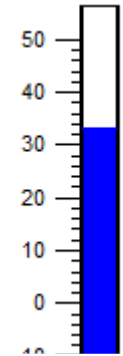


4) 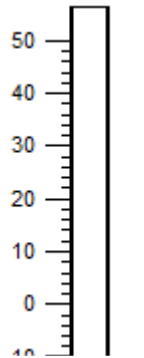


5) 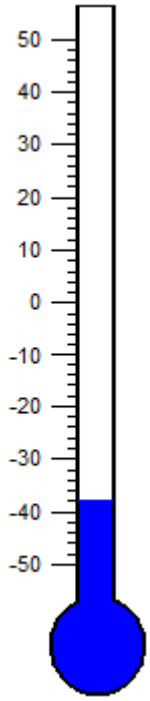


—38 °C


PREVIEW

Access the largest collection of worksheets for just $19.95 per year!

Members, please log in to download this worksheet.

Log in

Not a member? Please sign up to gain complete access.

Sign up

www.mathworksheets4kids.com


6) 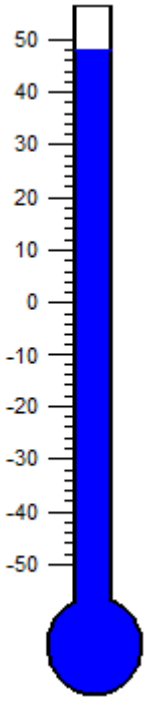


48 °C

7) 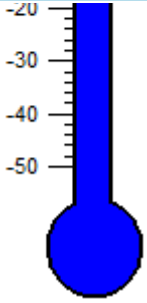


—10 °C

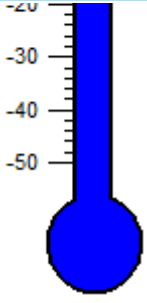


23 °C

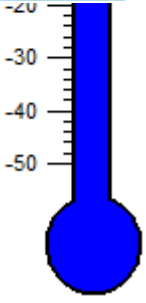


1 °C

10) 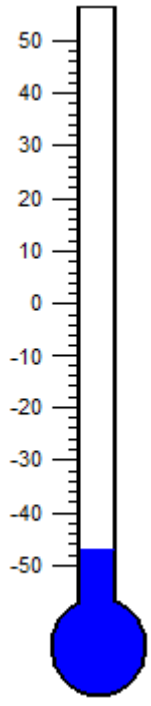


—47 °C

Name: _____ Score: _____

**Reading Thermometers**

Celsius: DS3

Write the temperature shown on each thermometer:

1)

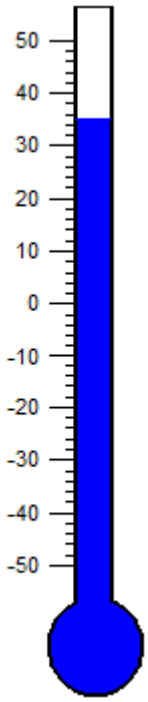


_____ °C

2)

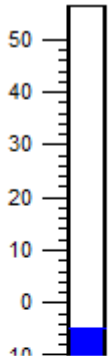


3)

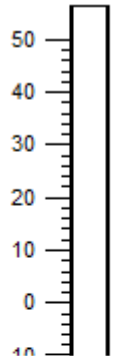


4)

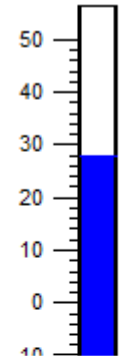


_____ °C

5)

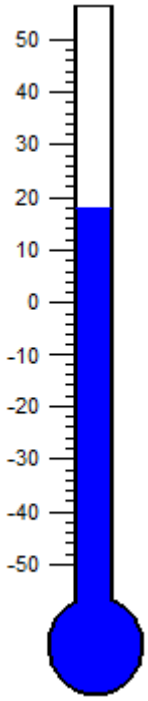


_____ °C

6)

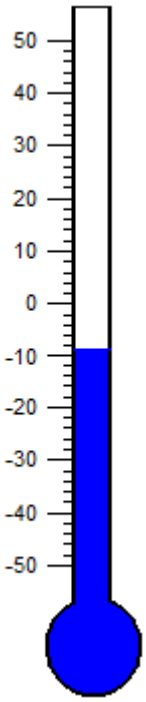


_____ °C

7)

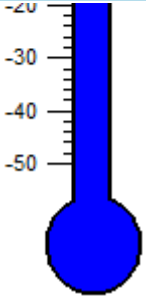


_____ °C

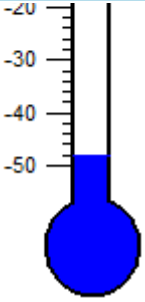


_____ °C

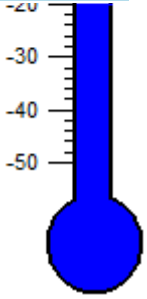


_____ °C

10)

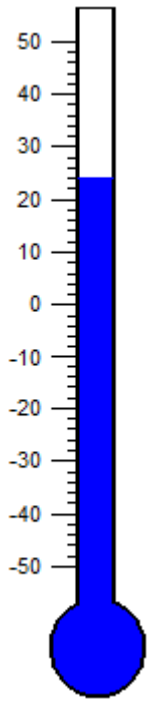


_____ °C


PREVIEW

Access the largest collection of worksheets for just $19.95 per year!

Members, please log in to download this worksheet.

Log in

Not a member? Please sign up to gain complete access.

Sign up

www.mathworksheets4kids.com

Name: _____ Score: _____

Answer key

**Reading Thermometers**

Celsius: DS3

Write the temperature shown on each thermometer:

1)

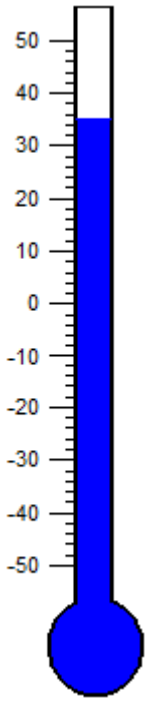


35 °C

2)

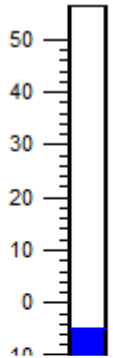


3)

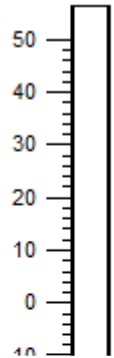


4)

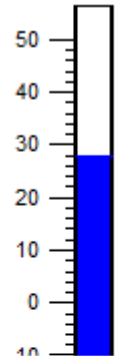


5)

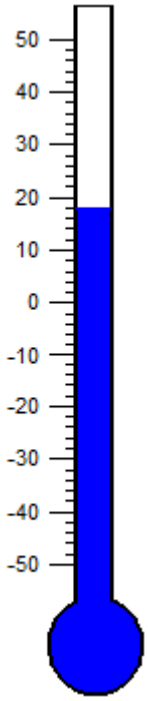


18 °C


PREVIEW

Access the largest collection of worksheets for just $19.95 per year!

Members, please log in to download this worksheet.

Log in

Not a member? Please sign up to gain complete access.

Sign up

www.mathworksheets4kids.com


6)

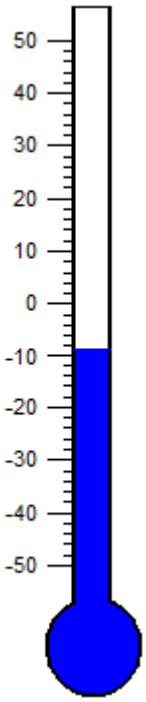


−9 °C

7)

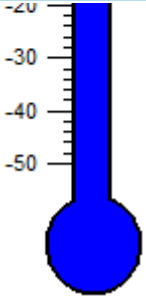


41 °C

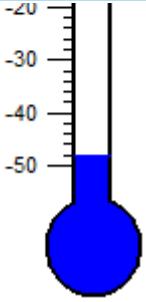


−48 °C

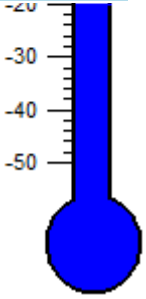


−20 °C

10)

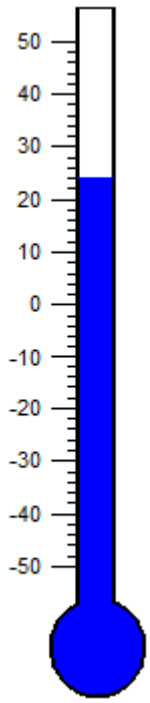


24 °C