Name : _____

Ordering Temperatures

Warmest to Coldest: S3

Read the thermometers and arrange the temperatures from the warmest to the coldest.

1)

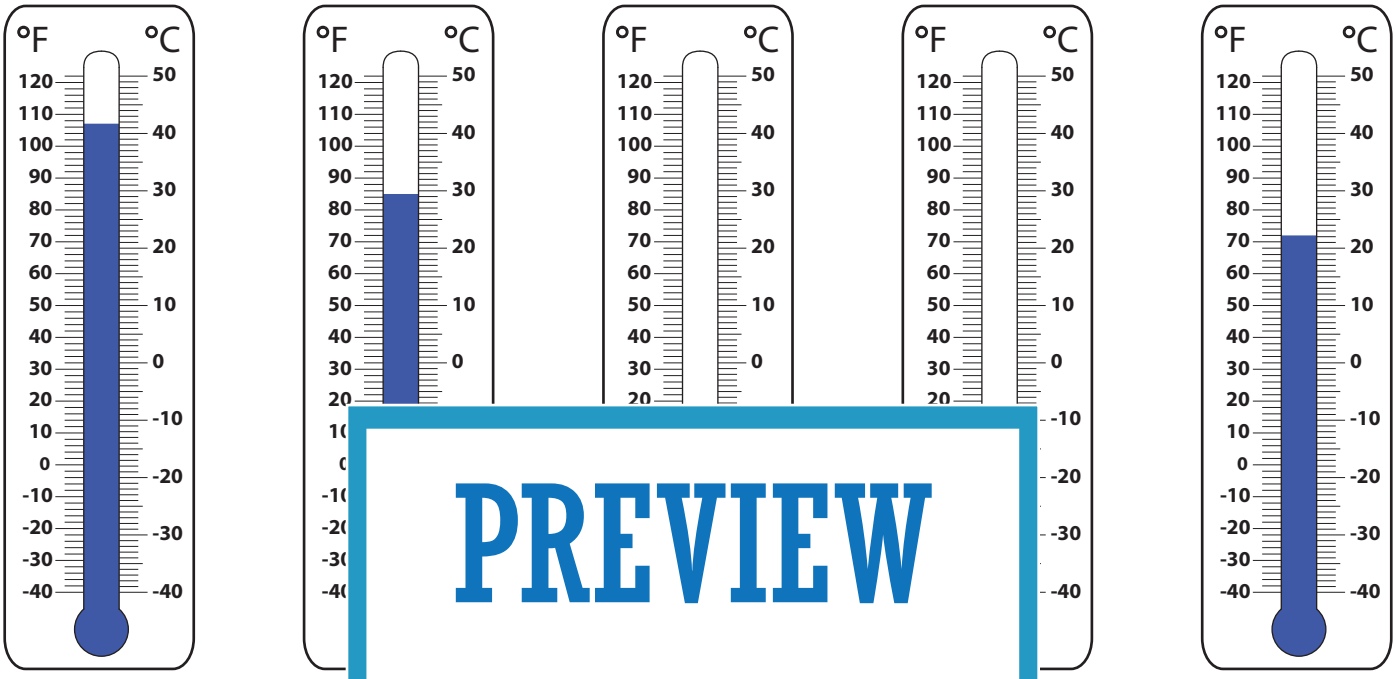

_____ °F _____ °F _____ °F

2)

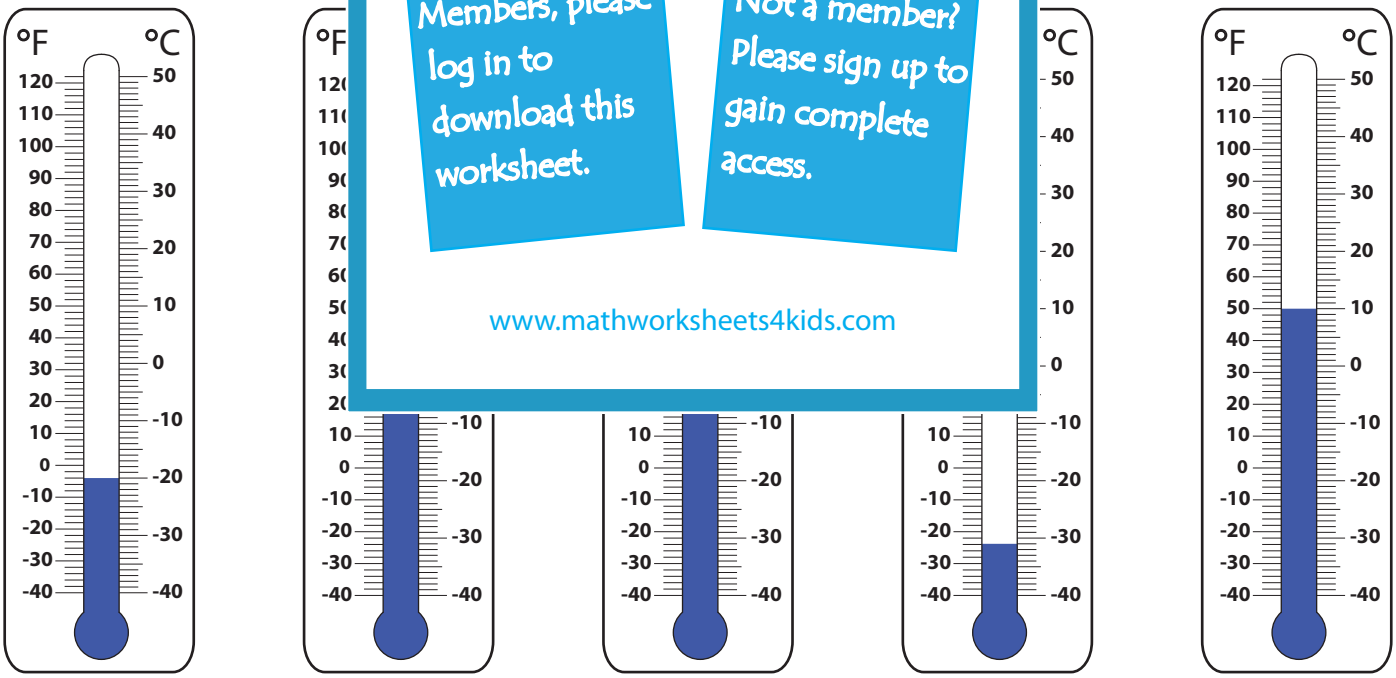

_____ °C _____ °C _____ °C _____ °C _____ °C

PREVIEW

Gain complete access to the largest collection of worksheets in all subjects!

Members, please log in to download this worksheet.

Not a member? Please sign up to gain complete access.

www.mathworksheets4kids.com

Answer Key

Name : _____

Ordering Temperatures

Warmest to Coldest: S3

Read the thermometers and arrange the temperatures from the warmest to the coldest.

1)

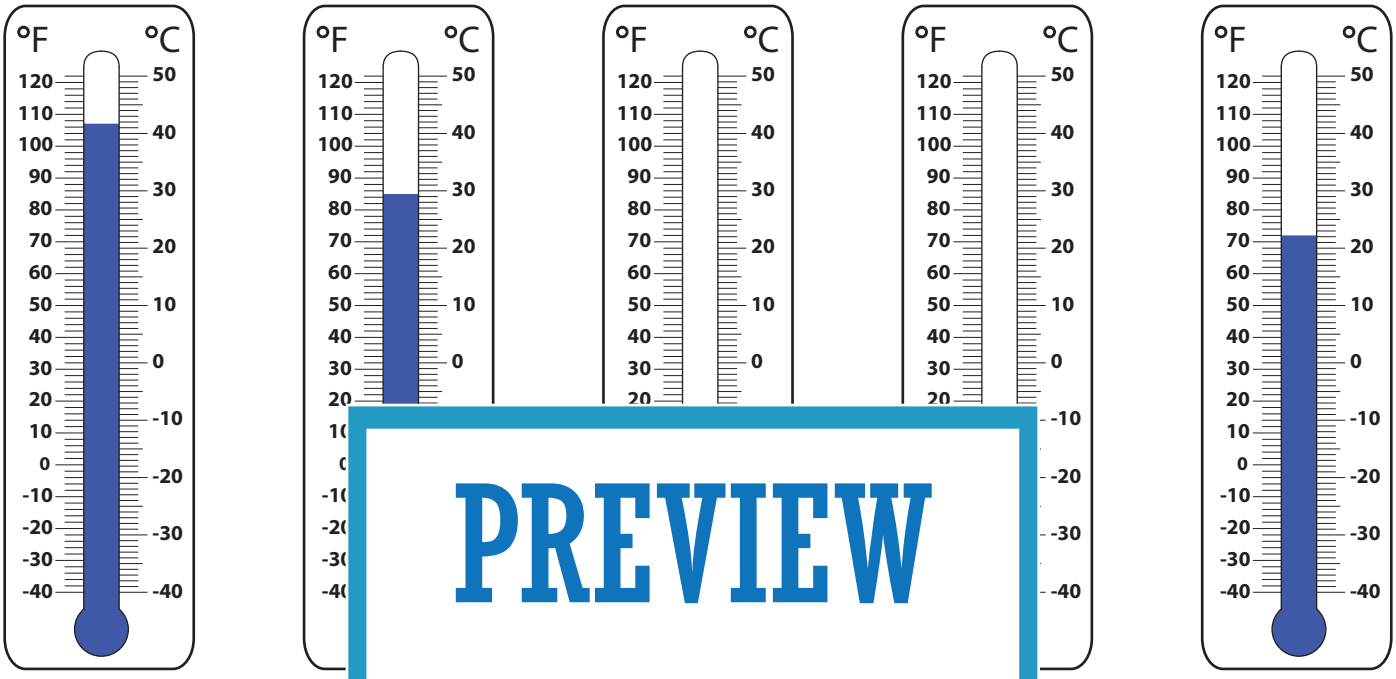

107 °F °F 72 °F

2)

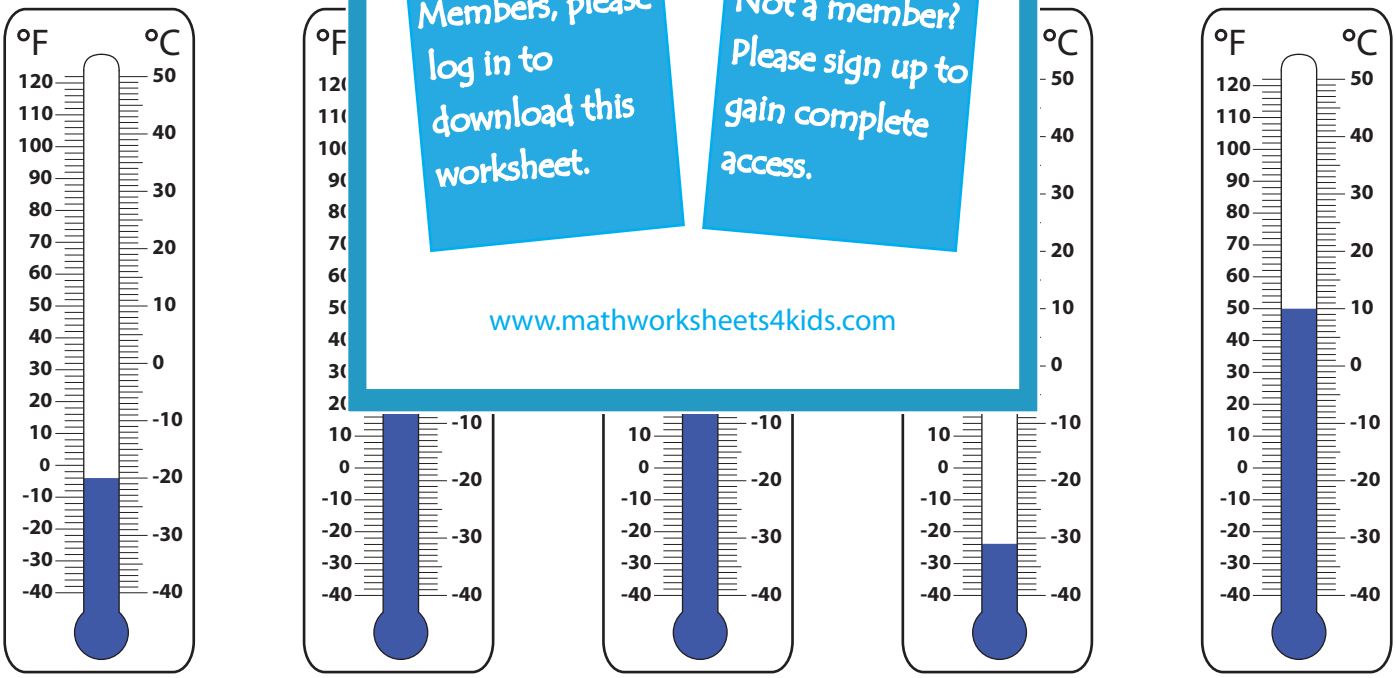

–20 °C 17 °C 45 °C –31 °C 10 °C

45 °C, 17 °C, 10 °C, –20 °C, and –31 °C

PREVIEW

Gain complete access to the largest collection of worksheets in all subjects!

Members, please log in to download this worksheet.

Not a member? Please sign up to gain complete access.

www.mathworksheets4kids.com