Name : _____

Thanksgiving Day - Missing Numbers

Observe each pattern and fill in the missing numbers.

1)

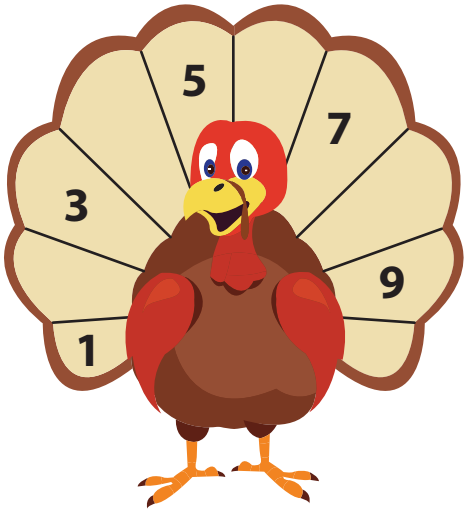

2)

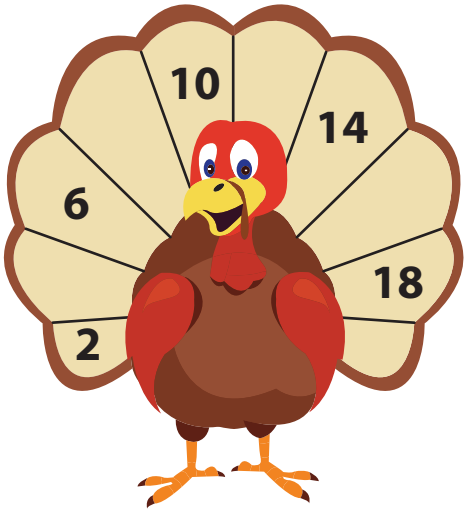

3)

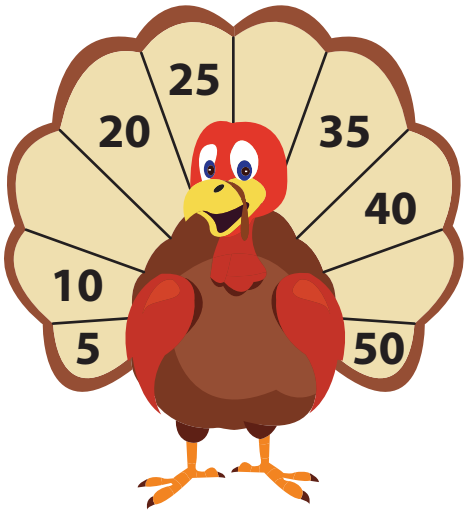

4)

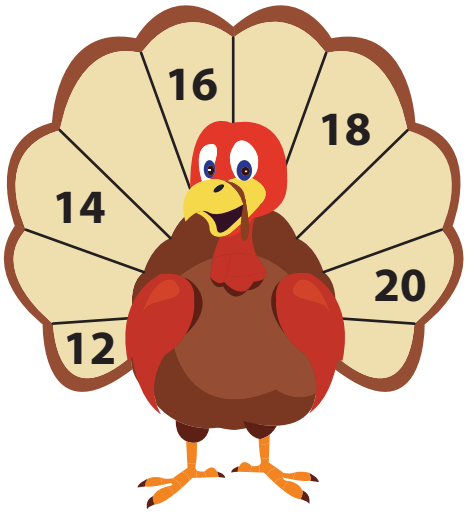

5)

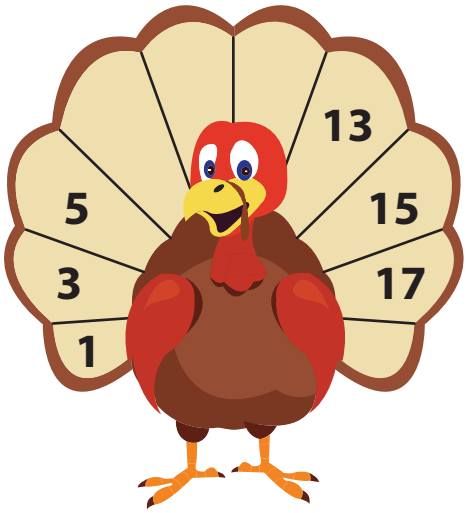

6)

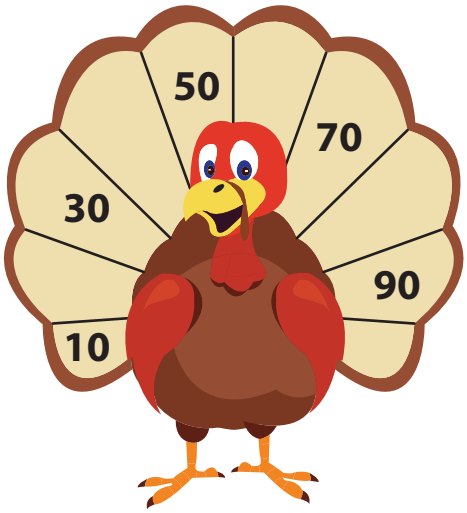

Name : _____

Answer key

Thanksgiving Day - Missing Numbers

Observe each pattern and fill in the missing numbers.

1)

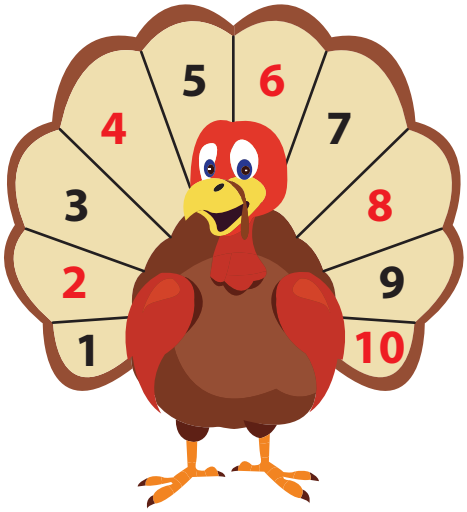

2)

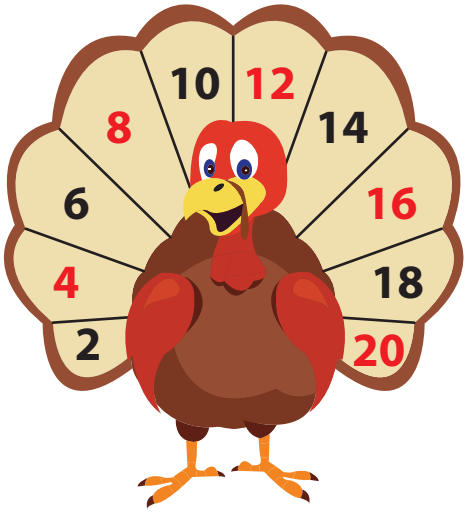

3)

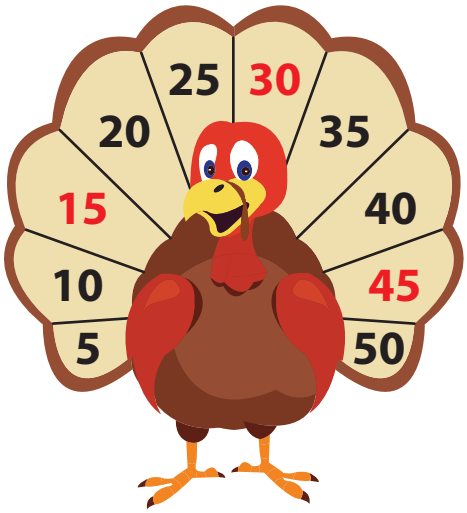

4)

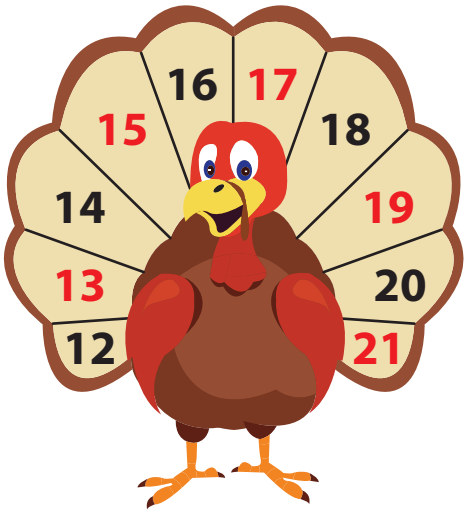

5)

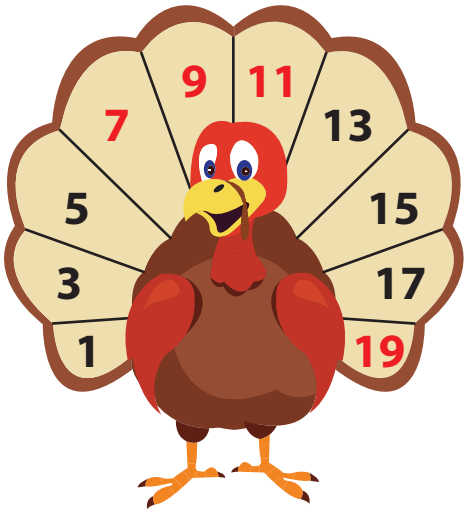

6)

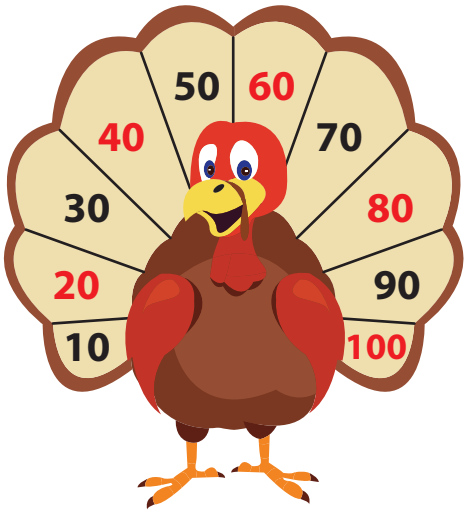