Name : _____

# Volume - Composite Shapes

Sheet 1

Find the volume of each shaded region. Round your answer to two decimal places. (use π = 3.14)

1)

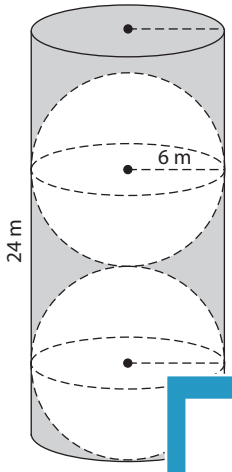


Volume = _____

2)

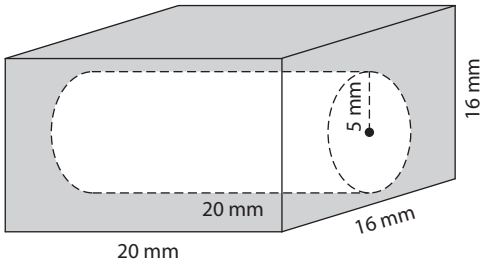


3)

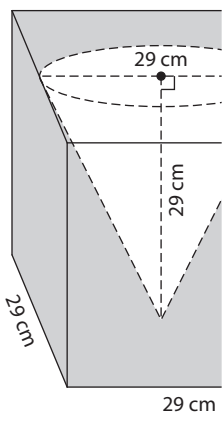


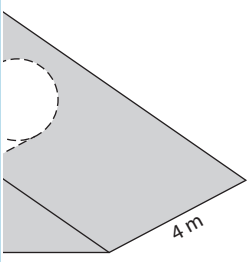


Volume = _____


PREVIEW

Gain complete access to the largest collection of worksheets in all subjects!

Members, please log in to download this worksheet.

Not a member? Please sign up to gain complete access.

www.mathworksheets4kids.com


5)

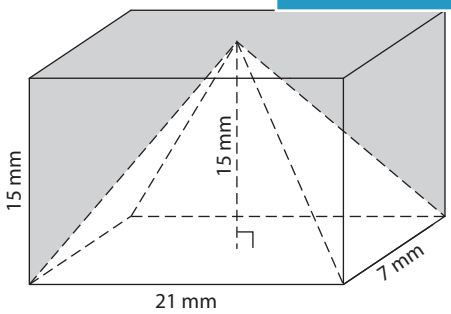


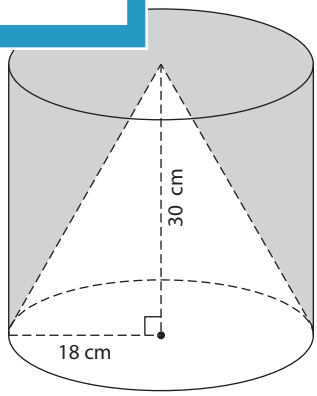


Volume = _____

Volume = _____