Name : _____ Score : _____

MS3

Counting Cubes

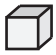 = 1 in^3

Count the cubes and find the volume of each block.

1)

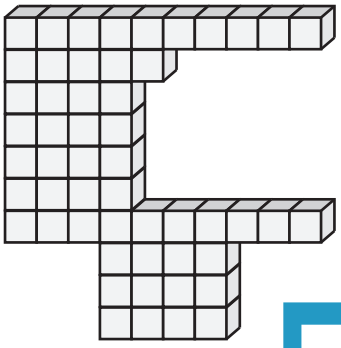

Volume = _____

2)

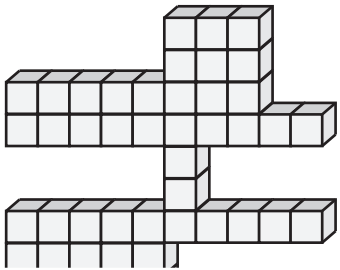

3)

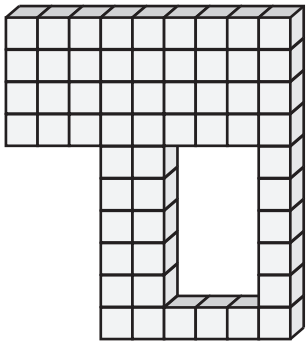

lume = _____

4)

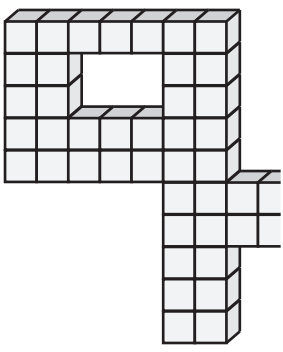

Volume = _____

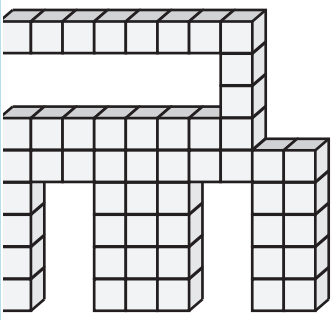

lume = _____

7)

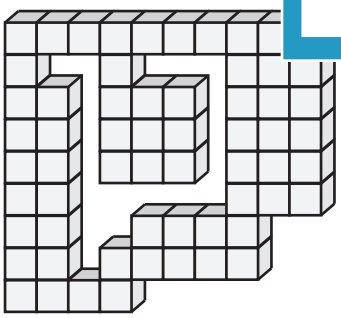

Volume = _____

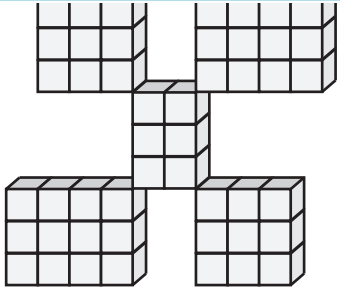

Volume = _____

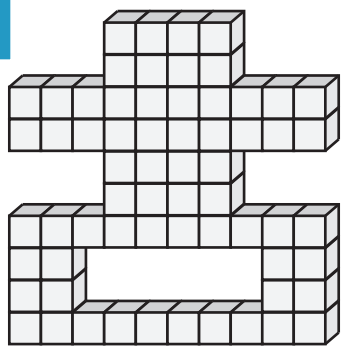

Volume = _____

PREVIEW

Access the largest collection of worksheets for just $19.95 per year!

Members, please log in to download this worksheet.

Log in

Not a member? Please sign up to gain complete access.

Sign up

www.mathworksheets4kids.com

Name : _____ Score : _____

Answer Key

Counting Cubes

MS3

= 1 in^3

Count the cubes and find the volume of each block.

1)

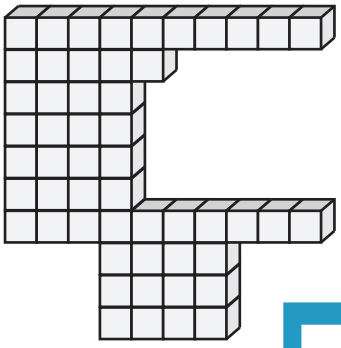

Volume = **53 in^3**

2)

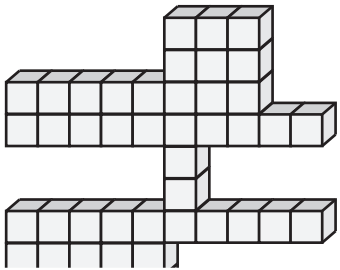

3)

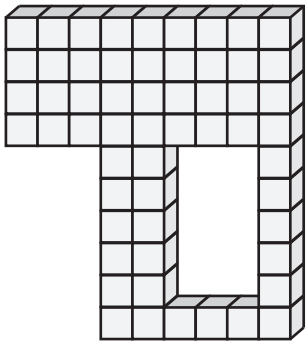

lume = **57 in^3**

4)

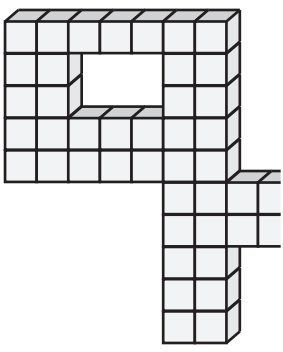

Volume = **48 in^3**

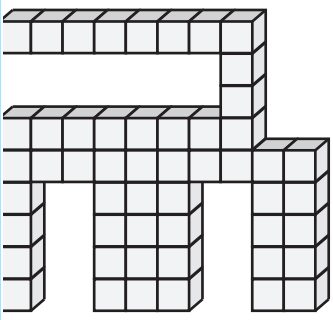

lume = **52 in^3**

7)

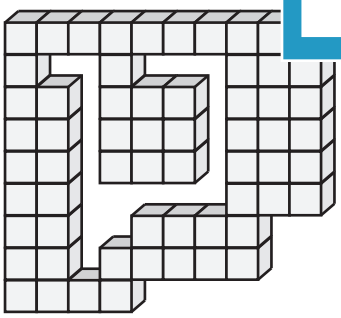

Volume = **61 in^3**

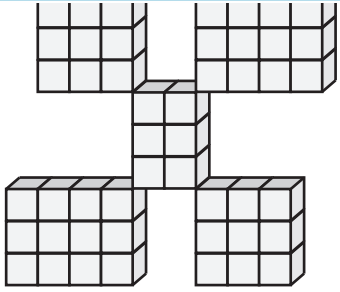

Volume = **51 in^3**

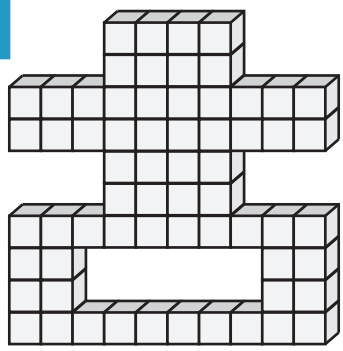

Volume = **64 in^3**

PREVIEW

Access the largest collection of worksheets for just **$19.95** per year!

Members, please log in to download this worksheet.

Log in

Not a member? Please sign up to gain complete access.

Sign up

www.mathworksheets4kids.com