Name : _____ Score : _____

ES1

Measuring Weight - Customary Units

Measure the weight of each object.

1)

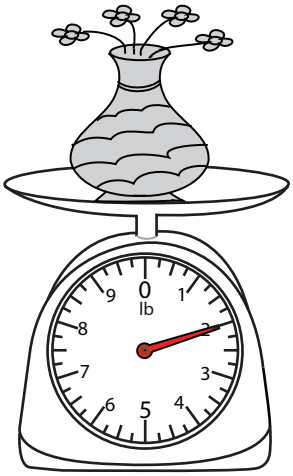

_____ lb

2)

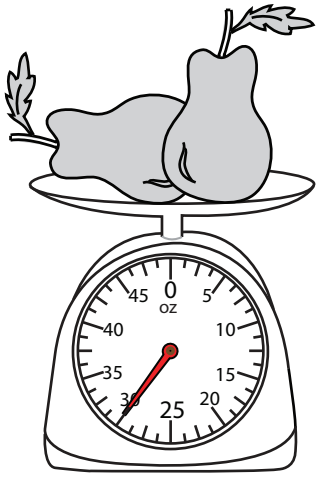

_____ oz

3)

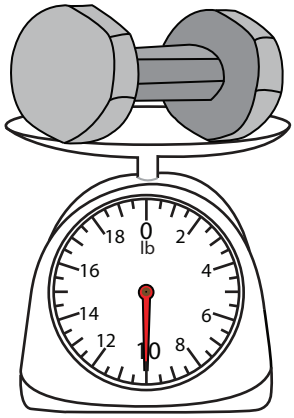

_____ lb

4)

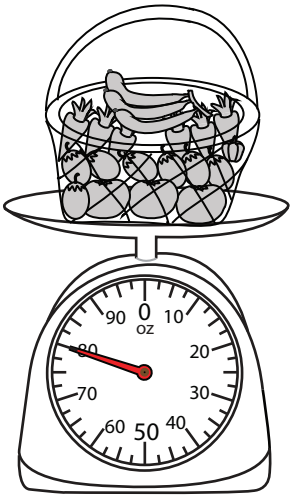

_____ oz

5)

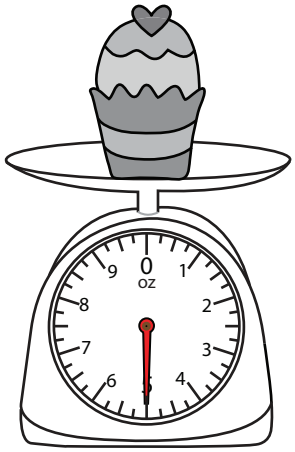

_____ oz

6)

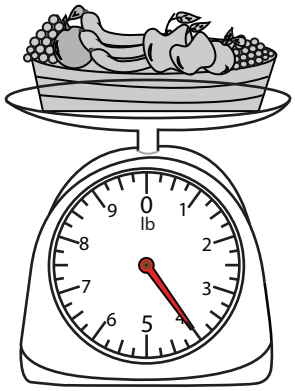

_____ lb

7)

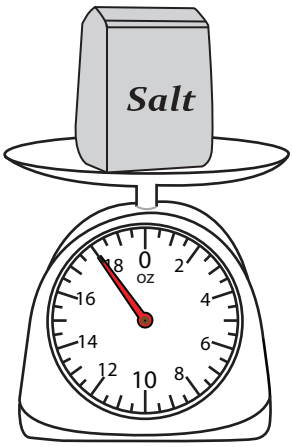

_____ oz

8)

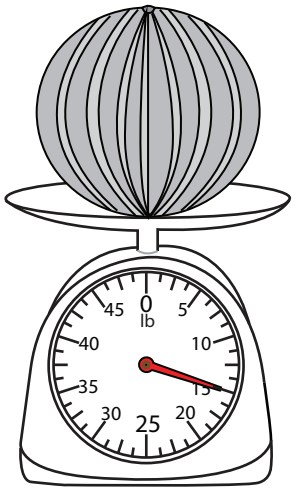

_____ lb

9)

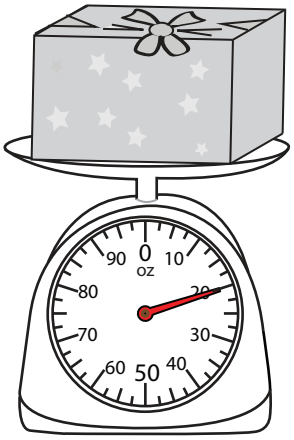

_____ oz

Name : _____ **Answer key** Score : _____

ES1

Measuring Weight - Customary Units

Measure the weight of each object.

1)

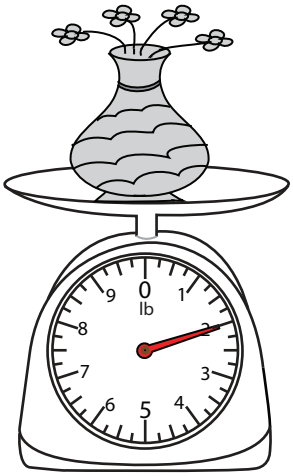

2 lb

2)

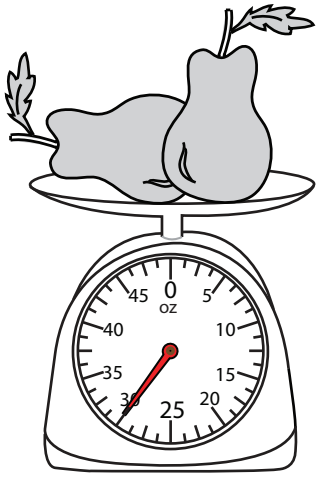

30 oz

3)

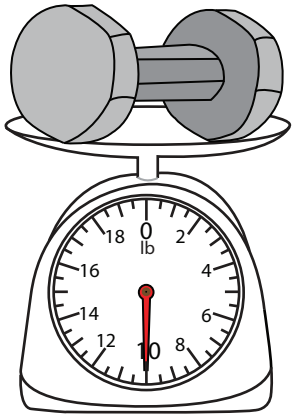

10 lb

4)

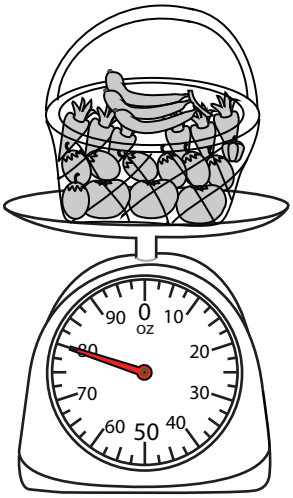

80 oz

5)

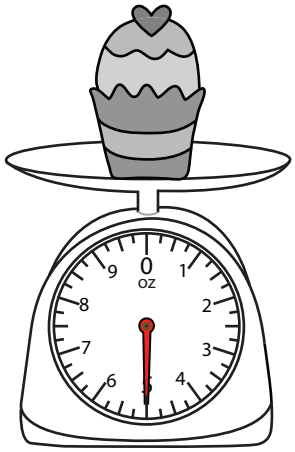

5 oz

6)

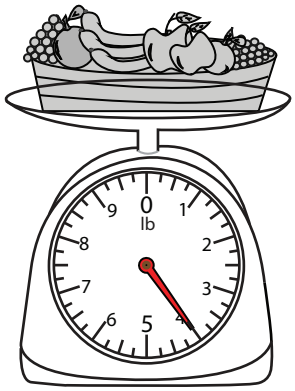

4 lb

7)

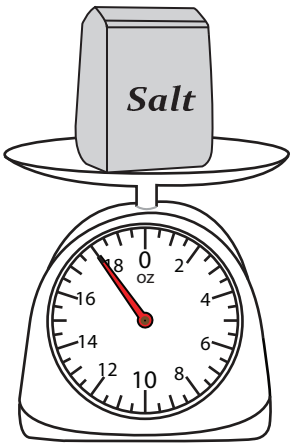

18 oz

8)

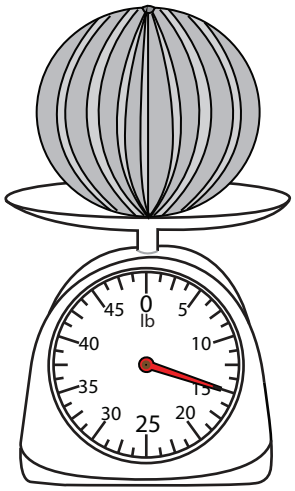

15 lb

9)

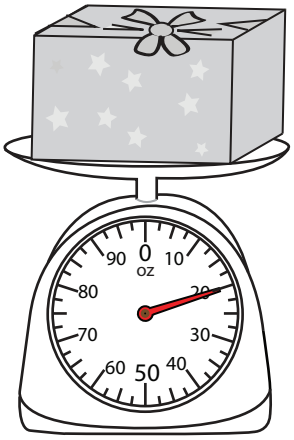

20 oz