Name : _____ Score : _____

MS3

Measuring Weight - Customary Units

Measure the weight of each object.

1)

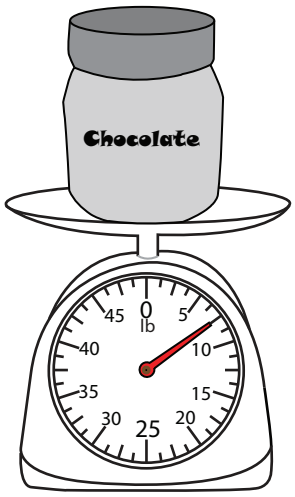

_____

2)

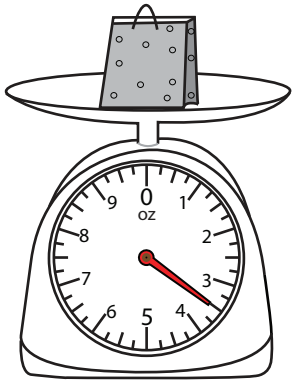

3)

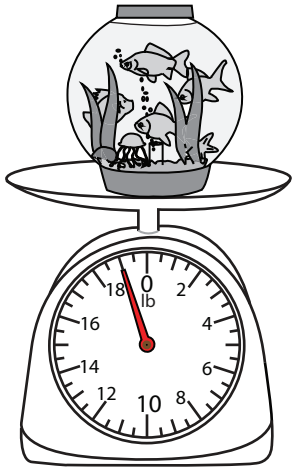

_____ lb

4)

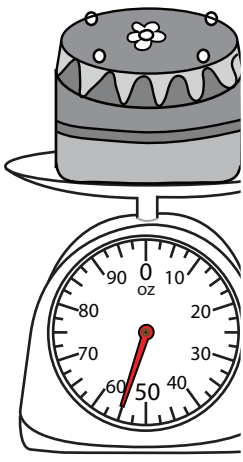

_____ o

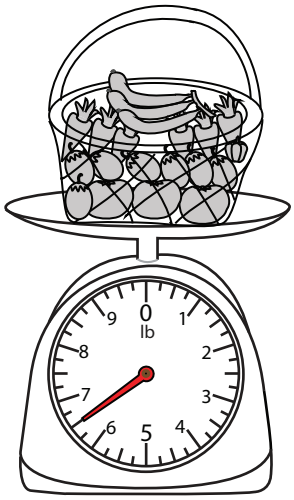

_____ lb

PREVIEW

Access the largest collection of worksheets for just $19.95 per year!

Members, please log in to download this worksheet.

Log in

Not a member? Please sign up to gain complete access.

Sign up

www.mathworksheets4kids.com

7)

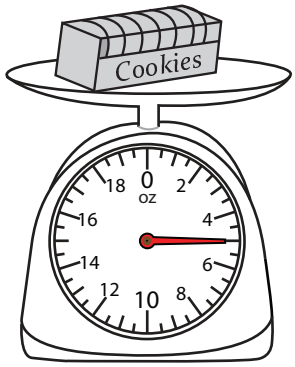

_____ oz

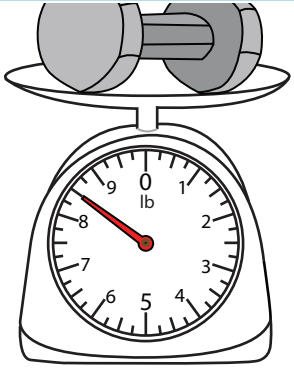

_____ lb

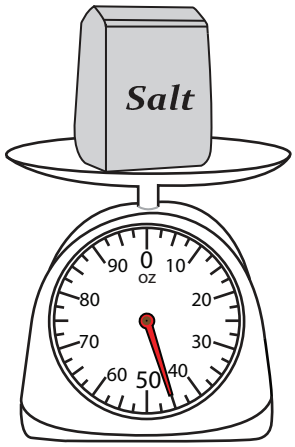

_____ oz

Name : _____ **Answer key** Score : _____

MS3

Measuring Weight - Customary Units

Measure the weight of each object.

1)

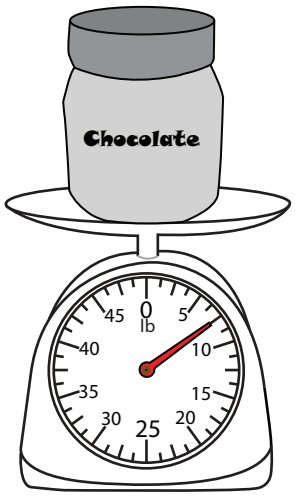

$7\frac{1}{2}$

2)

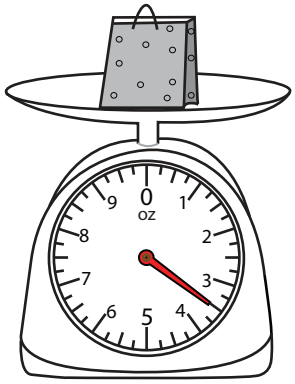

3)

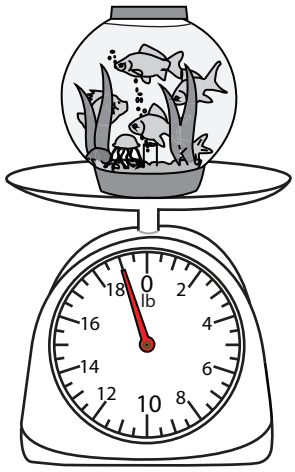

19 lb

4)

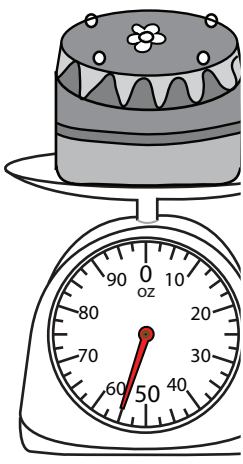

55 o

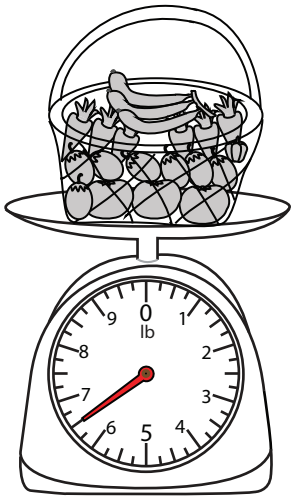

$6\frac{1}{2}$ lb

PREVIEW

Access the largest collection of worksheets for just **$19.95** per year!

Members, please log in to download this worksheet.

Log in

Not a member? Please sign up to gain complete access.

Sign up

www.mathworksheets4kids.com

7)

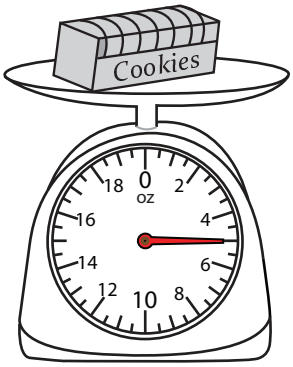

5 oz

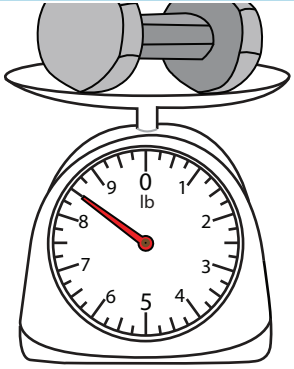

$8\frac{1}{2}$ lb

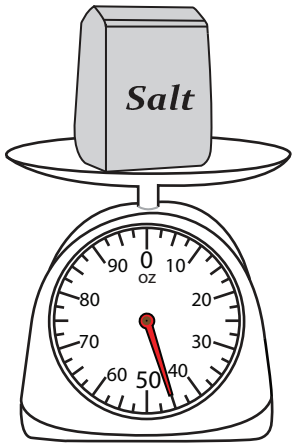

45 oz