Name : _____ Score : _____

ES2

Measuring Weight - Metric Units

Measure the weight of each object.

1)

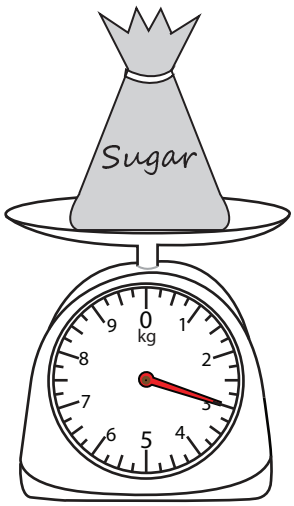

_____

2)

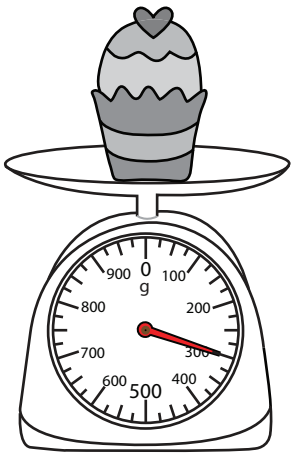

3)

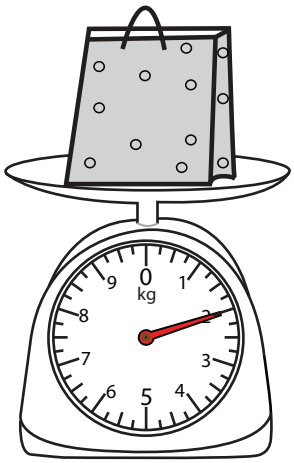

_____ kg

4)

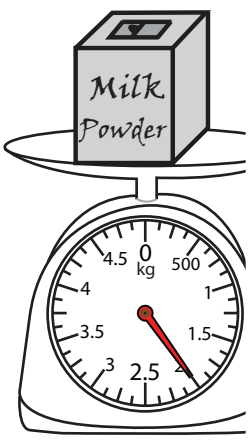

_____ l

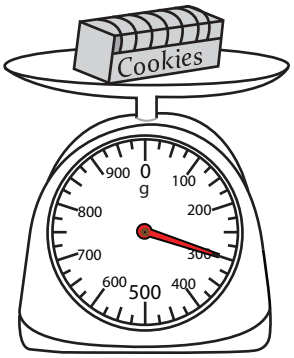

_____ g

PREVIEW

Access the largest collection of worksheets for just $19.95 per year!

Members, please log in to download this worksheet.

Log in

Not a member? Please sign up to gain complete access.

Sign up

www.mathworksheets4kids.com

7)

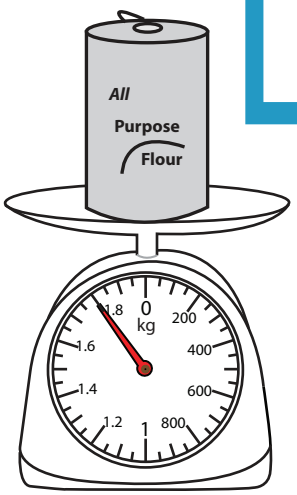

_____ kg

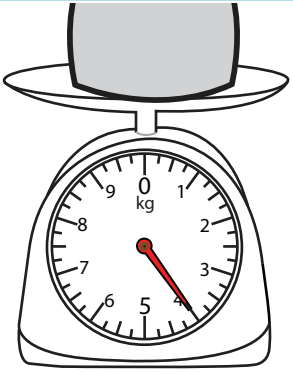

_____ kg

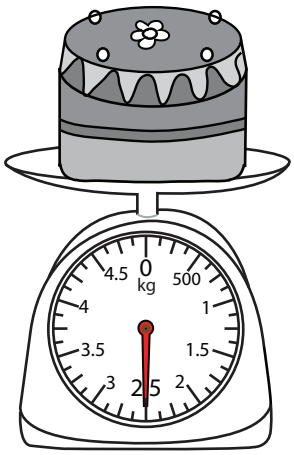

_____ kg

Name : _____ **Answer key** Score : _____

ES2

Measuring Weight - Metric Units

Measure the weight of each object.

1)

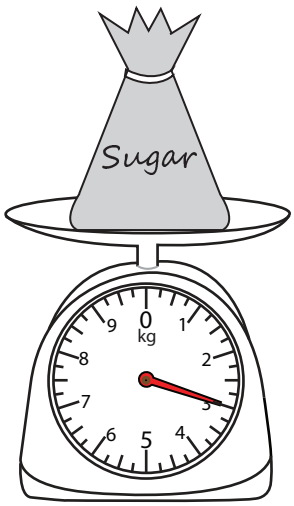

3 _____

2)

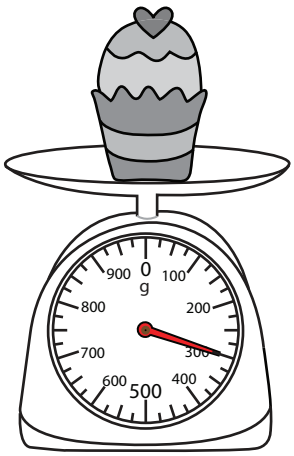

3)

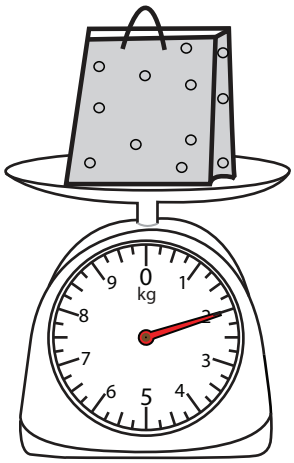

2 _____ kg

4)

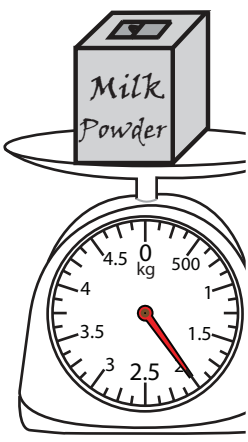

2 _____ l

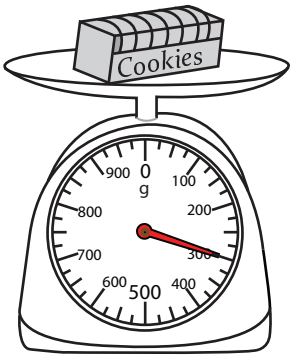

300 _____ g

7)

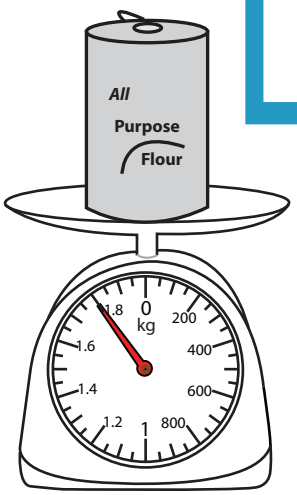

1.8 _____ kg

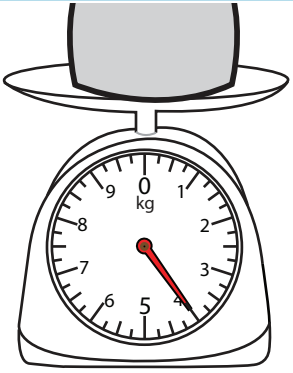

4 _____ kg

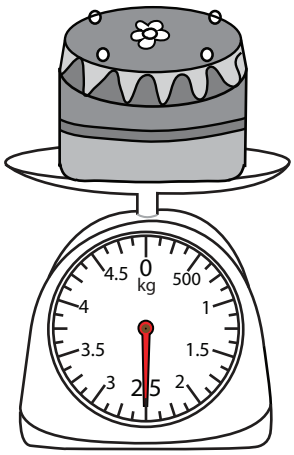

2.5 _____ kg

PREVIEW

Access the largest collection of worksheets for just $19.95 per year!

Members, please log in to download this worksheet.

Log in

Not a member? Please sign up to gain complete access.

Sign up

www.mathworksheets4kids.com