Name : _____ Score : _____

ES3

Measuring Weight - Metric Units

Measure the weight of each object.

1)

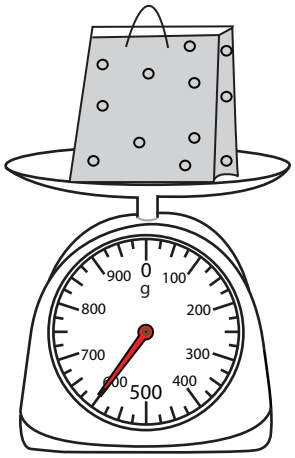

_____

2)

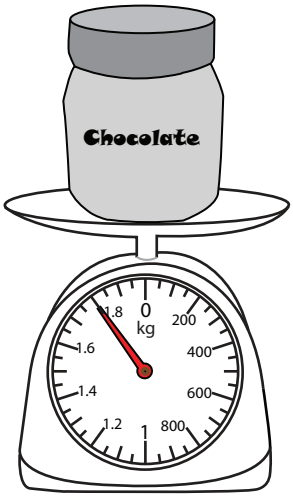

3)

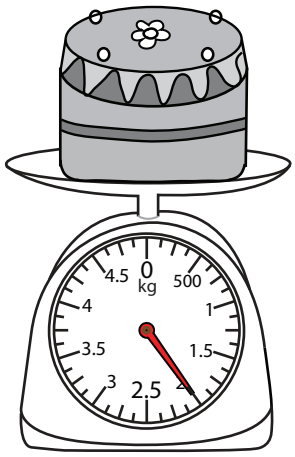

_____ kg

4)

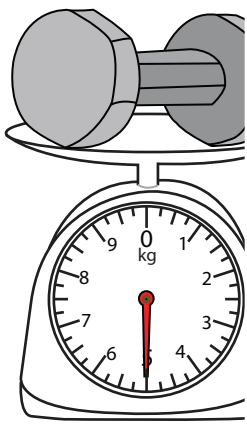

_____

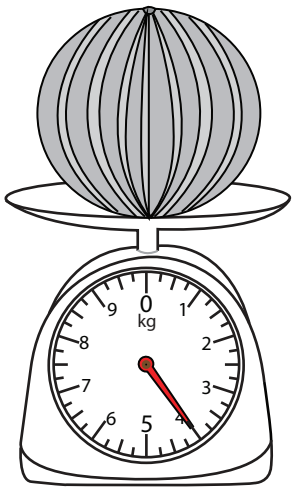

_____ kg

7)

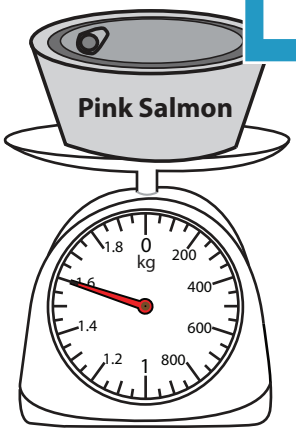

_____ kg

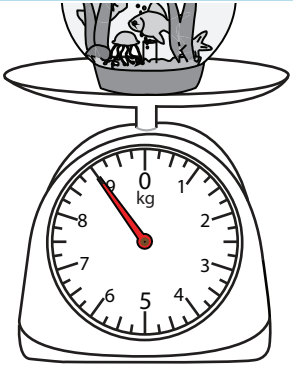

_____ kg

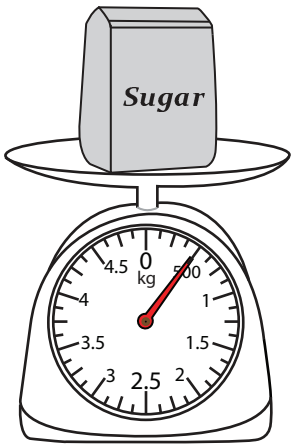

_____ g

PREVIEW

Access the largest collection of worksheets for just $19.95 per year!

Members, please log in to download this worksheet.

Log in

Not a member? Please sign up to gain complete access.

Sign up

www.mathworksheets4kids.com

Name : _____ **Answer key** Score : _____

ES3

Measuring Weight - Metric Units

Measure the weight of each object.

1)

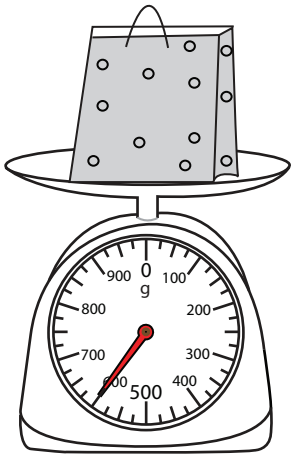

600 _____

2)

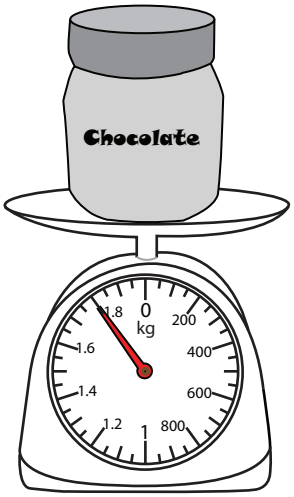

3)

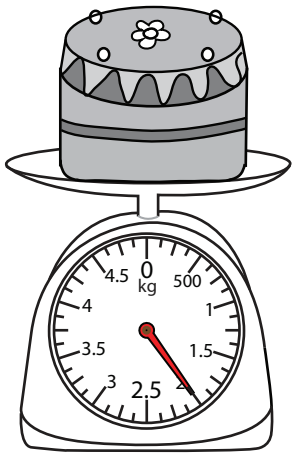

2 _____ kg

4)

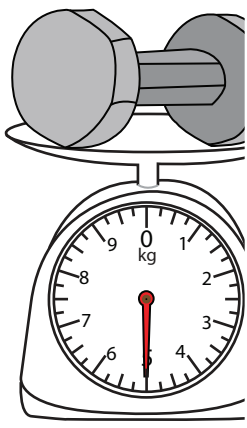

5 _____

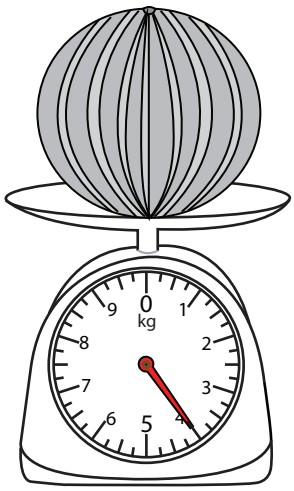

4 _____ kg

7)

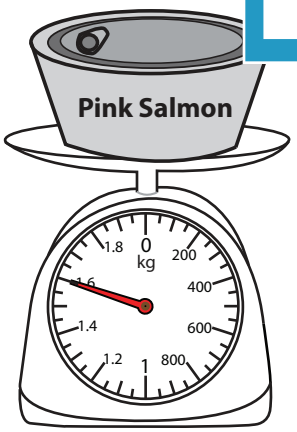

1.6 _____ kg

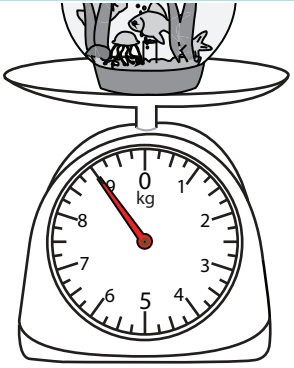

9 _____ kg

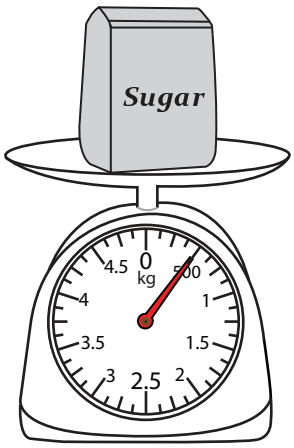

500 _____ g

PREVIEW

Access the largest collection of worksheets for just $19.95 per year!

Members, please log in to download this worksheet.

Log in

Not a member? Please sign up to gain complete access.

Sign up

www.mathworksheets4kids.com