Name : _____ Score : _____

DS2

Measuring Weight - Metric Units

Measure the weight of each object.

1)

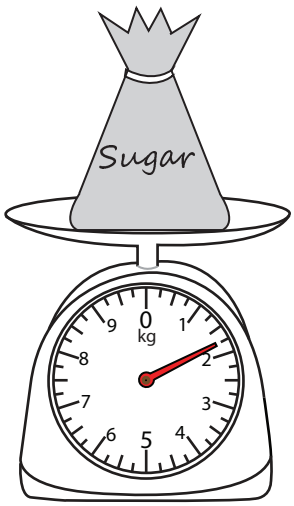

_____

2)

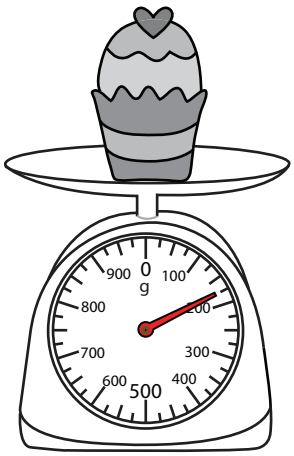

3)

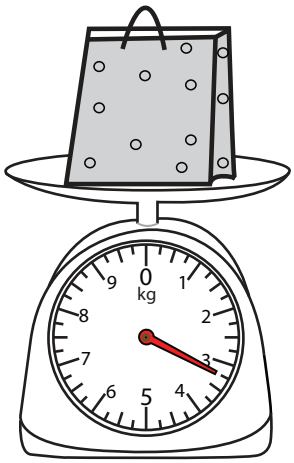

_____ kg

4)

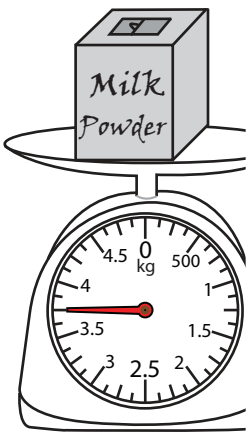

_____

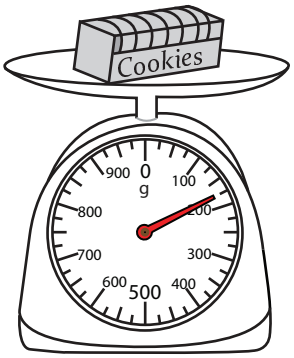

_____ g

7)

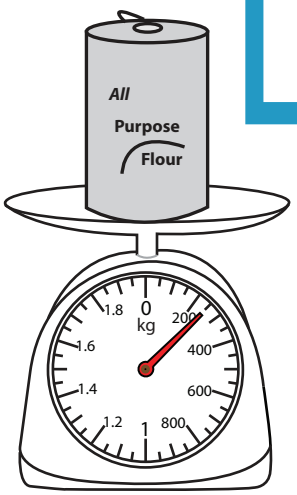

_____ g

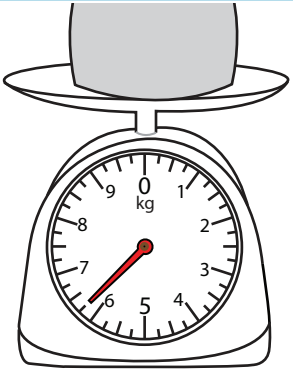

_____ kg

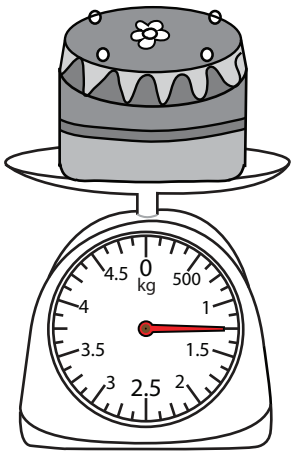

_____ kg

PREVIEW

Access the largest collection of worksheets for just $19.95 per year!

Members, please log in to download this worksheet.

Log in

Not a member? Please sign up to gain complete access.

Sign up

www.mathworksheets4kids.com

Name : _____ **Answer key** Score : _____

DS2

Measuring Weight - Metric Units

Measure the weight of each object.

1)

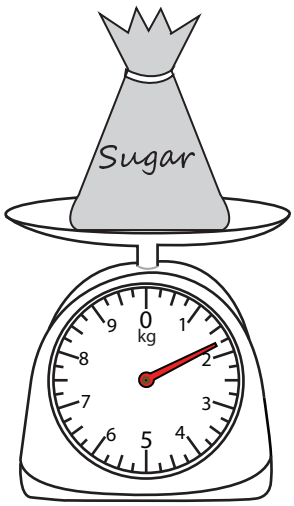

1.75

2)

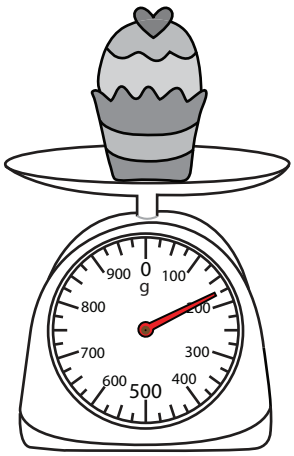

3)

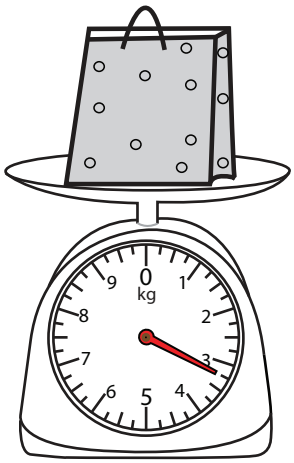

3.25 kg

4)

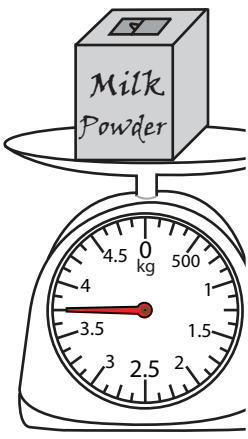

3.75

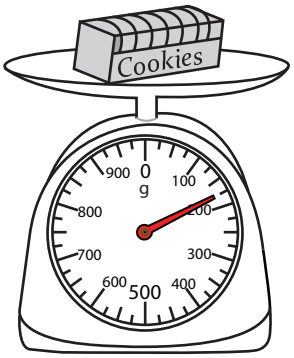

175 g

PREVIEW

Access the largest collection of worksheets for just **$19.95** per year!

Members, please log in to download this worksheet.

Log in

Not a member? Please sign up to gain complete access.

Sign up

www.mathworksheets4kids.com

7)

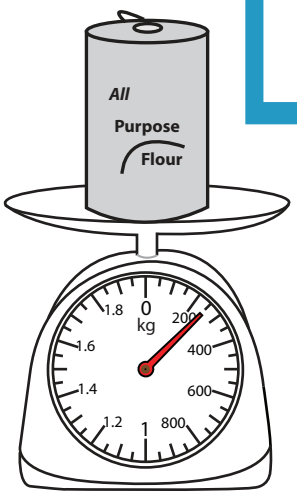

250 g

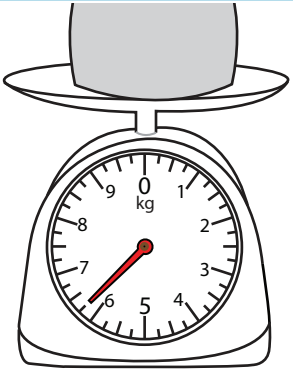

6.25 kg

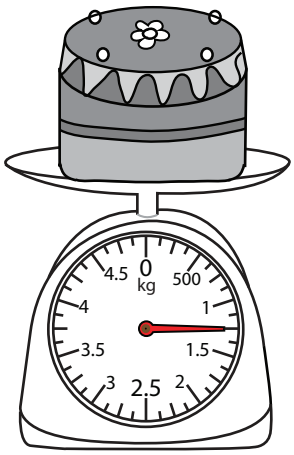

1.25 kg