Name : _____ Score : _____

MS2

Measuring Weight - Metric Units

Measure the weight of each object.

1)

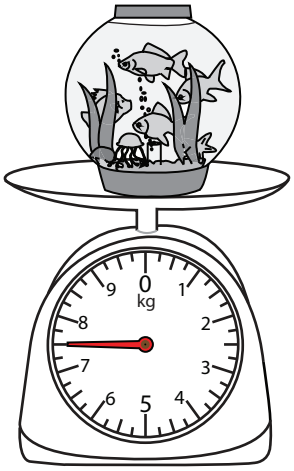

_____ k

2)

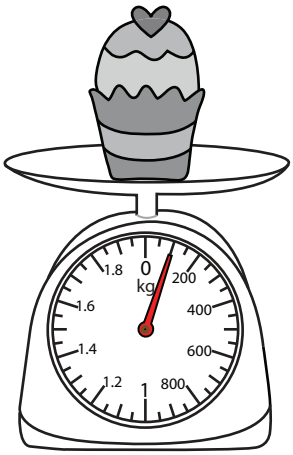

3)

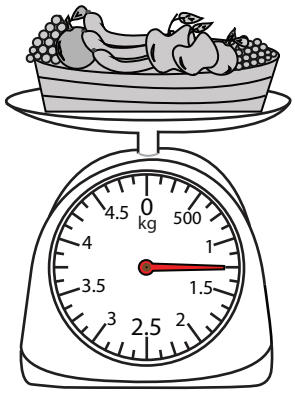

_____ kg

4)

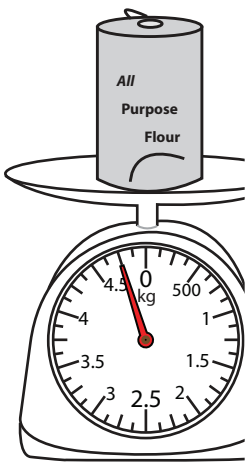

_____ k

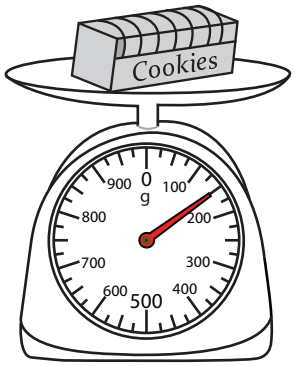

_____ g

7)

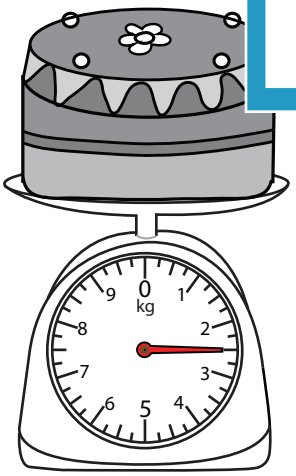

_____ kg

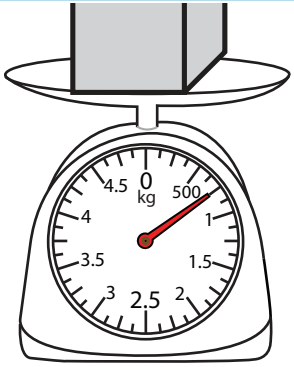

_____ g

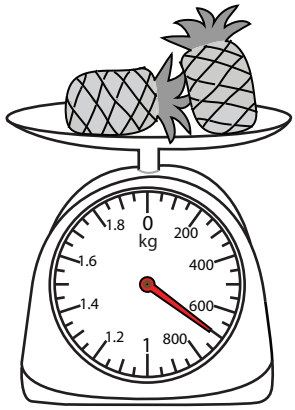

_____ g

PREVIEW

Access the largest collection of worksheets for just $19.95 per year!

Members, please log in to download this worksheet.

Log in

Not a member? Please sign up to gain complete access.

Sign up

www.mathworksheets4kids.com

Name : _____ **Answer key** Score : _____

MS2

Measuring Weight - Metric Units

Measure the weight of each object.

1)

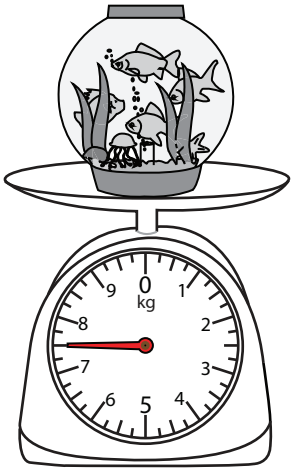

7.5 k

2)

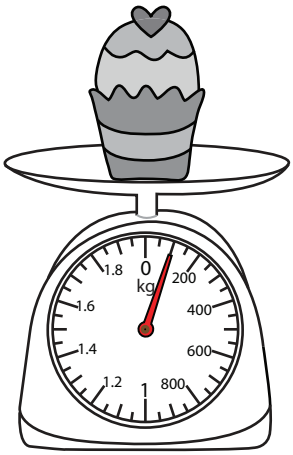

3)

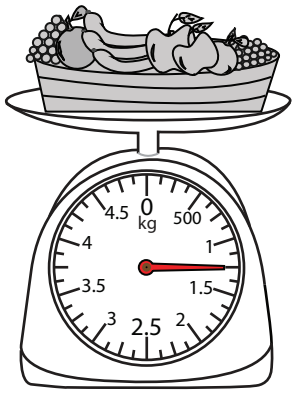

1.25 kg

4)

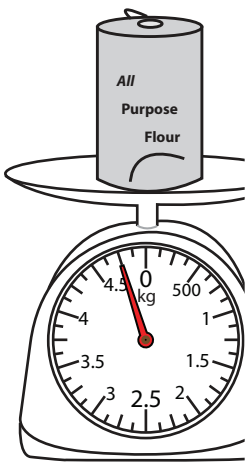

4.75 l

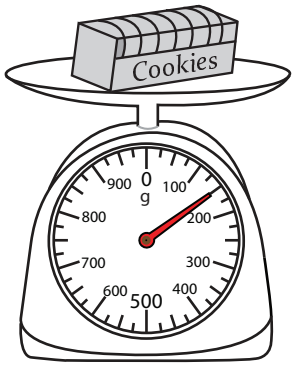

150 g

7)

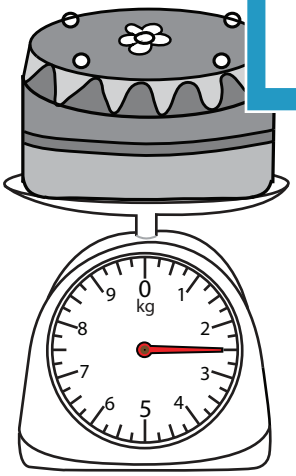

2.5 kg

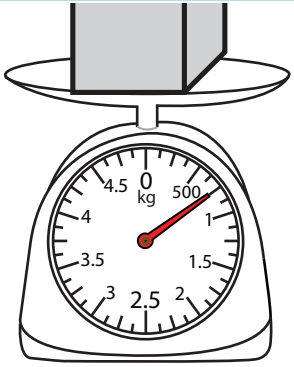

750 g

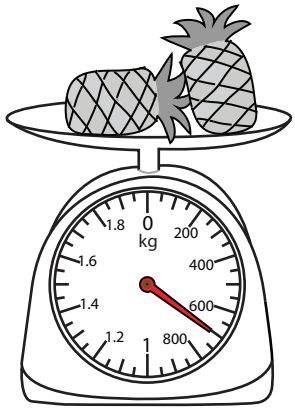

700 g

PREVIEW

Access the largest collection of worksheets for just $19.95 per year!

Members, please log in to download this worksheet.

Log in

Not a member? Please sign up to gain complete access.

Sign up

www.mathworksheets4kids.com