Name : _____ Score : _____

MS3

Measuring Weight - Metric Units

Measure the weight of each object.

1)

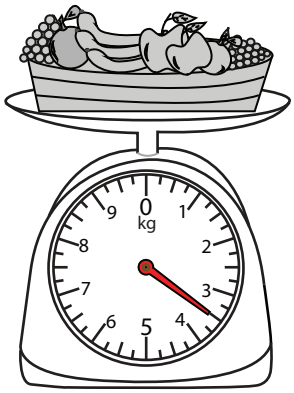

_____

2)

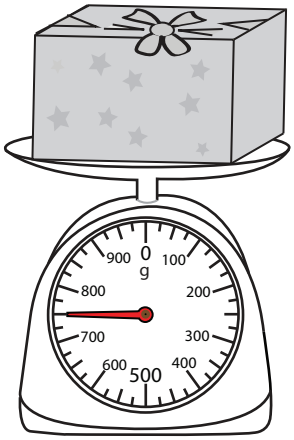

3)

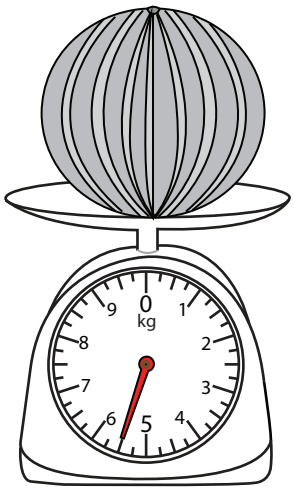

_____ kg

4)

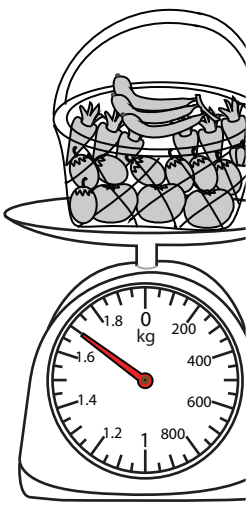

_____ k

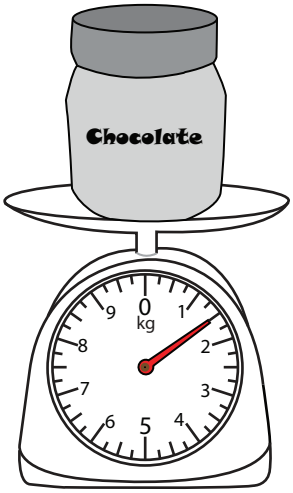

_____ kg

7)

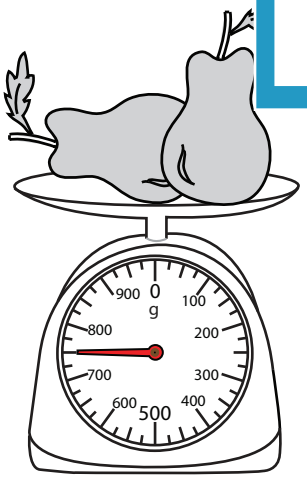

_____ g

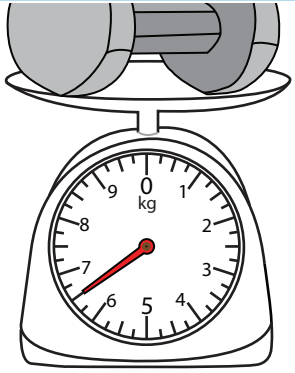

_____ kg

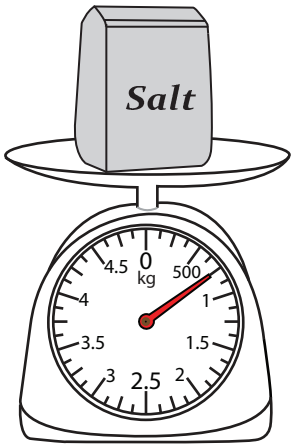

_____ g

PREVIEW

Access the largest collection of worksheets for just $19.95 per year!

Members, please log in to download this worksheet.

Log in

Not a member? Please sign up to gain complete access.

Sign up

www.mathworksheets4kids.com

Name : _____ **Answer key** Score : _____

MS3

Measuring Weight - Metric Units

Measure the weight of each object.

1)

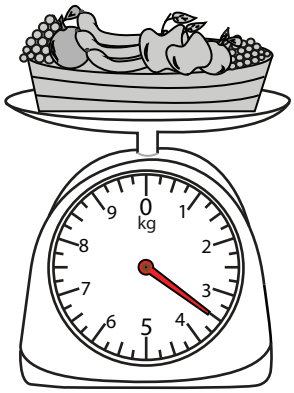

3.5

2)

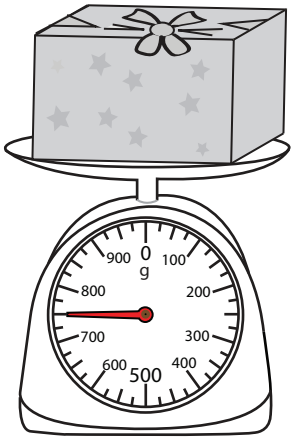

3)

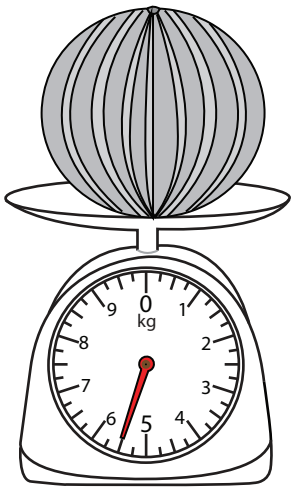

5.5 kg

4)

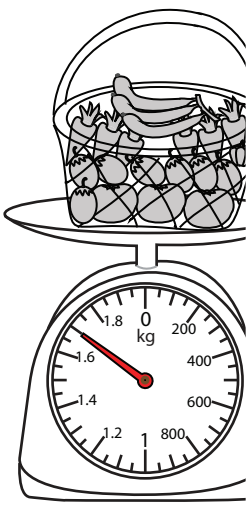

1.7 k

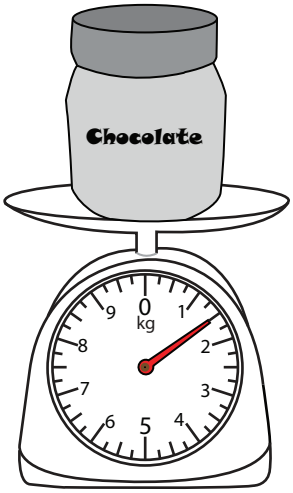

1.5 kg

7)

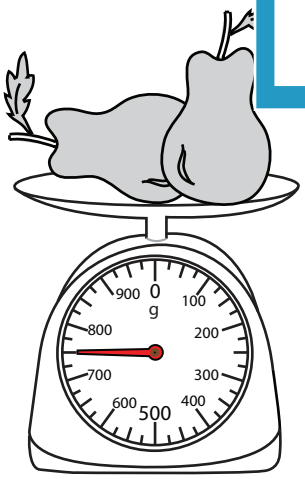

750 g

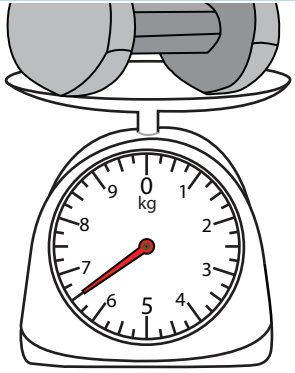

6.5 kg

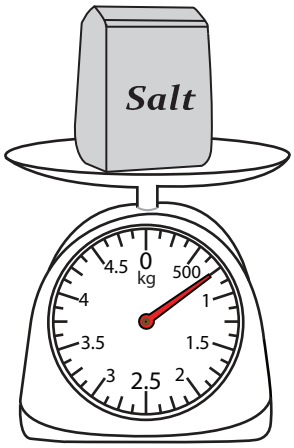

750 g

PREVIEW

Access the largest collection of worksheets for just $19.95 per year!

Members, please log in to download this worksheet.

Log in

Not a member? Please sign up to gain complete access.

Sign up

www.mathworksheets4kids.com