Name : _____ Score : _____

ES1

Weight Calculation - Metric Units

Calculate the weight.

1) 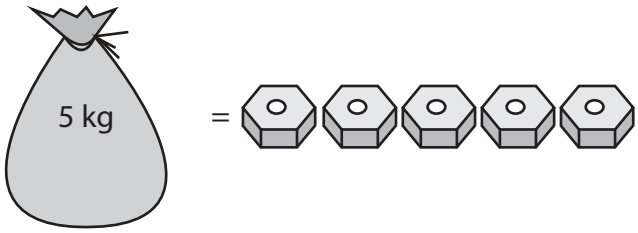

Weight of each = _____kg

2) 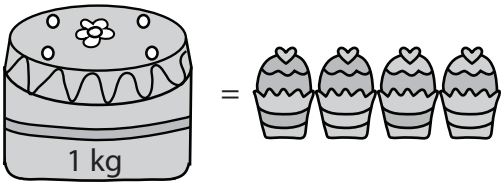

Weight of each = _____g

3) 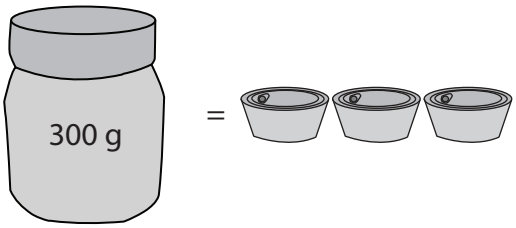

Weight of each = _____g

4) 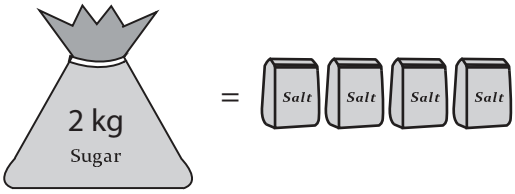

Weight of each = _____g

5) 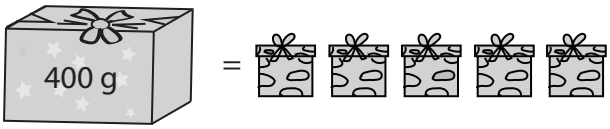

Weight of each = _____g

6) 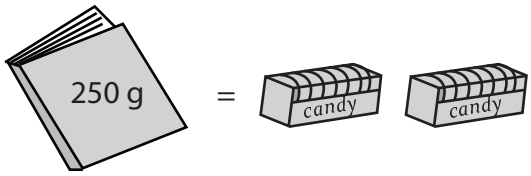

Weight of each = _____g

7) 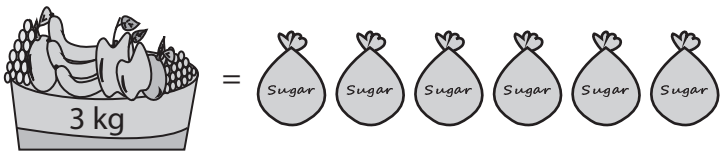

Weight of each = _____g

Name : _____ Score : _____

Answer key

ES1

Weight Calculation - Metric Units

Calculate the weight.

1) 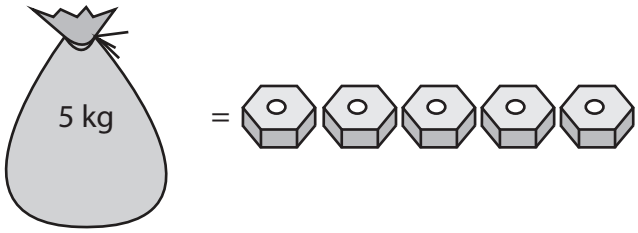

Weight of each = **1** kg

2) 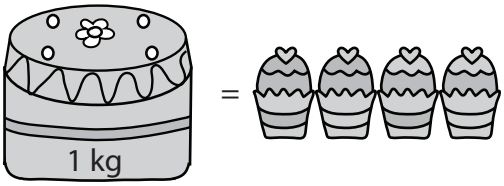

Weight of each = **250** g

3) 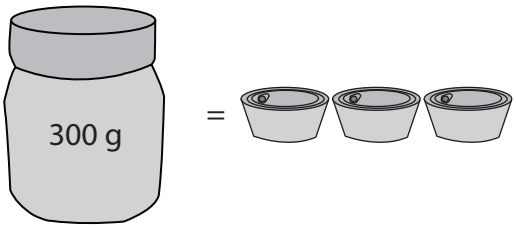

Weight of each = **100** g

4) 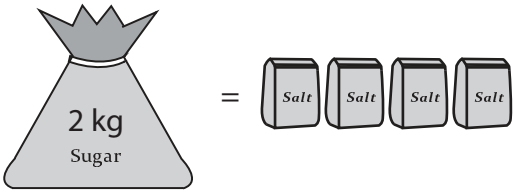

Weight of each = **500** g

5) 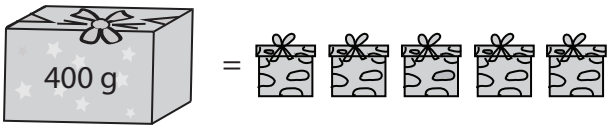

Weight of each = **80** g

6) 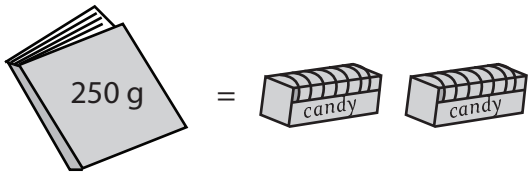

Weight of each = **125** g

7) 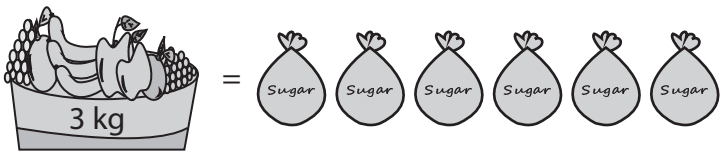

Weight of each = **500** g