2nd Grade

Data & Graphs

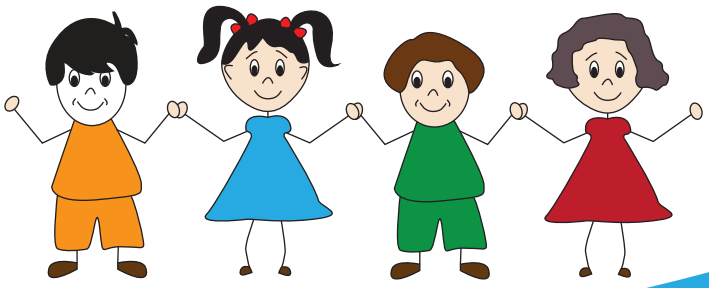

Banana Eating	
Name	Number of Bananas
Amy	𝍸 𝍸 𝍸
Mike	𝍸 IIII
Julie	𝍸 𝍸 𝍸 III
Tony	𝍸 I
Ellen	𝍸 IIII

MathWorksheets4Kids.com

Workbook I

Picture Graph - Bakery Items

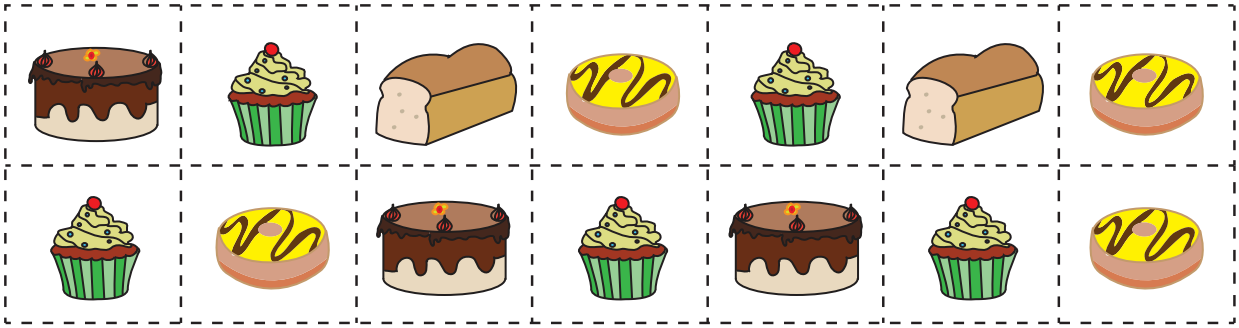

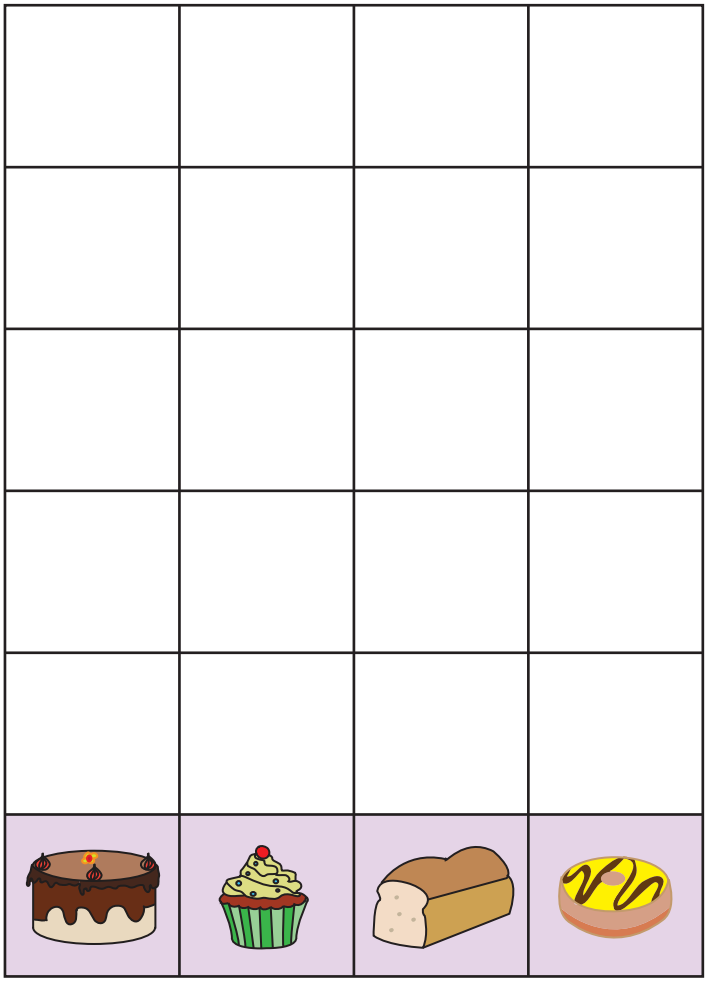

Cut out each bakery item and paste it on the graph above the same kind.
Based on the graph, answer the questions.

1)

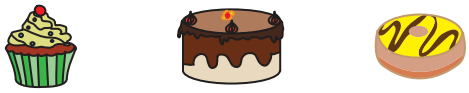

Which has the most?

2) How many more 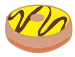 than 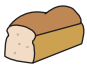 ?

_____

3) How many 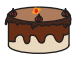 are there?

_____

© mathworksheets4kids.com

Picture Graph - Richard's Farm Animals

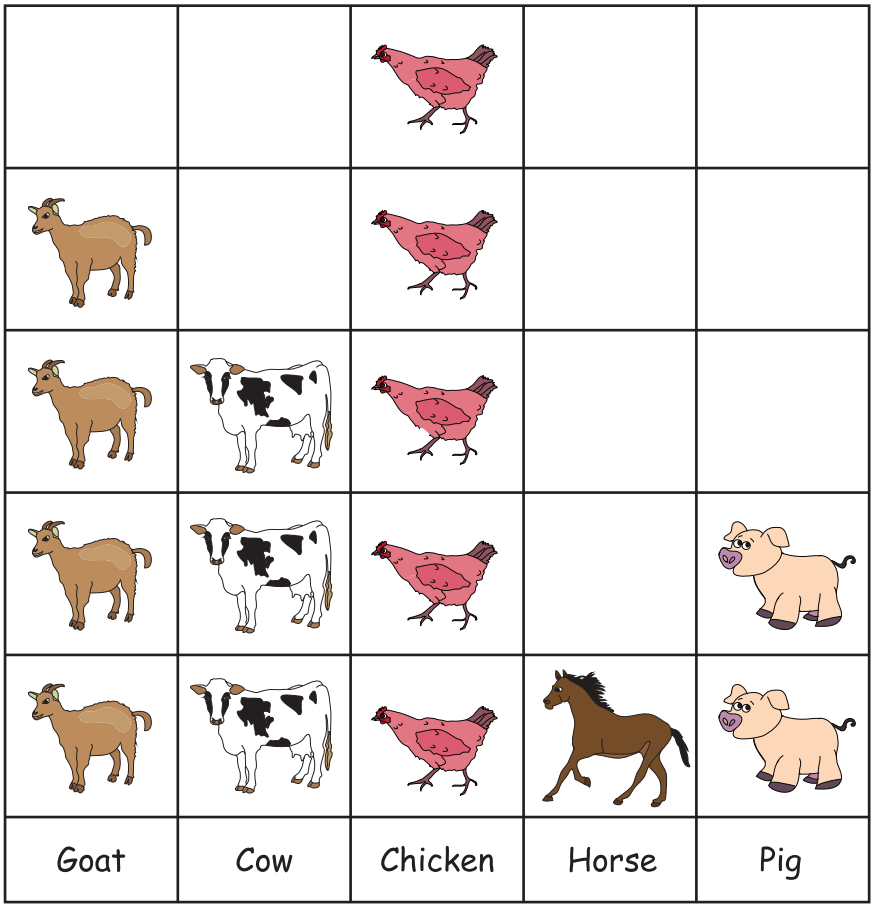

Richard, a farmer, owns some farm animals. Picture graph shows the number of animals he has in his farm. Use the picture graph to answer the questions.

Richard's Farm Animals

1) Which animal is fewest? _____

2) How many goats are there? _____

3) Are there more chickens or cows? _____

4) Which animal counts to 2? _____

5) How many animals are there in the farm? _____

© mathworksheets4kids.com

Pages 3 to 6 are available only for members.

Subscribe to unlock 200+ math workbooks and 40,000+ worksheets in all subjects.

Scroll down for additional free pages.

Bar Graph - Garden Creatures

Lily collected a data of garden creatures that she saw while walking through her garden.
Help Lilly to draw a bar graph to represent the data.

Ladybug	Grasshopper	Dragonfly	Butterfly
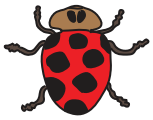	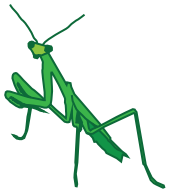	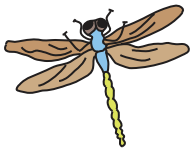	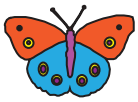
7	3	5	9

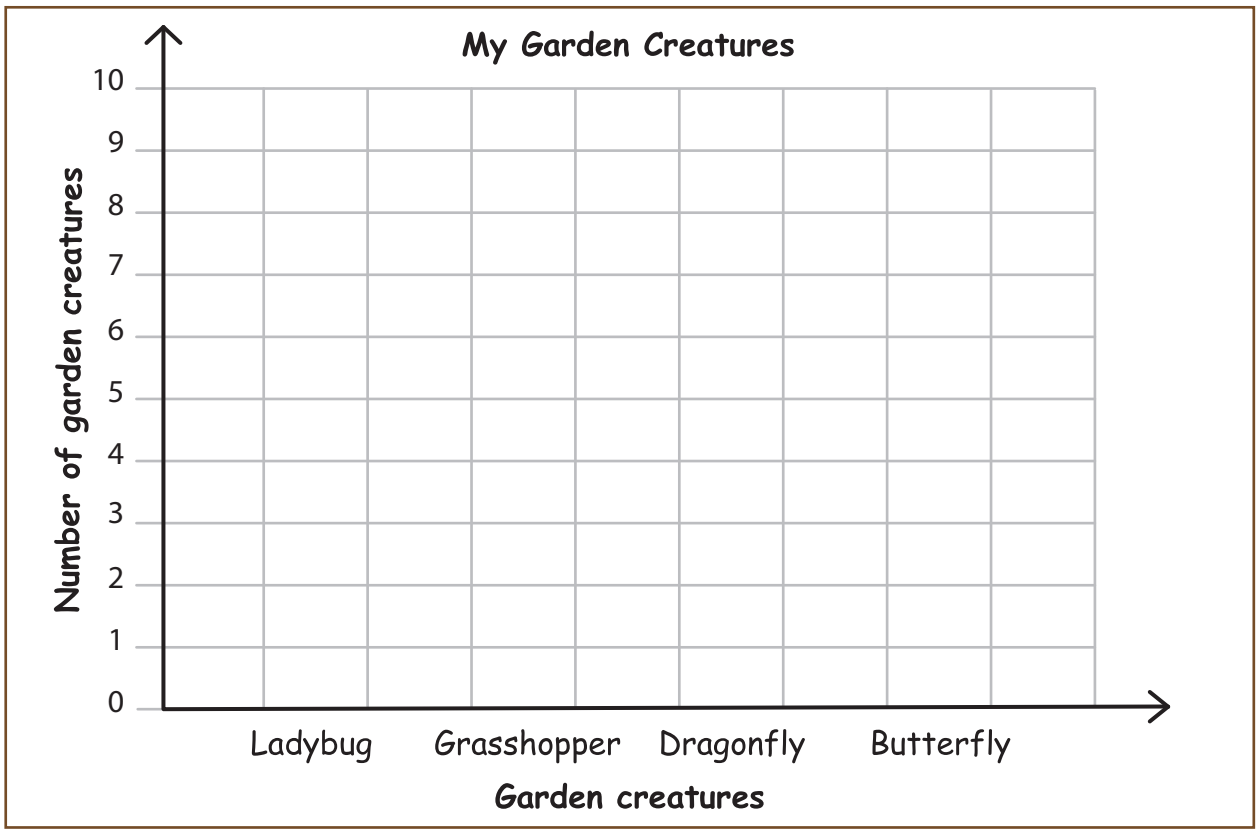

1) How many grasshoppers did she see? _____

2) Did she see more ladybugs or dragonflies? _____

3) Which creature did she the most? _____

4) Name all the four garden creatures.

_____

© mathworksheets4kids.com

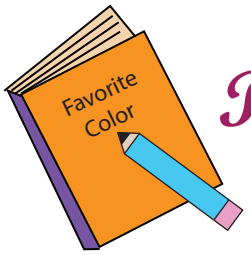

Bar Graph - Favorite Color

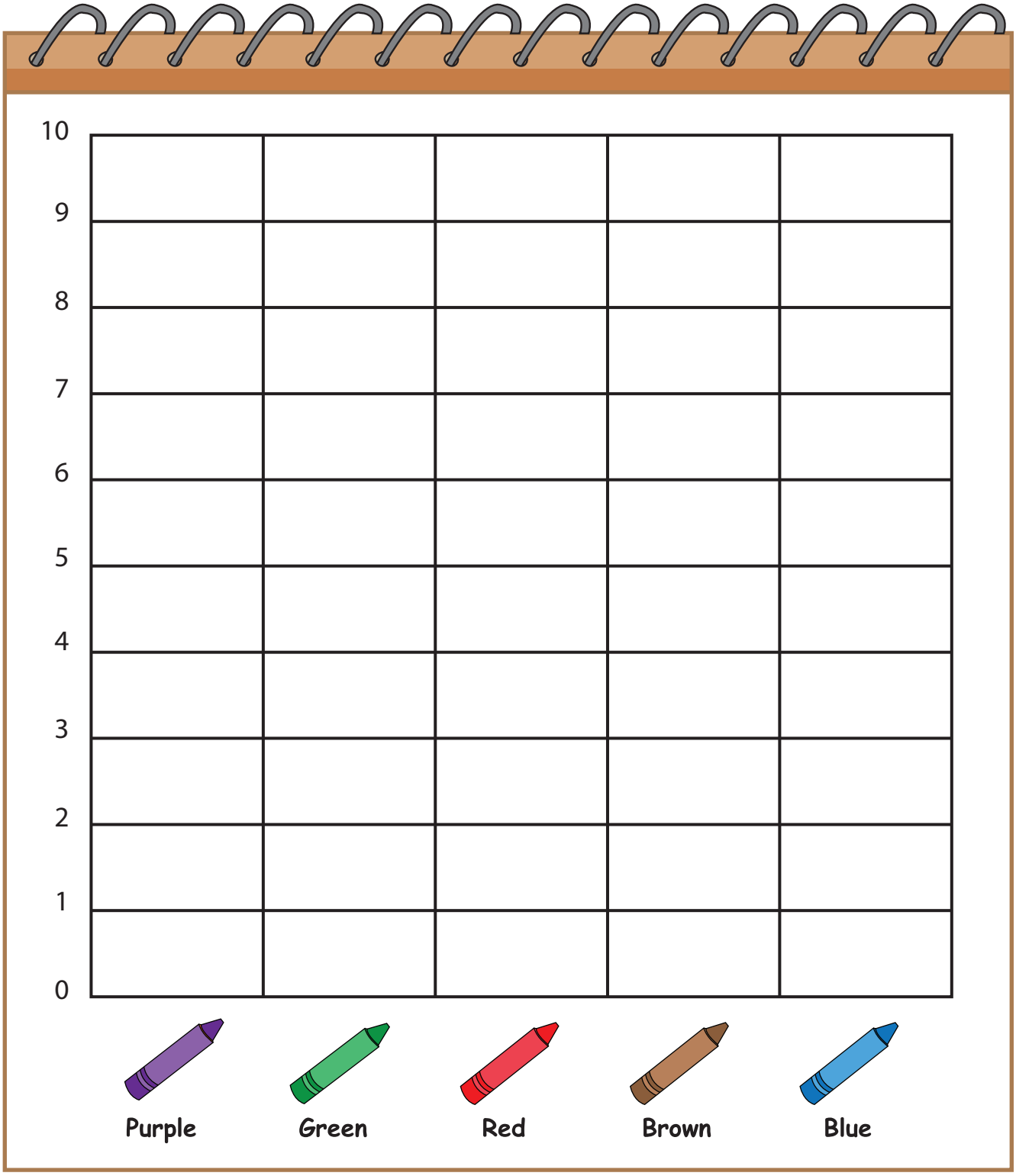

Take a survey among your friends and family on their favorite color.

© mathworksheets4kids.com