KG

Comparing Attributes

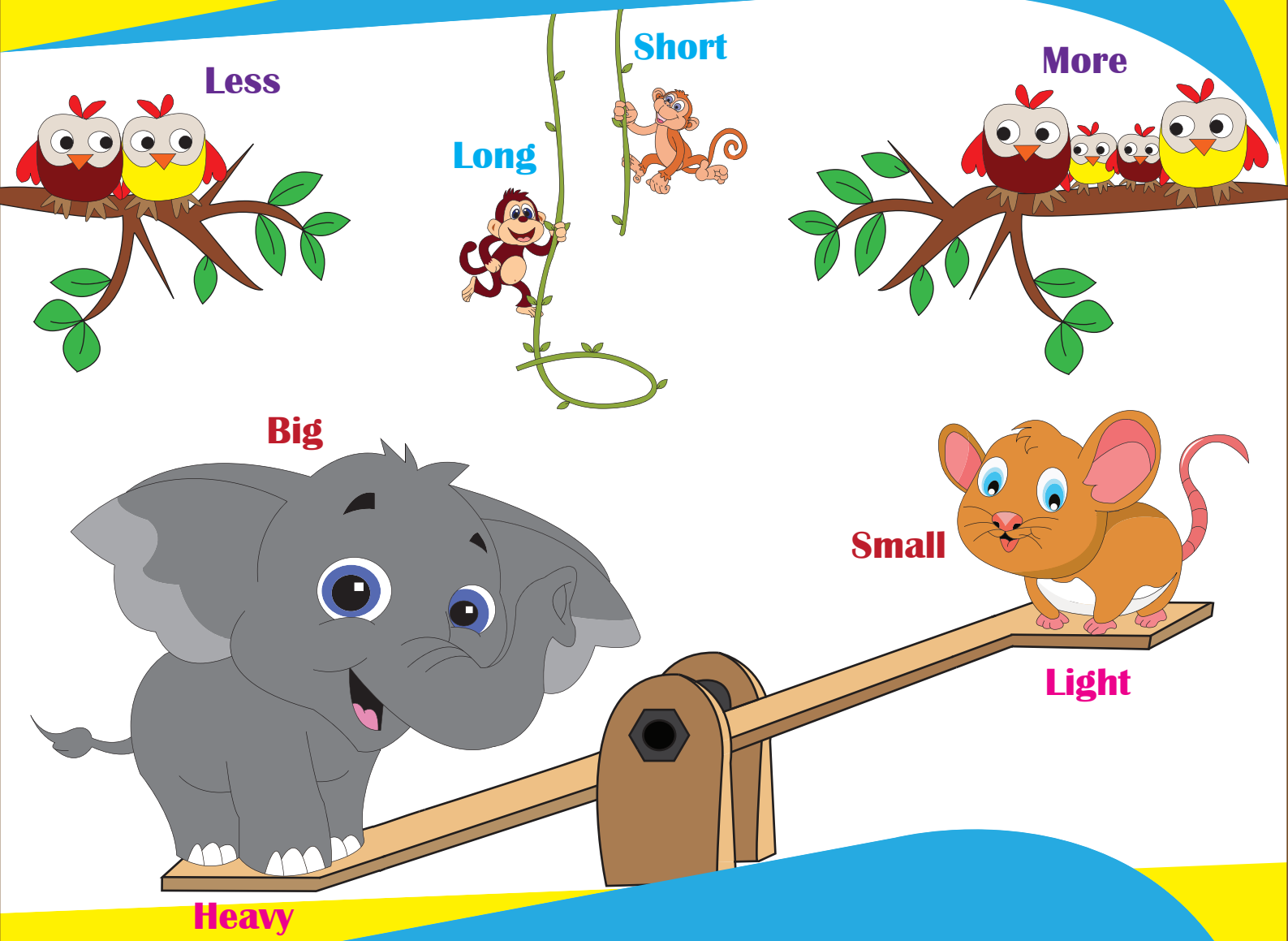

Workbook I

MathWorksheets4Kids.com

SAME VS DIFFERENT

Look at the object in section A. Circle the object in section B with the same size.

	A	B	
1)	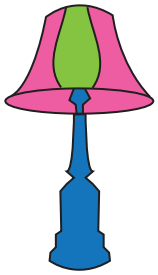	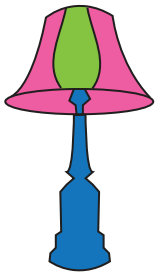	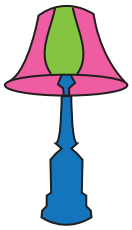
2)	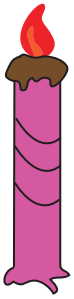	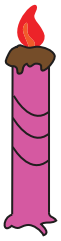	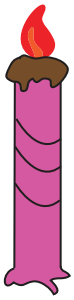
3)	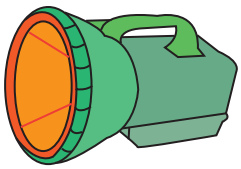	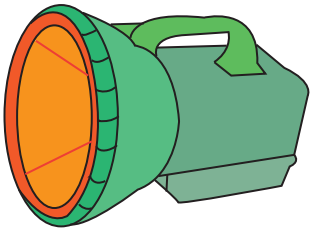	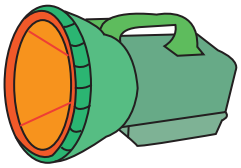
4)	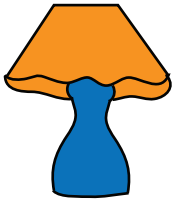	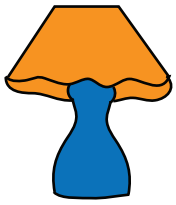	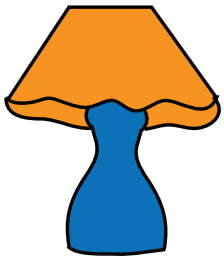
5)	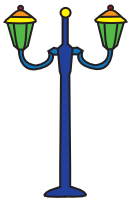	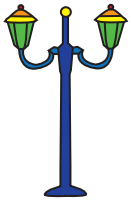	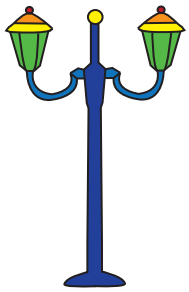

© mathworksheets4kids.com

Same vs Different

Color the pictures of same size in each section.

1)

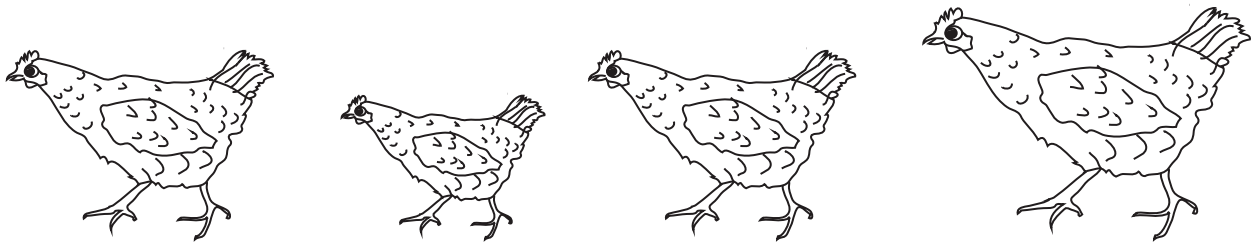

2)

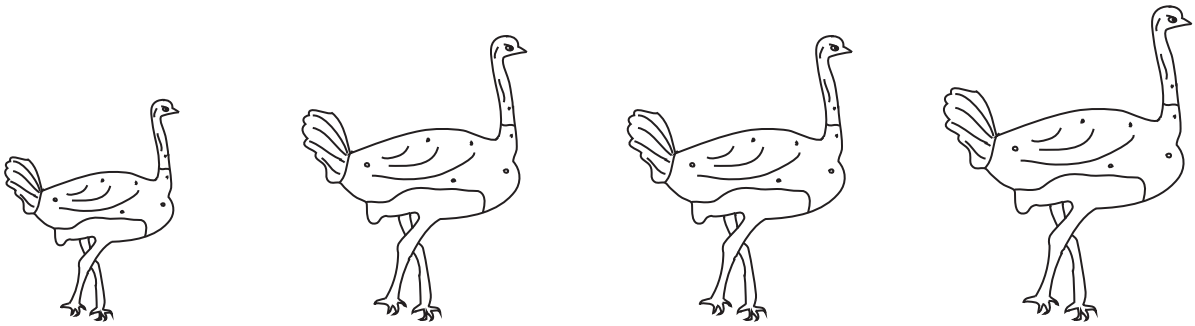

3)

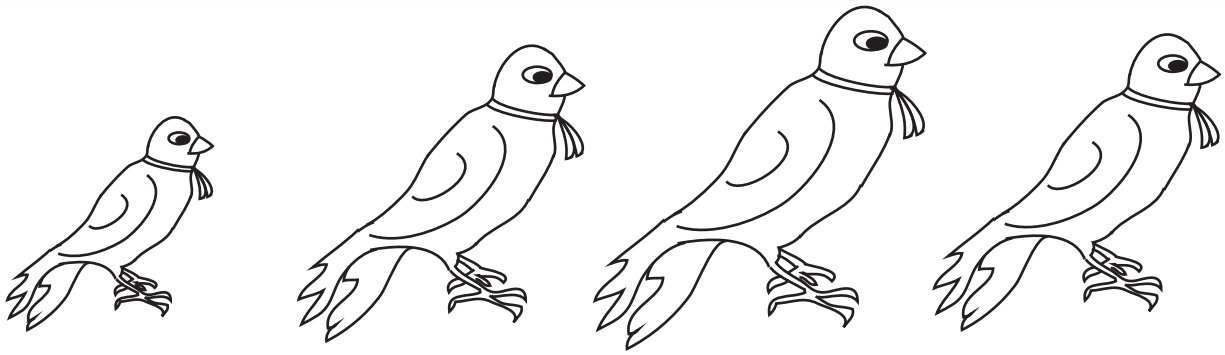

4)

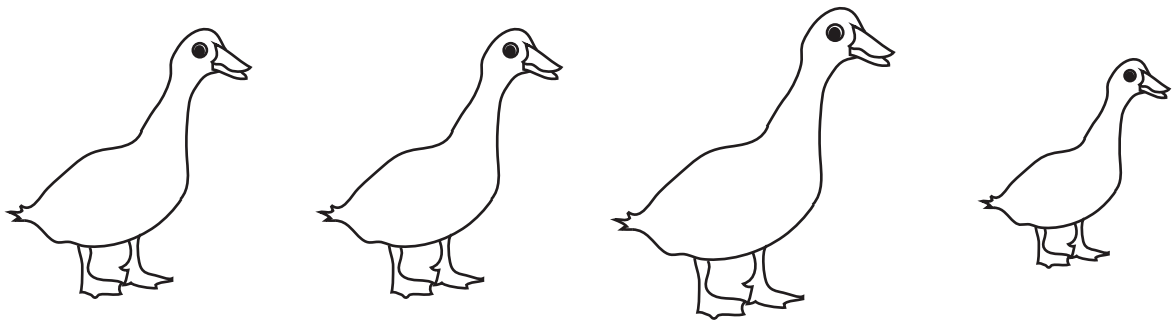

5)

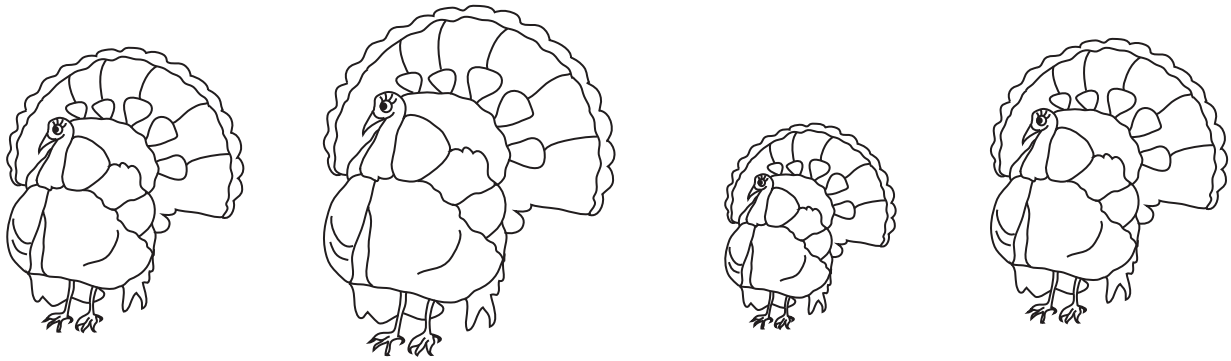

© mathworksheets4kids.com

Matching Same Objects

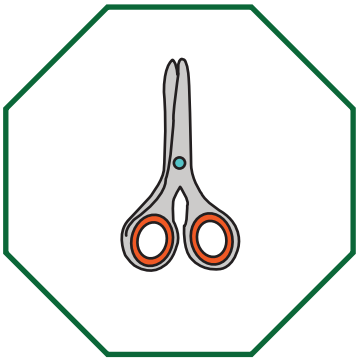

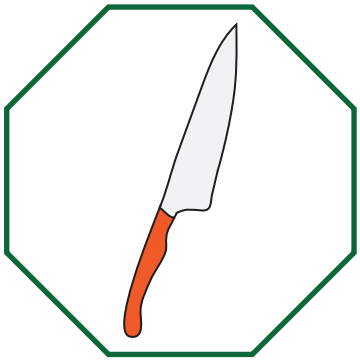

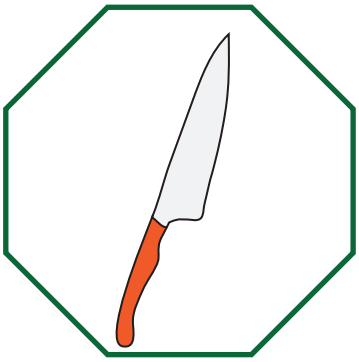

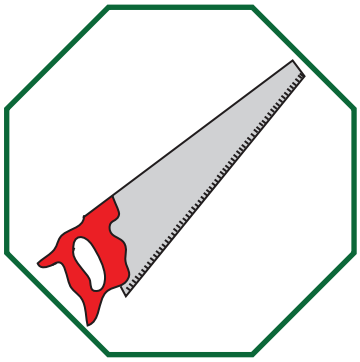

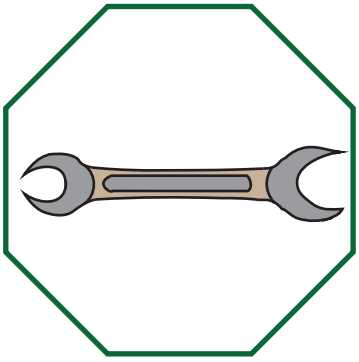

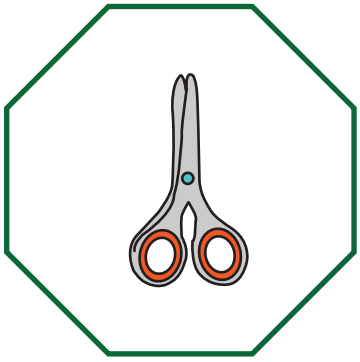

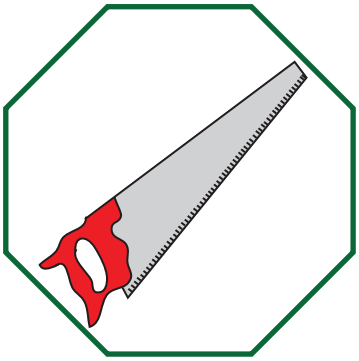

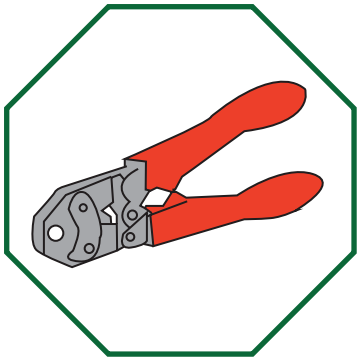

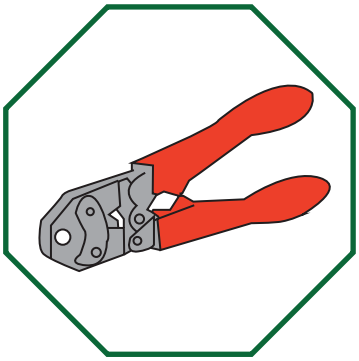

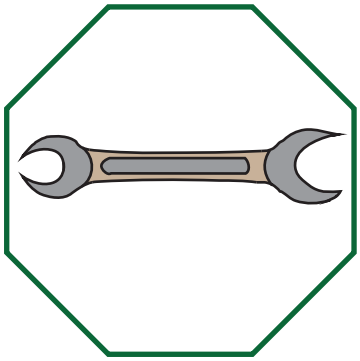

Draw a line to match the same objects.

© mathworksheets4kids.com

Same vs Different

Tick the picture from the right that is same as the picture from the left.

1)

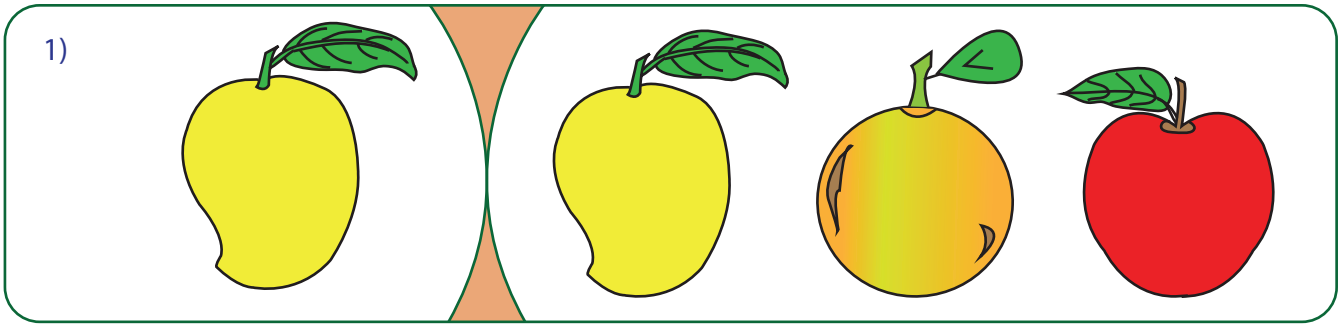

2)

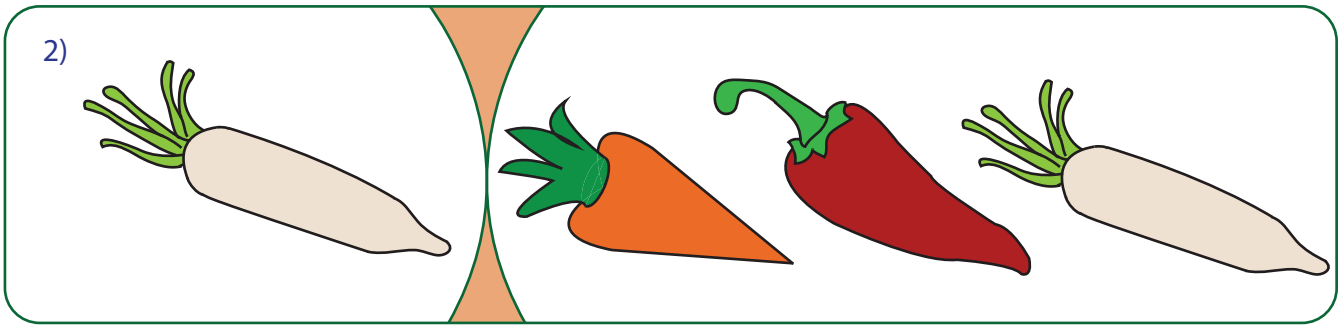

3)

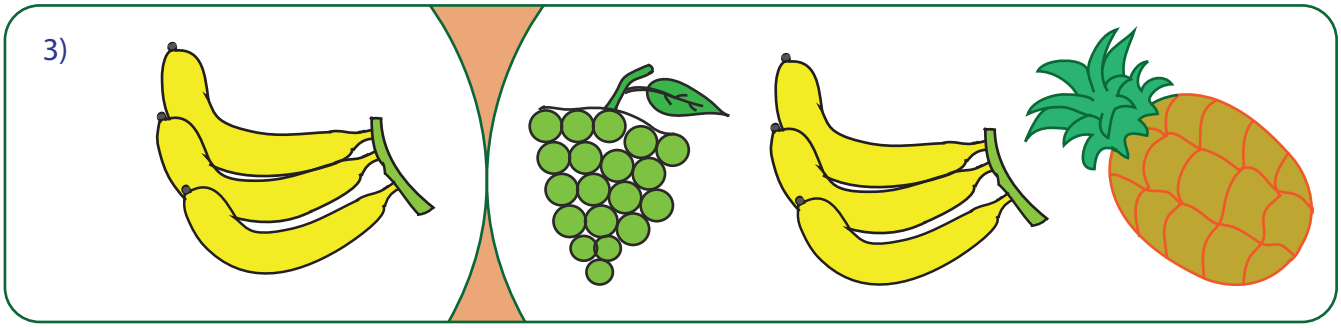

4)

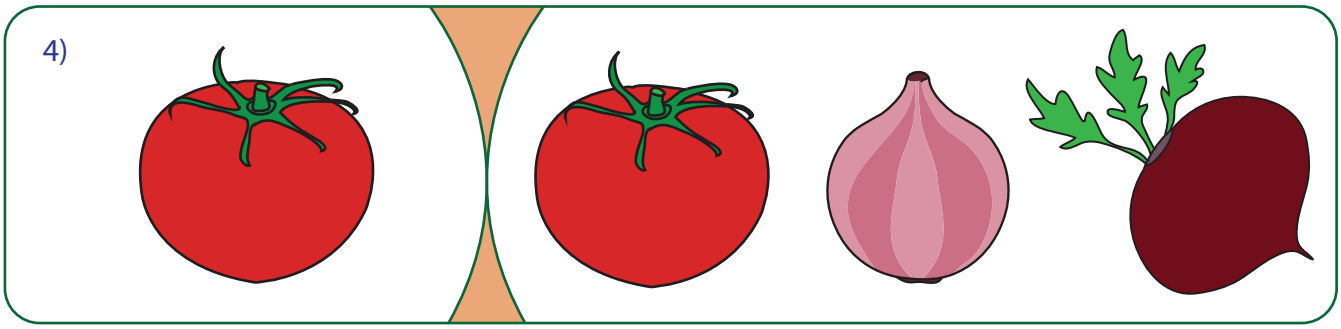

5)

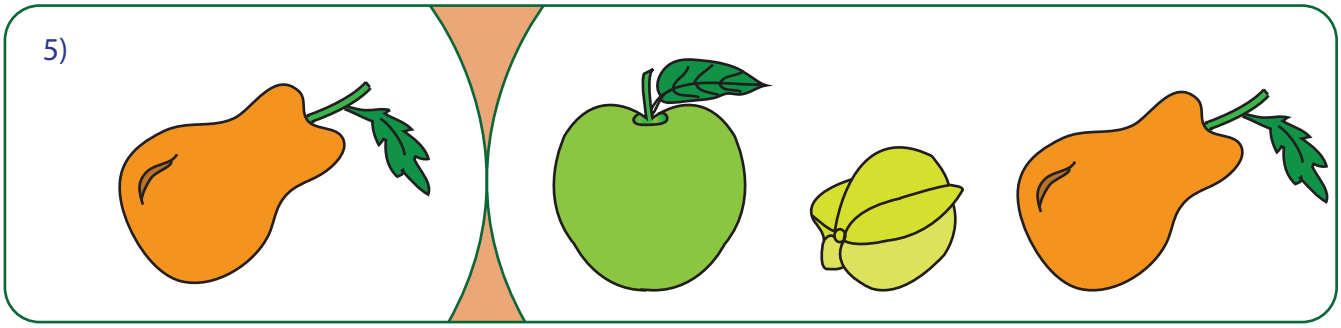

© mathworksheets4kids.com

Same vs Different

Circle the picture that is different in each row.

1)

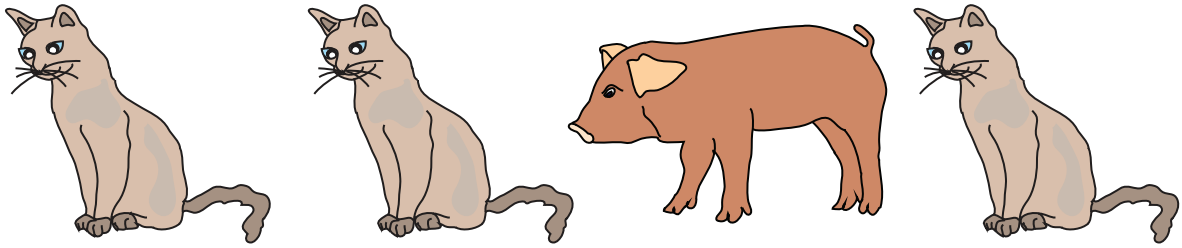

2)

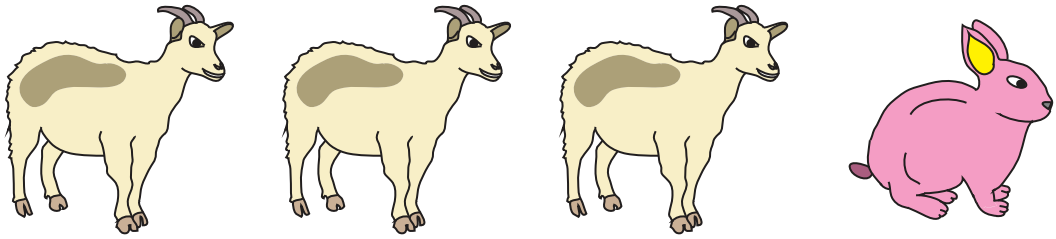

3)

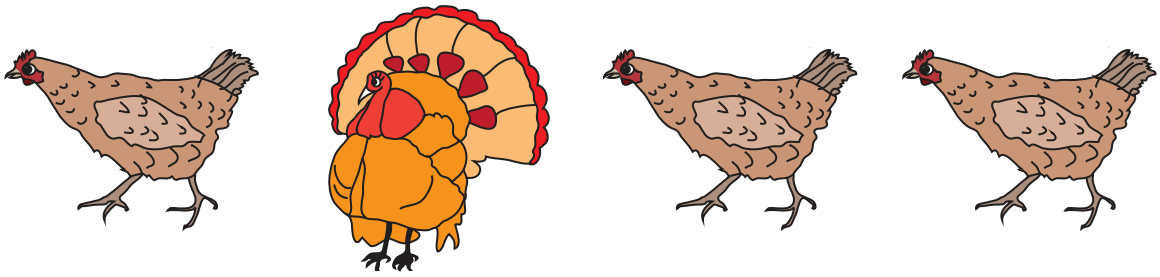

4)

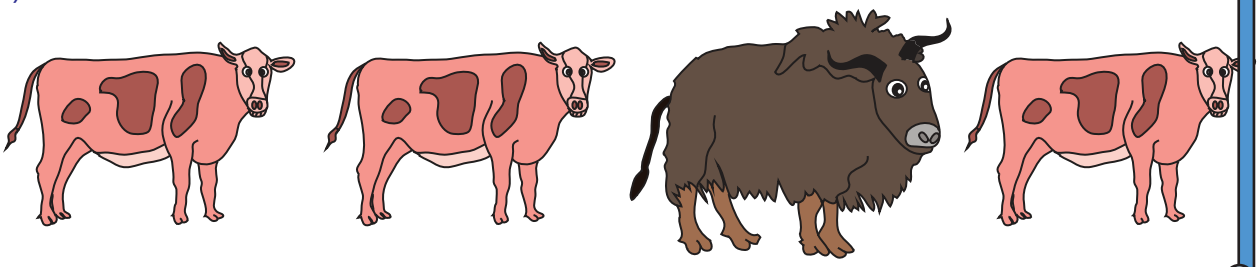

5)

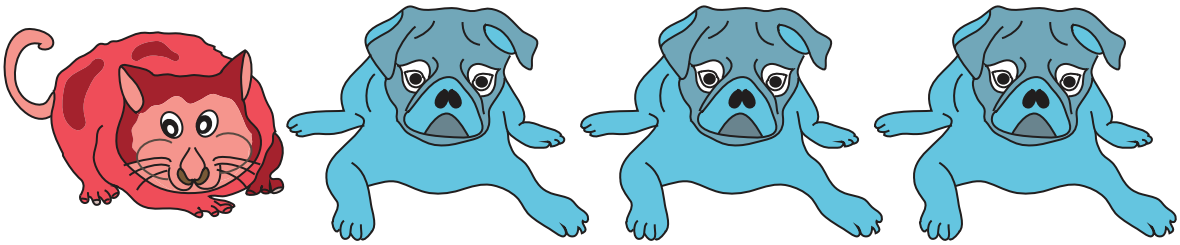

© mathworksheets4kids.com

Pages 6 to 24 are available only for members.

Subscribe to unlock 200+ math workbooks and 40,000+ worksheets in all subjects.

Scroll down for additional free pages.

More vs Less

1.

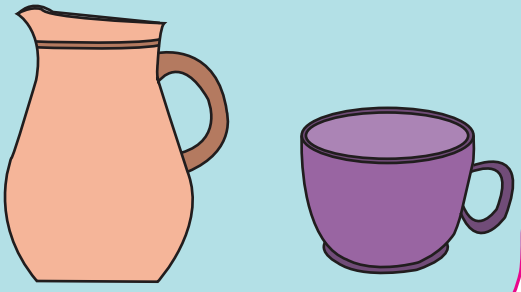

Tick the one that holds more liquid

2.

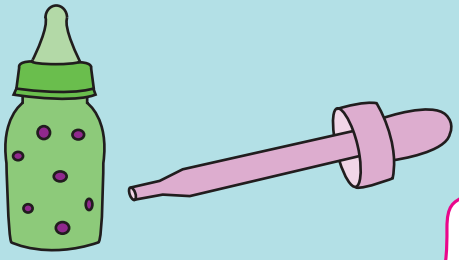

Tick the one that holds less liquid

3.

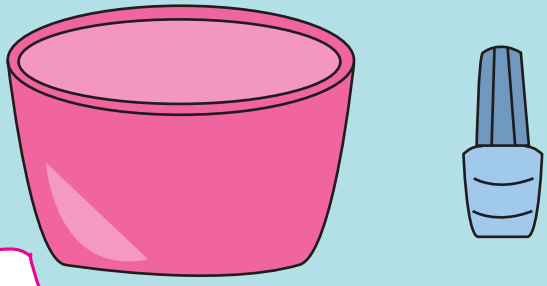

Tick the one that holds less liquid

4.

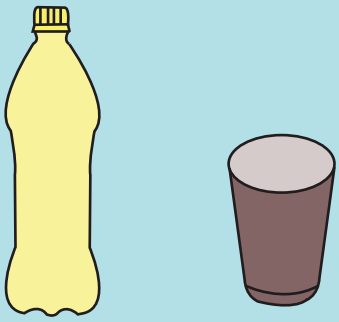

Tick the one that holds more liquid

5.

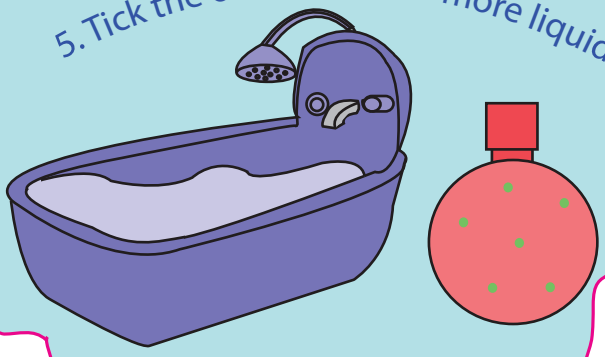

Tick the one that holds more liquid

6.

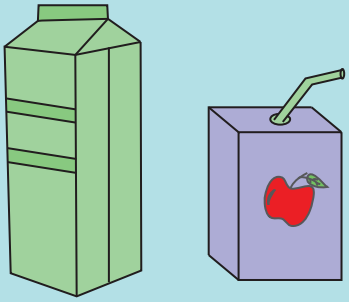

Tick the one that holds less liquid

© mathworksheets4kids.com

More *vs* Less

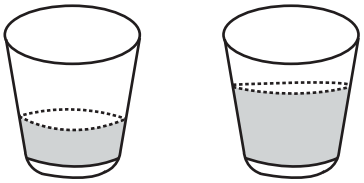

1

Circle the one with more liquid.

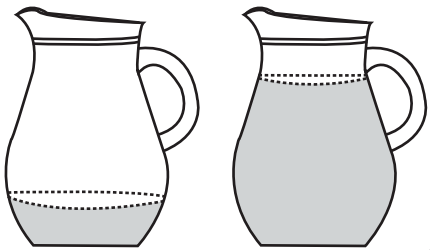

2

Circle the one with less liquid.

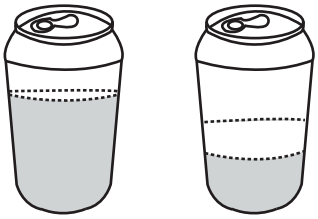

3

Circle the one with less liquid.

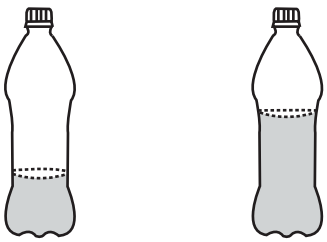

4

Circle the one with more liquid.

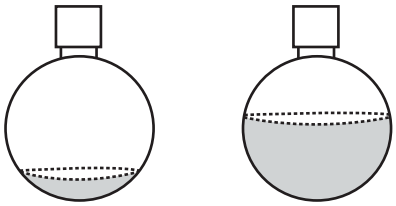

5

Circle the one with less liquid.

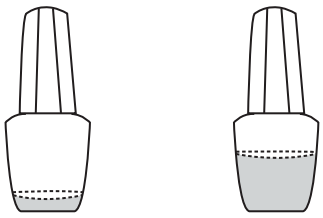

6

Circle the one that has more liquid.

© mathworksheets4kids.com

Coloring - More/Fewer

1)

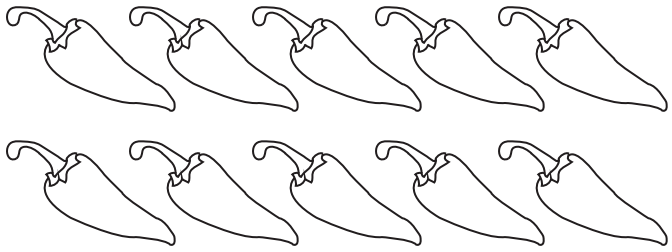

Color fewer than 3 pictures

2)

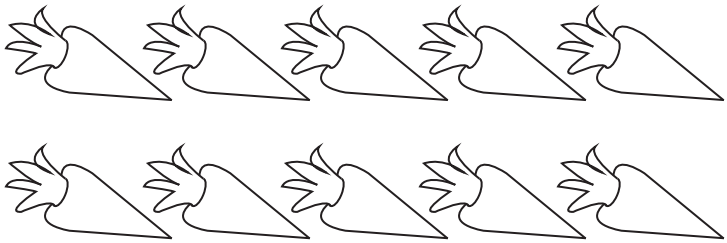

Color more than 5 pictures

3)

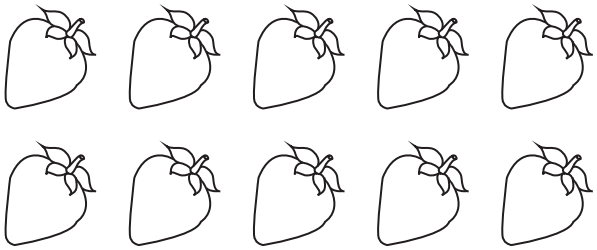

Color more than 2 pictures

4)

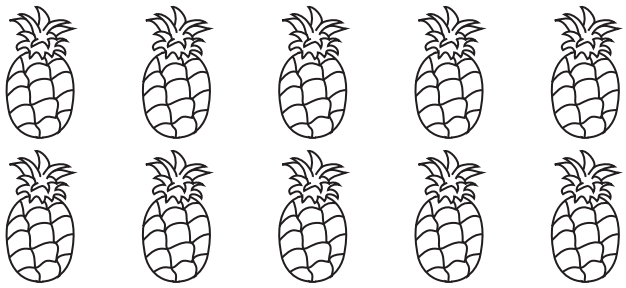

Color fewer than 8 pictures

5)

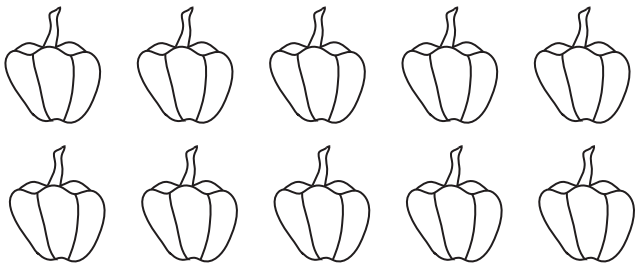

Color more than 7 pictures

6)

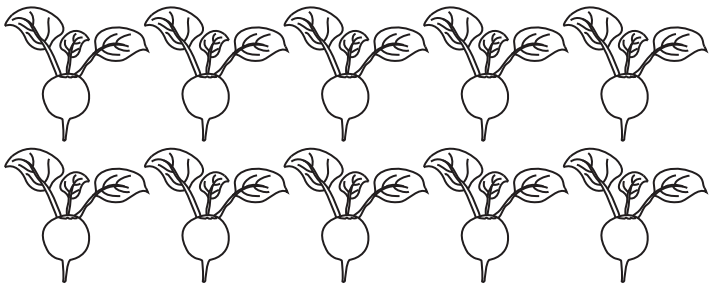

Color more than 3 pictures

7)

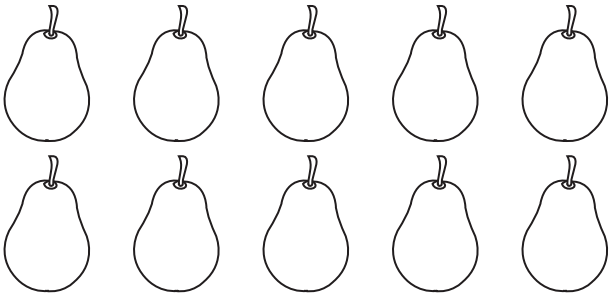

Color fewer than 5 pictures

8)

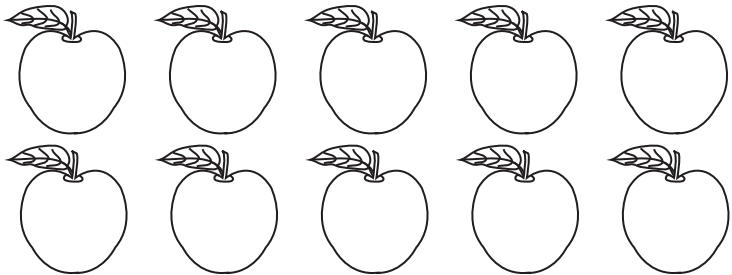

Color more than 4 pictures

© mathworksheets4kids.com

More / Fewer

1)

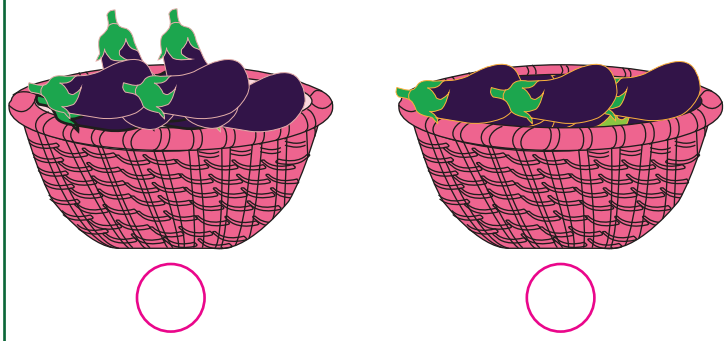

Tick the basket with more eggplants.

2)

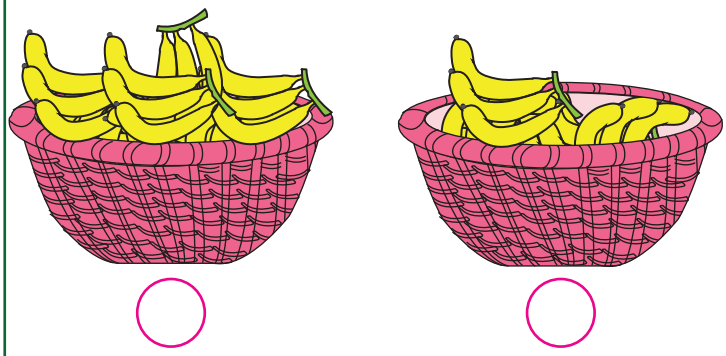

Tick the basket with few bananas.

3)

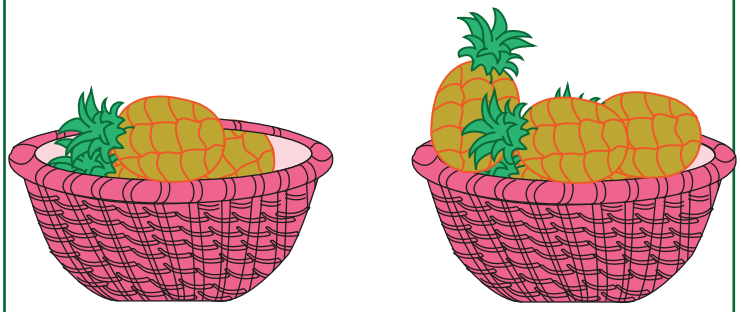

Tick the basket with more pineapples.

4)

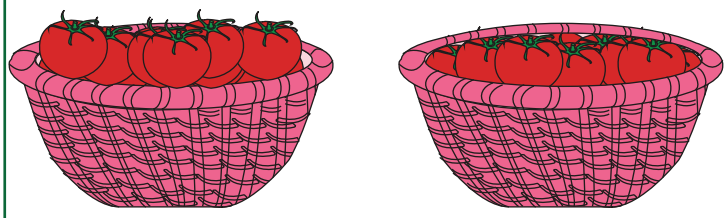

Tick the basket with few tomatoes.

5)

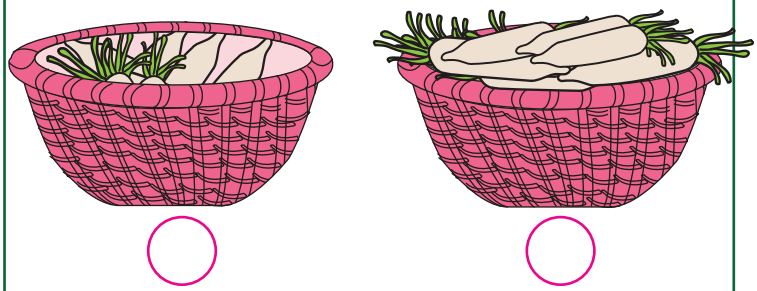

Tick the basket with few radishes.

6)

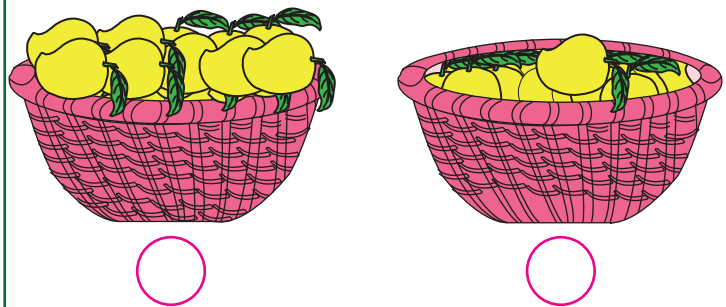

Tick the basket with more mangoes.

© mathworksheets4kids.com

Ordering Sizes

Write 1 to 3 to show the order from fewest to most quantity of items.

1)

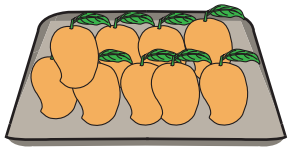

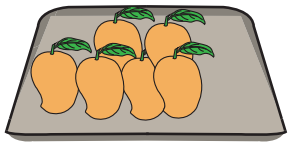

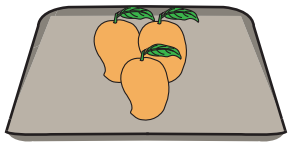

2)

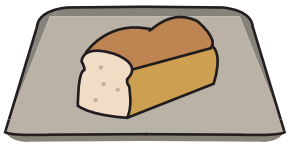

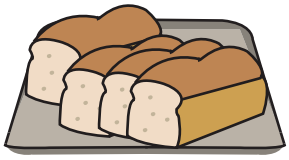

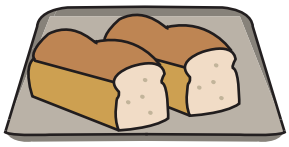

Write 1 to 3 to show the order from most to fewest quantity of items.

3)

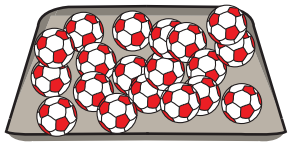

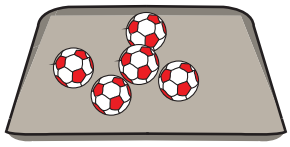

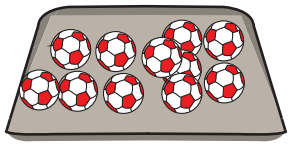

4)

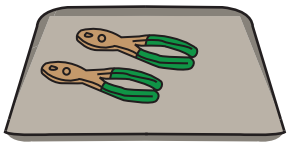

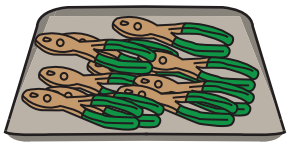

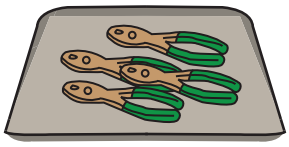

© mathworksheets4kids.com