Name : _____

Long vs Short

Sheet 2

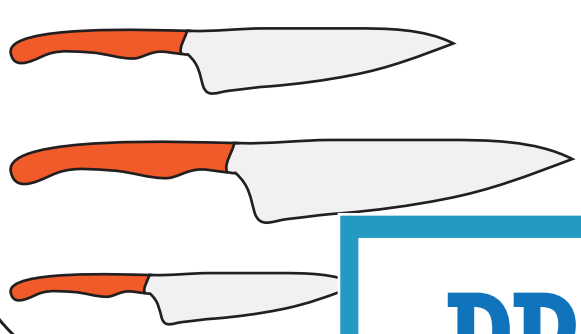

1

Tick the shortest knife.

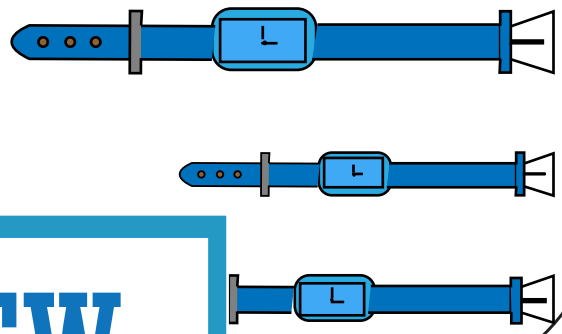

2

Tick the longest watch.

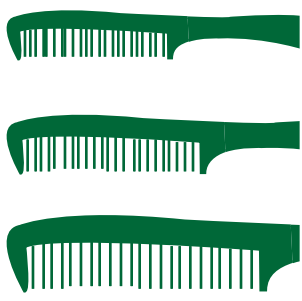

3

Tick the longes

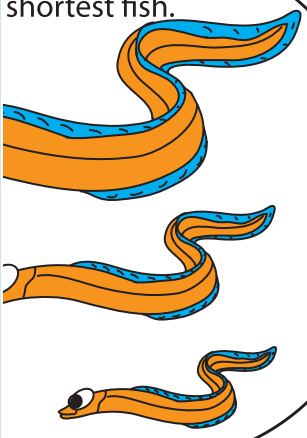

4

shortest fish.

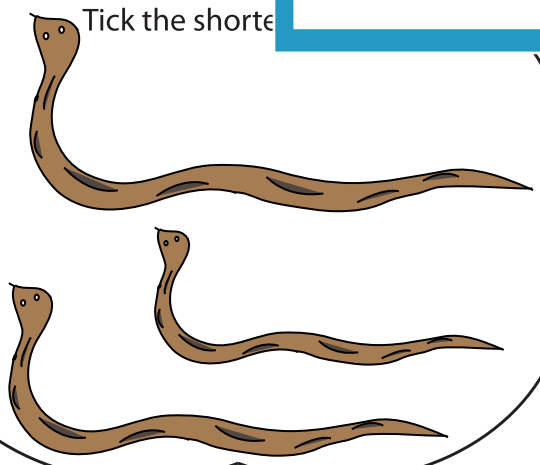

5

Tick the shorte

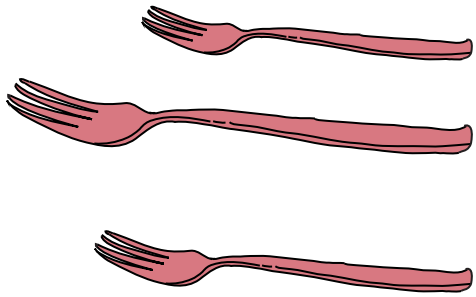

6

longest fork.

PREVIEW

Gain complete access to the largest collection of worksheets in all subjects!

Members, please log in to download this worksheet.

Not a member? Please sign up to gain complete access.

www.mathworksheets4kids.com