Name : _____

Sheet 2

Bar Graph - Favorite Soups

Tom did a survey among his classmates on their favorite soup. Draw a bar graph to represent the data given below. Answer the questions.

Vegetable Soup	Tomato Soup	Chicken Soup	Mushroom Soup
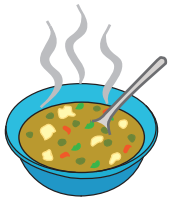	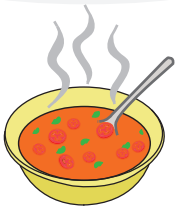	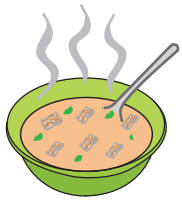	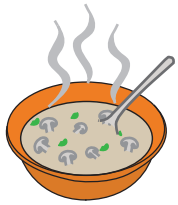
6			8

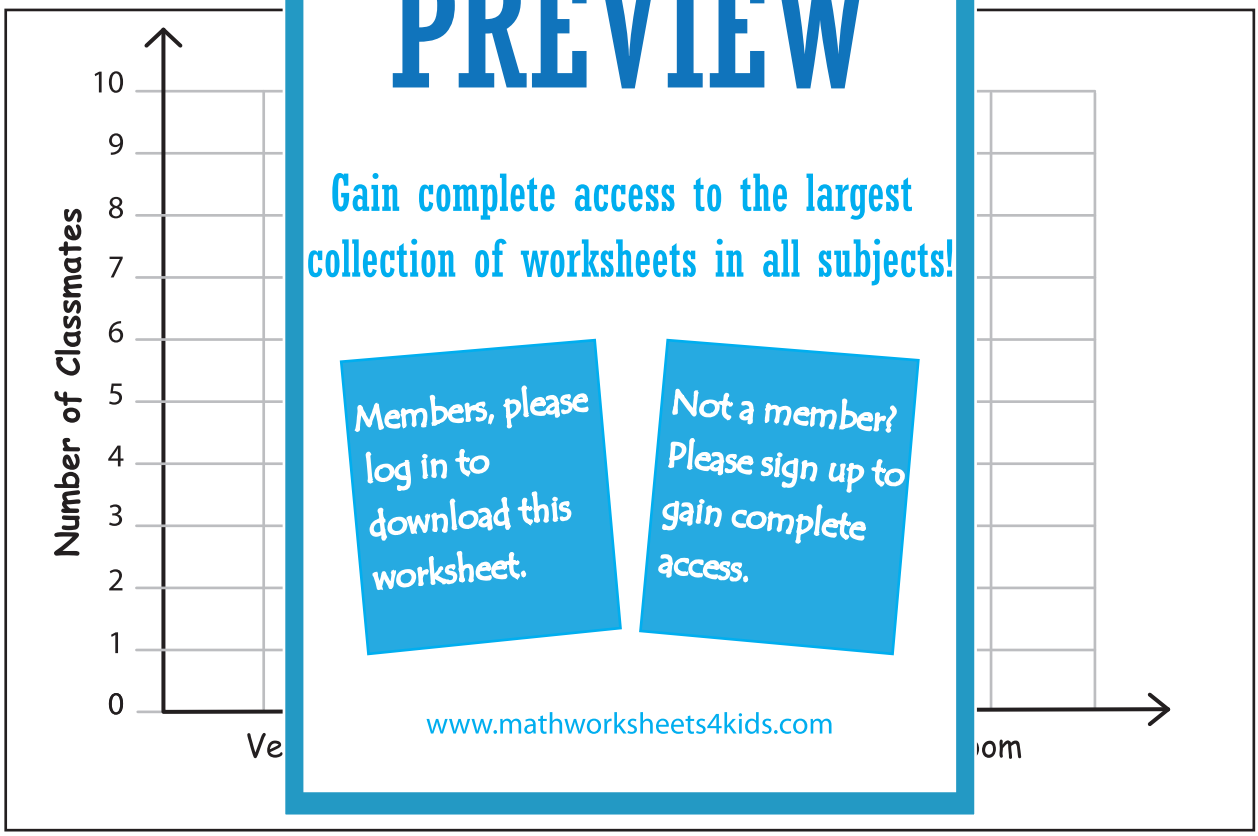

PREVIEW

Gain complete access to the largest collection of worksheets in all subjects!

Members, please log in to download this worksheet.

Not a member? Please sign up to gain complete access.

www.mathworksheets4kids.com

1) Which was the least popular soup? _____

2) How many classmates voted for tomato soup and chicken soup altogether? _____

3) Which soup got the greatest number of votes? _____

4) How many classmates participated in the survey? _____