Name :_____ Score :_____

Whole inches: S1

Measuring Bars

Measure the length of each bar.

1) 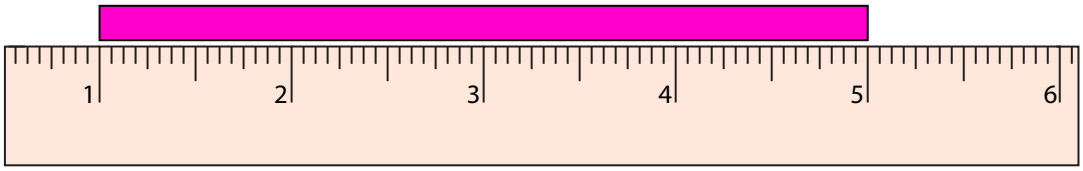

_____ in

2) 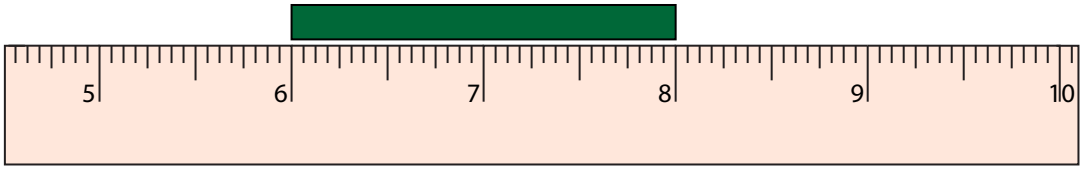

_____ in

3) 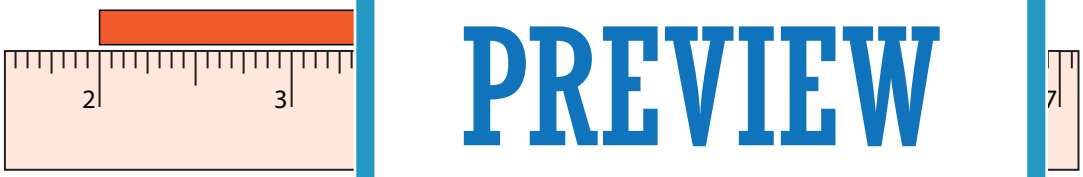

_____ in

4) 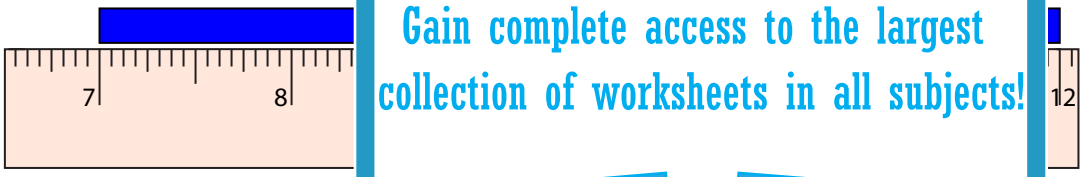

_____ in

5) 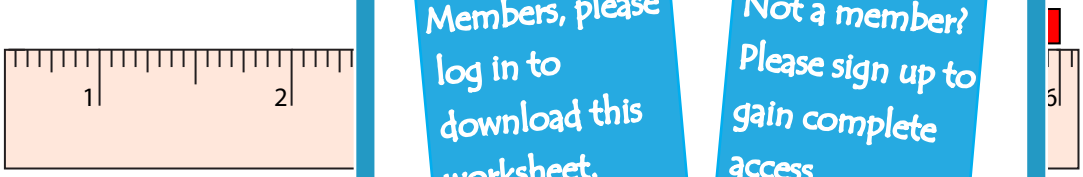

_____ in

6) 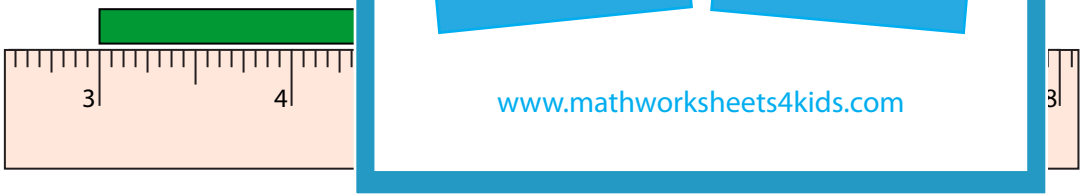

_____ in

7) 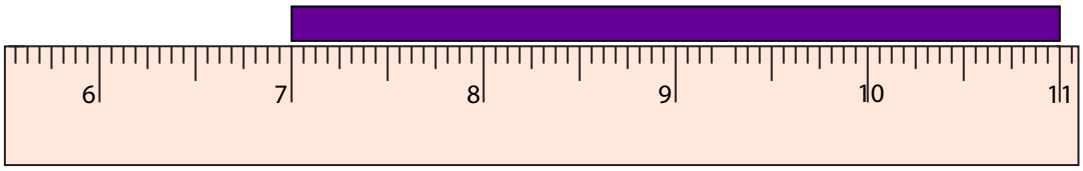

_____ in

8) 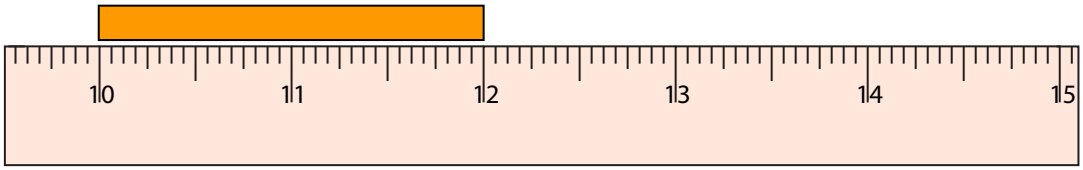

_____ in

PREVIEW

Gain complete access to the largest collection of worksheets in all subjects!

Members, please log in to download this worksheet.

Not a member? Please sign up to gain complete access.

www.mathworksheets4kids.com