Name :_____ Score :_____

Whole Centimeter: S2

Measuring Bars

Measure the length of each bar.

1) 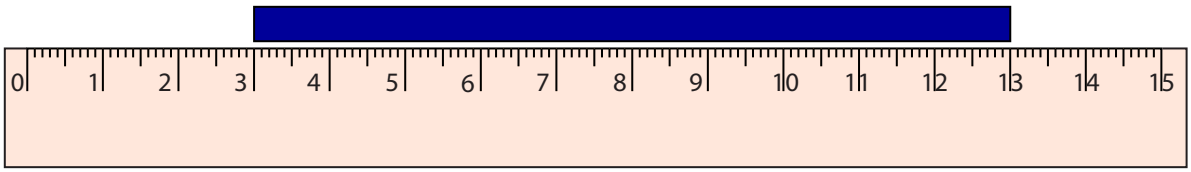

_____ cm

2) 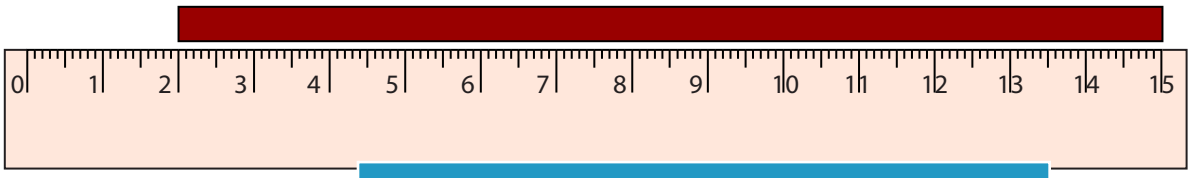

_____ cm

3) 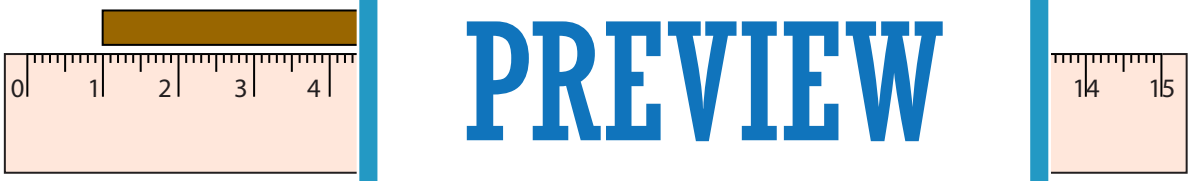

_____ cm

4) 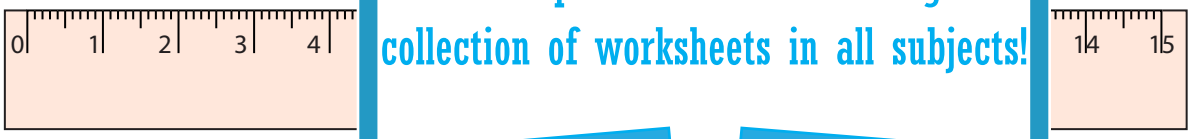

_____ cm

5) 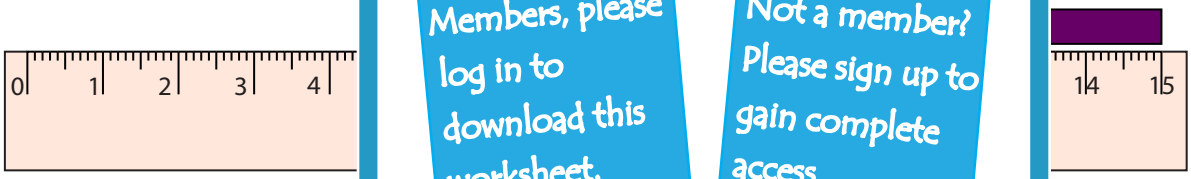

_____ cm

6) 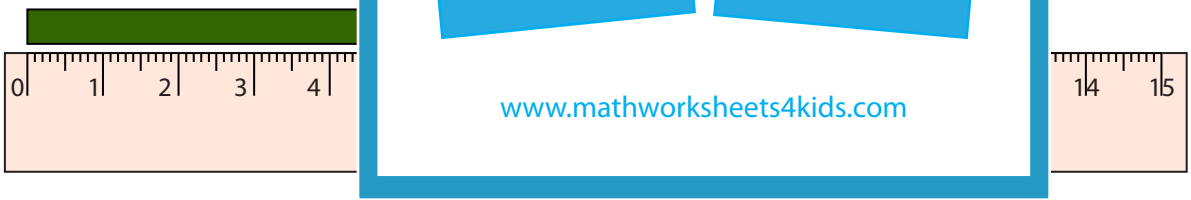

_____ cm

7) 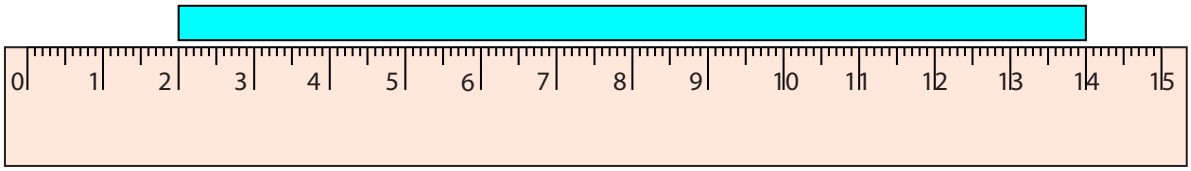

_____ cm

8) 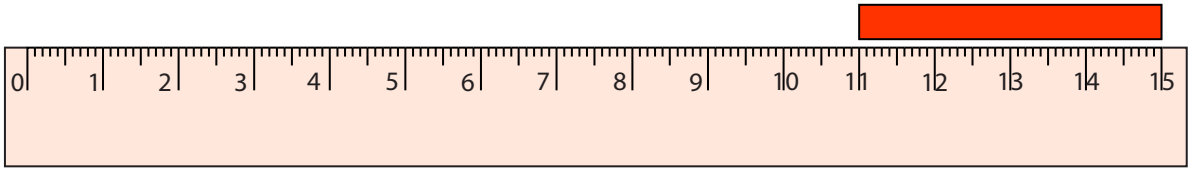

_____ cm

PREVIEW

Gain complete access to the largest collection of worksheets in all subjects!

Members, please log in to download this worksheet.

Not a member? Please sign up to gain complete access.

www.mathworksheets4kids.com