Name : _____ Score : _____

Halves and Quarters: S2

Reading & Marking Ruler

Write the reading shown by the pointer in each problem.

1) 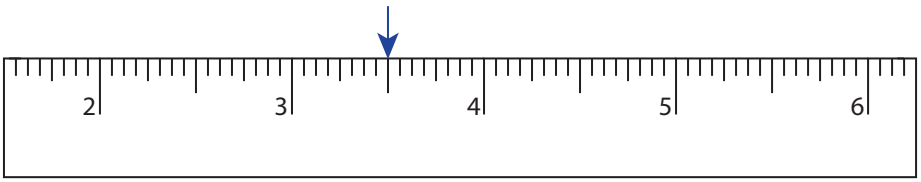

_____ in

2) 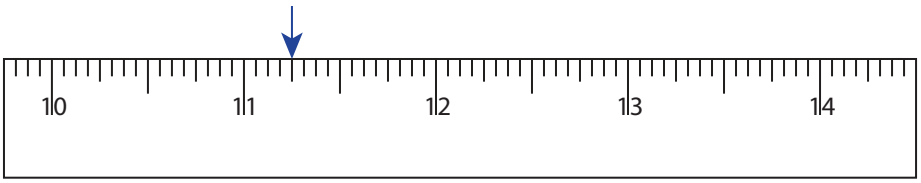

_____ in

3) 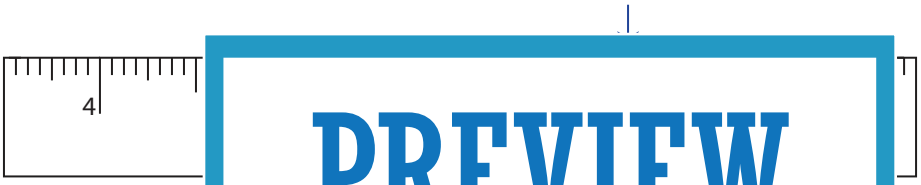

_____ in

4) 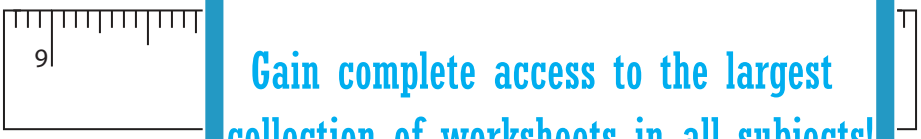

_____ in

Draw the pointer to show

5) $15\frac{1}{2}$ in 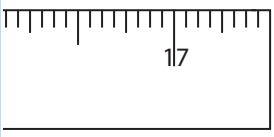

6) $2\frac{3}{4}$ in 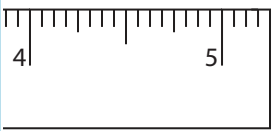

7) $16\frac{1}{2}$ in 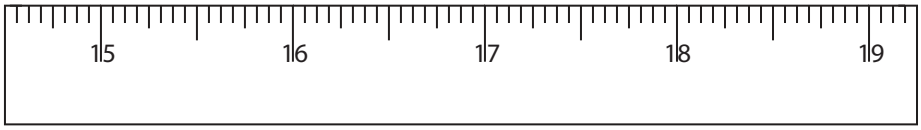

8) $4\frac{1}{4}$ in 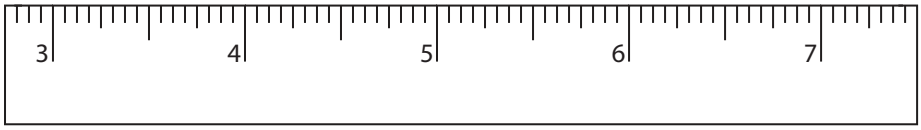

PREVIEW

Gain complete access to the largest collection of worksheets in all subjects!

Members, please log in to download this worksheet.

Not a member? Please sign up to gain complete access.

www.mathworksheets4kids.com