Name : _____

Write: S1

Multiplication Sentence - Area

Write a multiplication sentence for each model.

1)

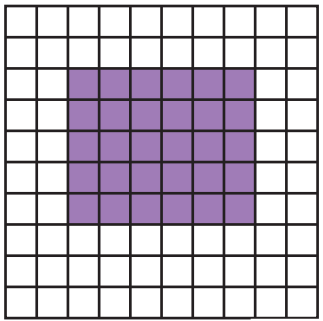

____ × ____ = ____

2)

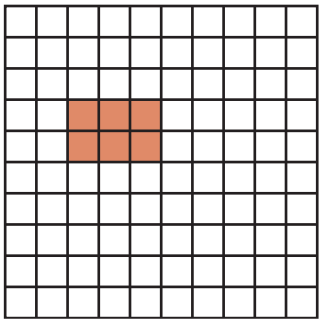

3)

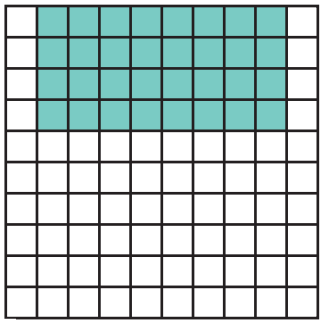

____ × ____ = ____

4)

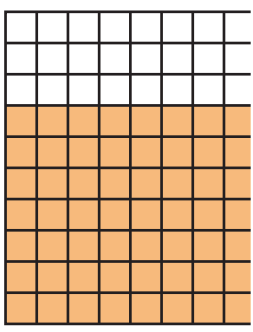

____ × ____ = ____

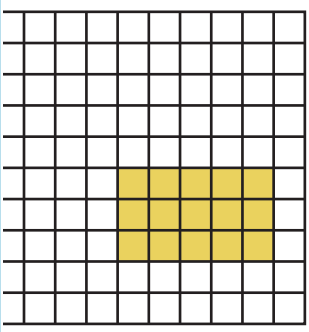

____ × ____ = ____

7)

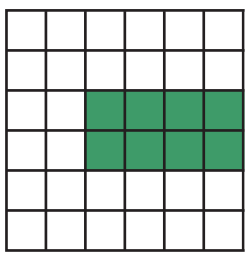

____ × ____ = ____

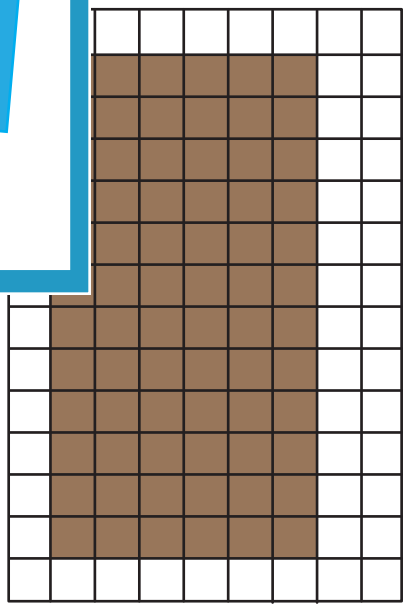

____ × ____ = ____

9)

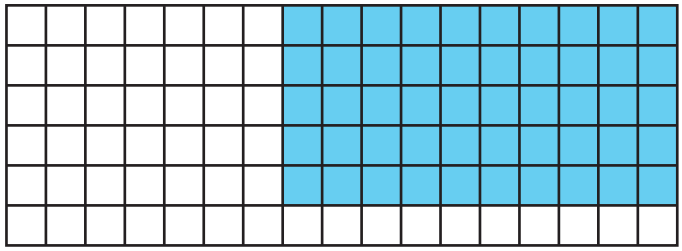

____ × ____ = ____

PREVIEW

Gain complete access to the largest collection of worksheets in all subjects!

Members, please log in to download this worksheet.

Not a member? Please sign up to gain complete access.

www.mathworksheets4kids.com