Name : _____ Score : _____

3-digit: S3

Place Value - Abacus

Write the number formed by each abacus.

1)

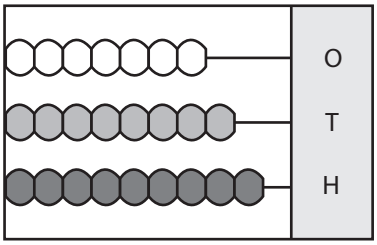

_____

2)

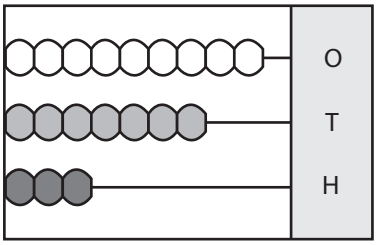

_____

3)

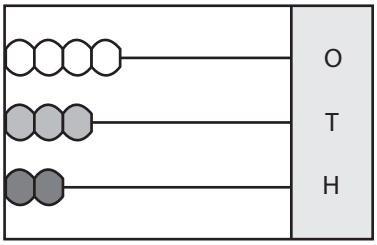

_____

4)

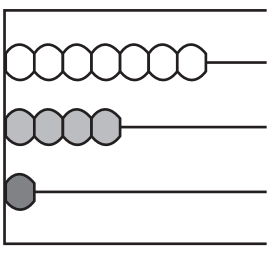

_____

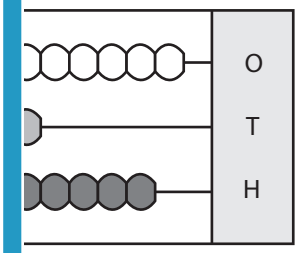

_____

7)

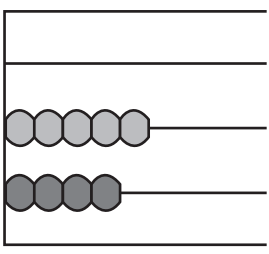

_____

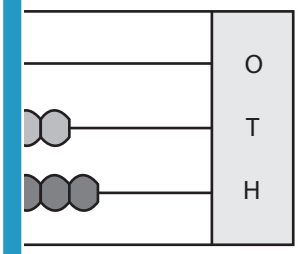

_____

10)

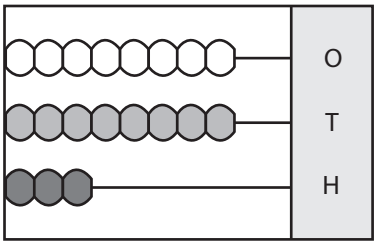

_____

11)

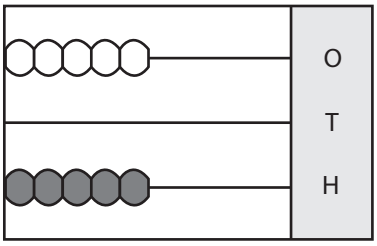

_____

12)

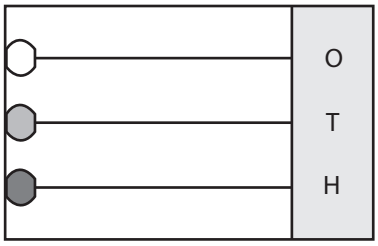

_____

PREVIEW

Gain complete access to the largest collection of worksheets in all subjects!

Members, please log in to download this worksheet.

Not a member? Please sign up to gain complete access.

www.mathworksheets4kids.com

Name : _____ Answer key Score : _____

3-digit: S3

Place Value - Abacus

Write the number formed by each abacus.

1)

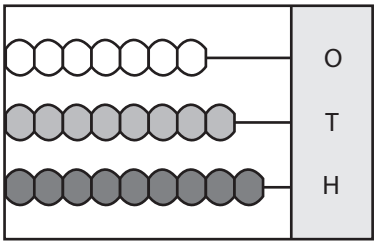

987

2)

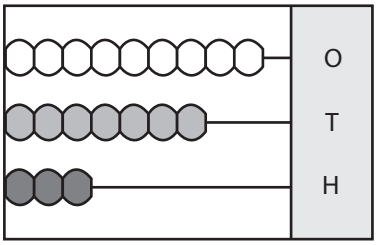

379

3)

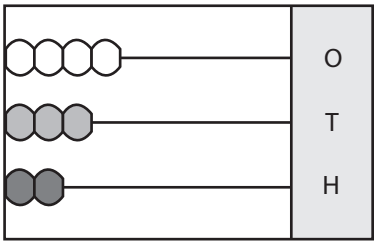

234

4)

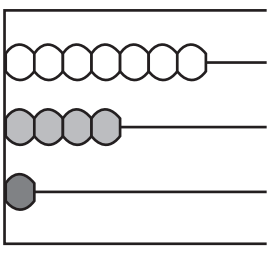

147

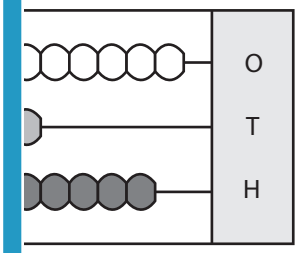

849

7)

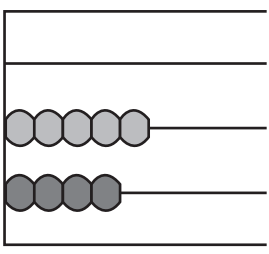

450

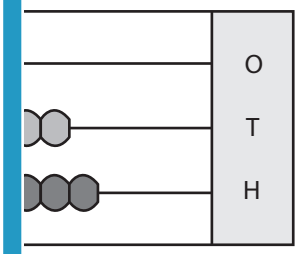

651

10)

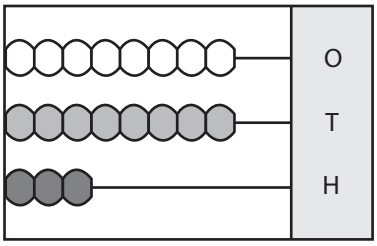

388

11)

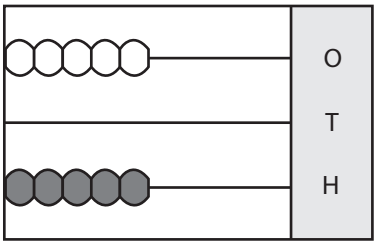

505

12)

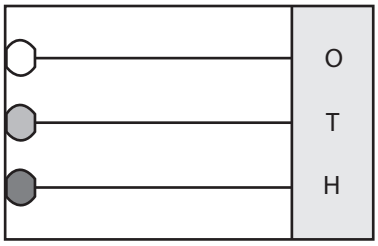

111

PREVIEW

Gain complete access to the largest collection of worksheets in all subjects!

Members, please log in to download this worksheet.

Not a member? Please sign up to gain complete access.

www.mathworksheets4kids.com