Name : _____ Score : _____

Sheet 5

## Hundreds & Tens

How many hundreds can you form? Also find the tens that left over.

1) 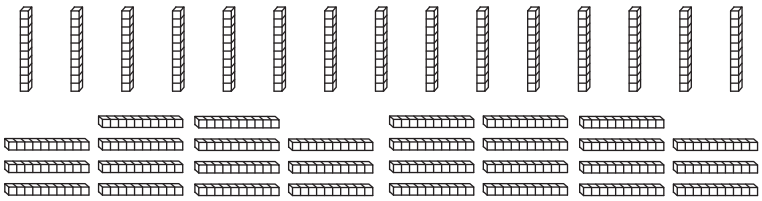

_____hundreds _____tens

2) 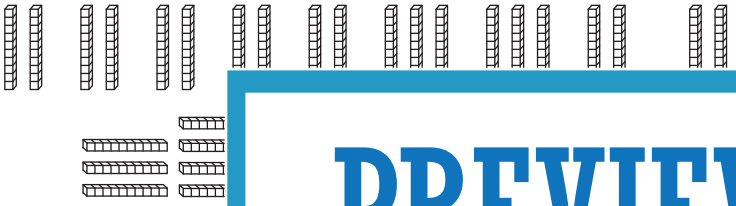

undreds _____tens

3) 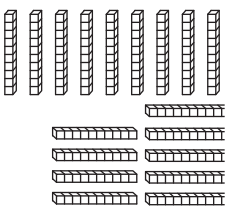

undreds _____tens

4) 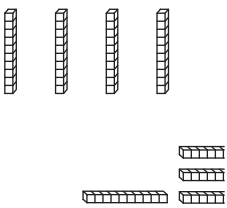

undreds _____tens

5) 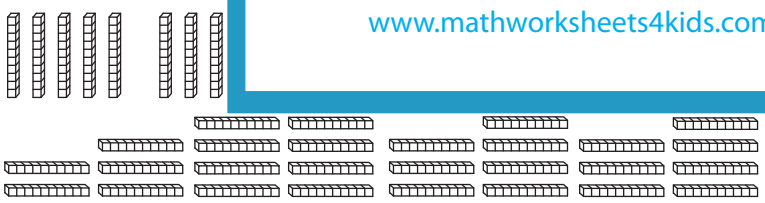

_____undreds _____tens

6) 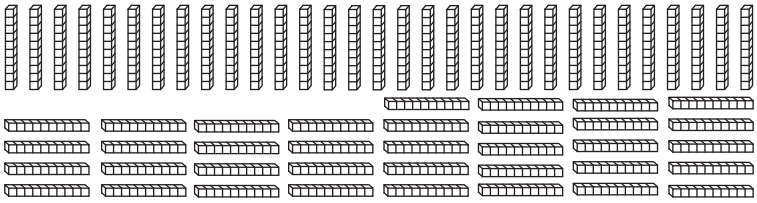

_____hundreds _____tens

PREVIEW

Gain complete access to the largest collection of worksheets in all subjects!

Members, please log in to download this worksheet.

Not a member? Please sign up to gain complete access.

www.mathworksheets4kids.com

Name : _____ Score : _____

**Answer key**

Sheet 5

## Hundreds & Tens

How many hundreds can you form? Also find the tens that left over.

1) 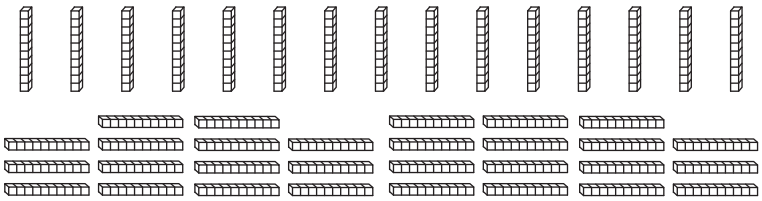

4 hundreds 4 tens

2) 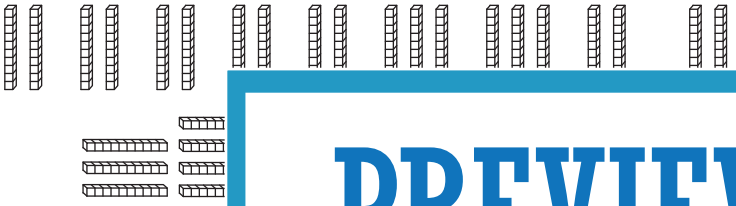

undreds 9 tens

3) 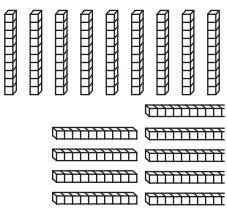

undreds 1 tens

4) 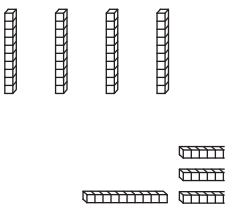

undreds 3 tens

5) 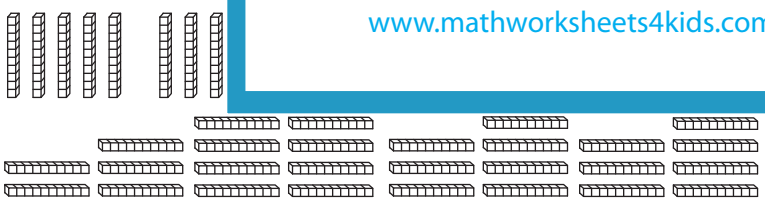

undreds 2 tens

6) 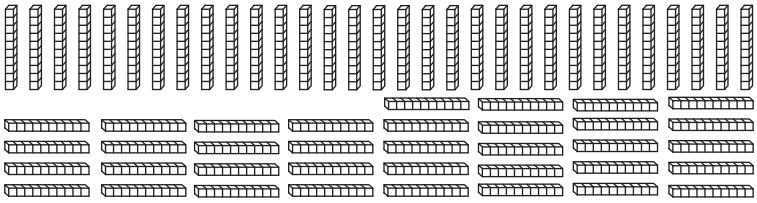

6 hundreds 7 tens

PREVIEW

Gain complete access to the largest collection of worksheets in all subjects!

Members, please log in to download this worksheet.

Not a member? Please sign up to gain complete access.

www.mathworksheets4kids.com