Name : _____ Score : _____

ES3

Measuring Weight - Metric Units

Measure the weight of each object.

1)

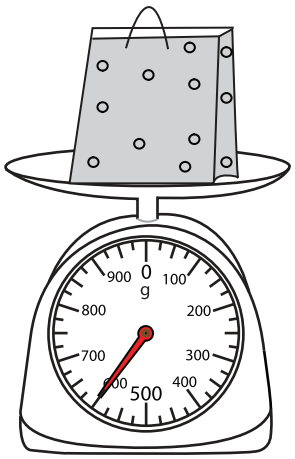

_____

2)

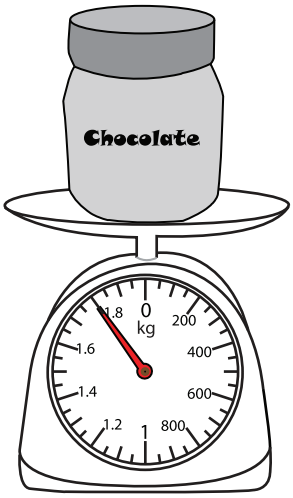

3)

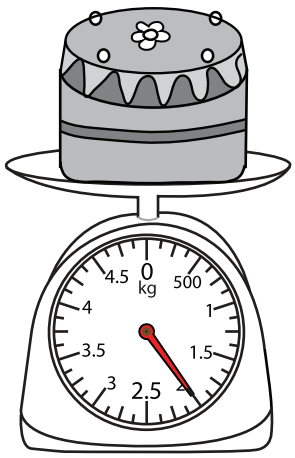

_____ kg

4)

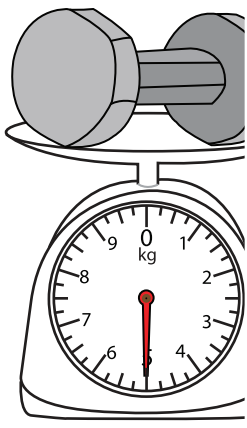

_____

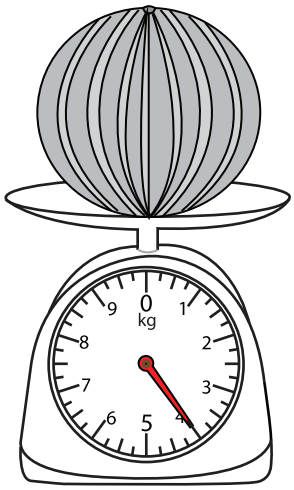

_____ kg

7)

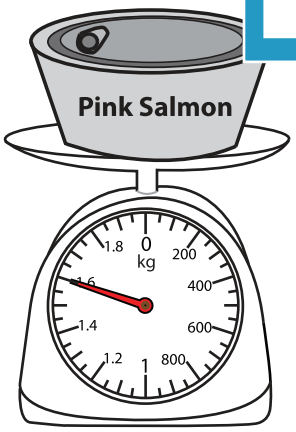

_____ kg

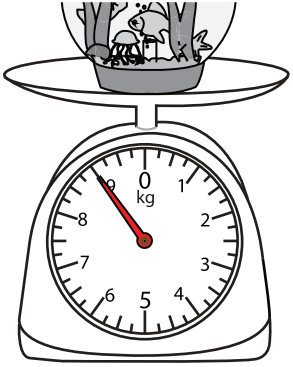

_____ kg

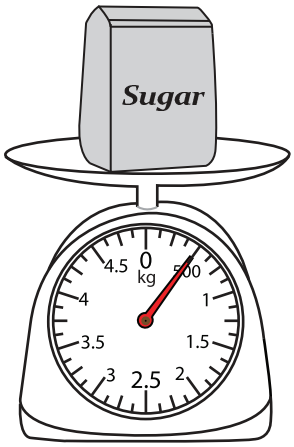

_____ g

PREVIEW

Gain complete access to the largest collection of worksheets in all subjects!

Members, please log in to download this worksheet.

Not a member? Please sign up to gain complete access.

www.mathworksheets4kids.com