Name : _____

# Counting Coins & Bills

Up to $10: S3

Count the money and write the total amount.

1) 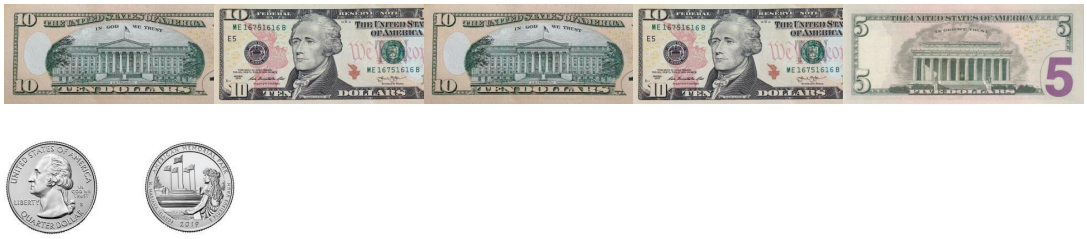

_____

2) 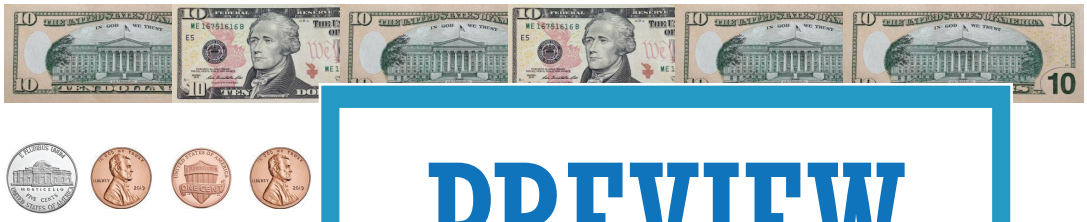

_____

3) 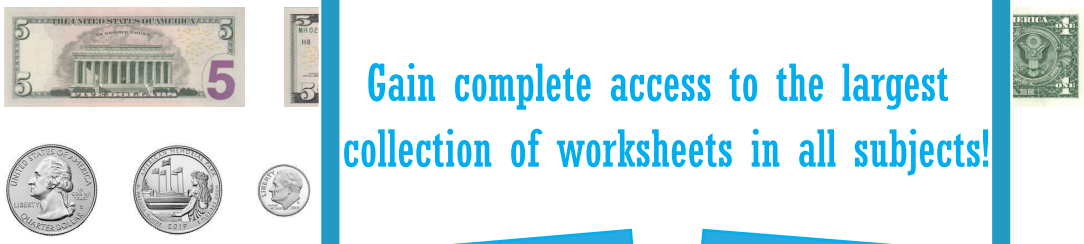

_____

4) 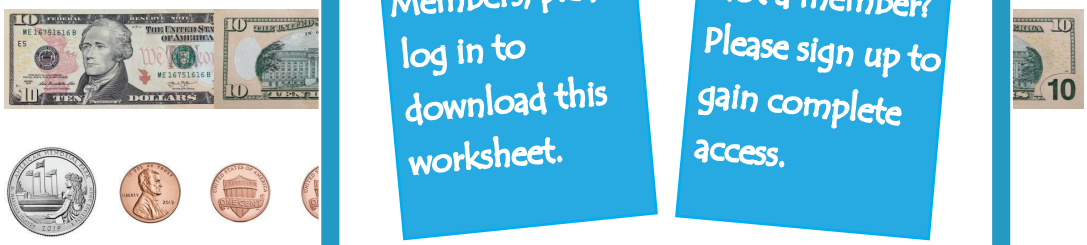

_____

5) 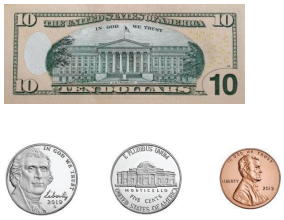

_____

6) 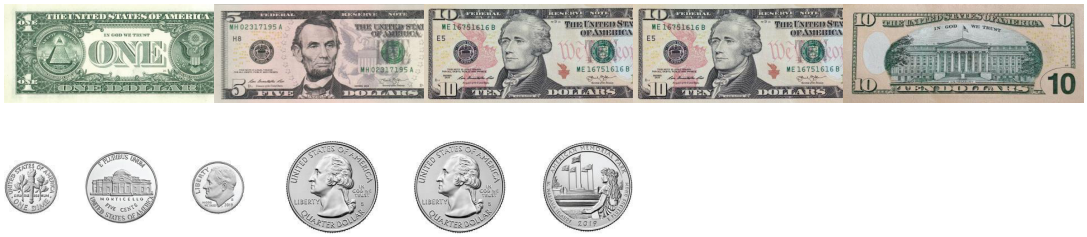

_____

PREVIEW

Gain complete access to the largest collection of worksheets in all subjects!

Members, please log in to download this worksheet.

Not a member? Please sign up to gain complete access.

www.mathworksheets4kids.com