Name : _____

Sheet 2

Buying with Bills and Coins

Buy each item using as few bills and coins as possible.

1) 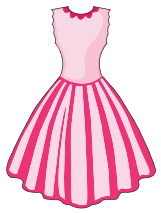

$92.60

2) 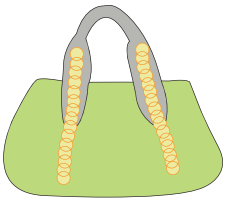

$40.56

3) 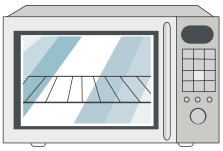

$170.07

4) 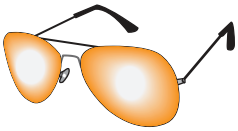

$39.50

5) 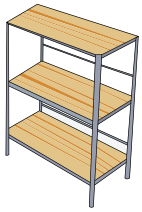

$63.76

PREVIEW

Gain complete access to the largest collection of worksheets in all subjects!

Members, please log in to download this worksheet.

Not a member? Please sign up to gain complete access.

www.mathworksheets4kids.com