Name : _____

Sheet 3

Buying with Bills and Coins

Buy each item using as few bills and coins as possible.

1) 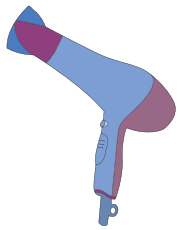

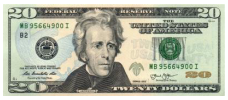

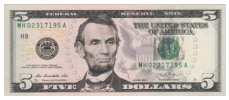

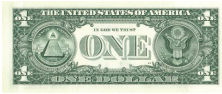

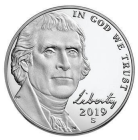

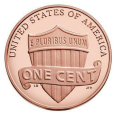

$27.39

2) 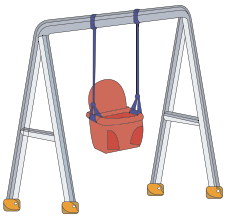

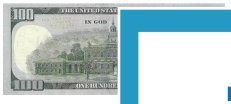

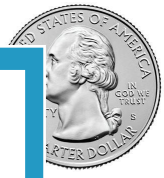

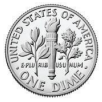

$152.60

3) 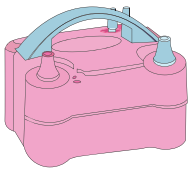

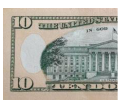

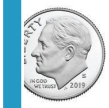

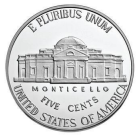

$33.65

4) 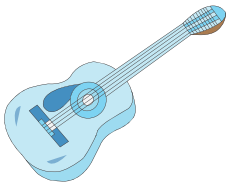

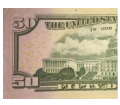

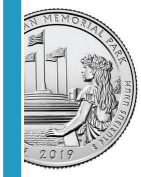

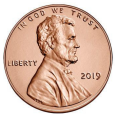

$72.52

5) 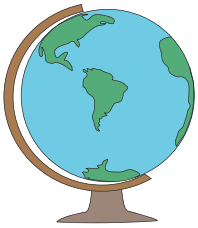

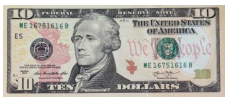

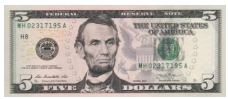

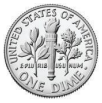

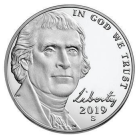

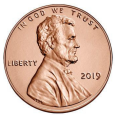

$20.49

PREVIEW

Gain complete access to the largest collection of worksheets in all subjects!

Members, please log in to download this worksheet.

Not a member? Please sign up to gain complete access.

www.mathworksheets4kids.com