Name : _____

Division Models

Sheet 1

A)

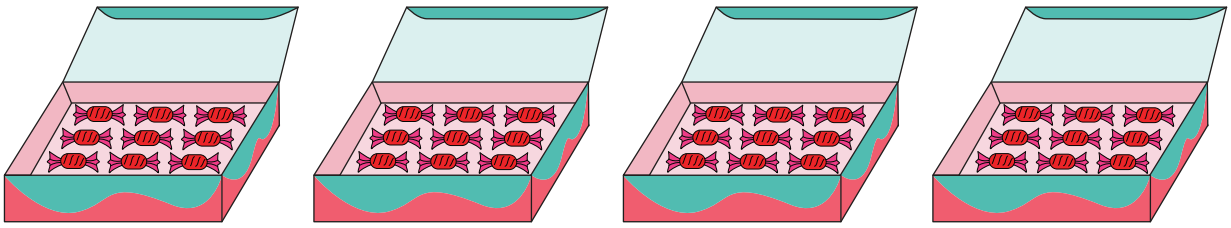

1) How many candies are there in all?

_____ candies

2) How many candies are there in each box?

_____ ca

3) How many boxes

_____ b

4) Write a division s

_____ ÷

PREVIEW

Gain complete access to the largest collection of worksheets in all subjects!

Members, please log in to download this worksheet.

Not a member? Please sign up to gain complete access.

www.mathworksheets4kids.com

B)

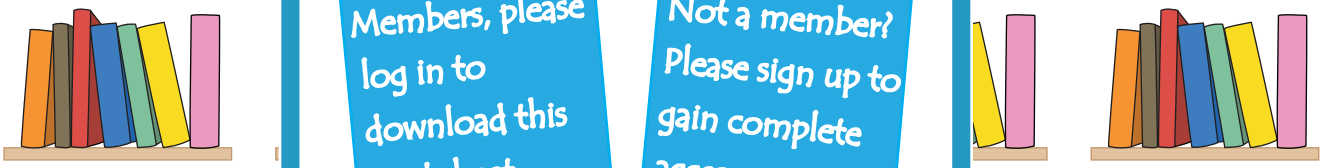

1) How many book

_____ b

2) How many books are there in each shelf?

_____ books

3) How many book shelves are there?

_____ book shelves

4) Write a division sentence to describe the model.

_____ ÷ _____ = _____