Name : _____

Division - Unit Price

Sheet 2

Find the price of each individual item in the package.

1) 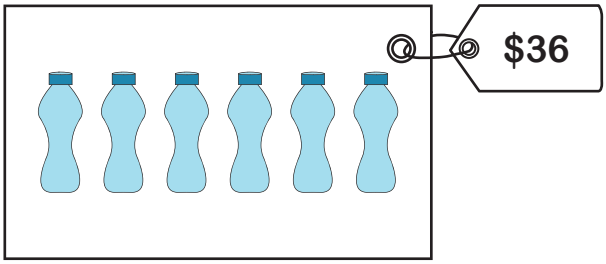

36 ÷ _____ = 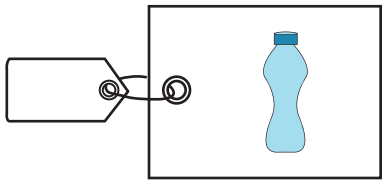

2) 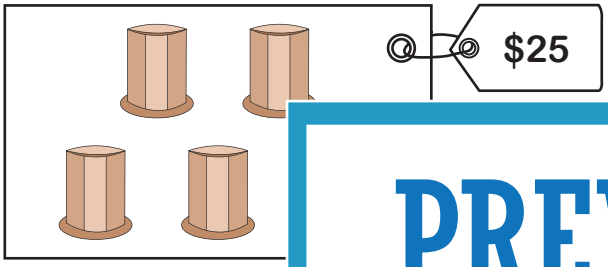

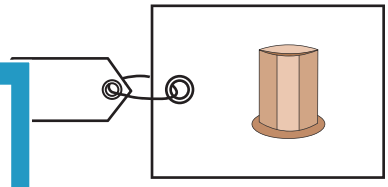

3) 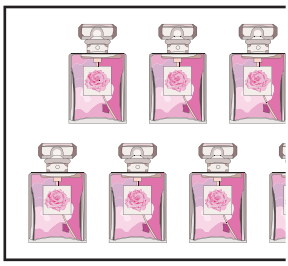

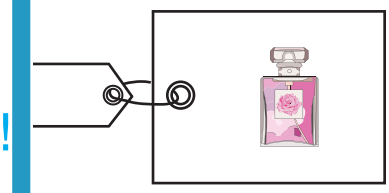

4) 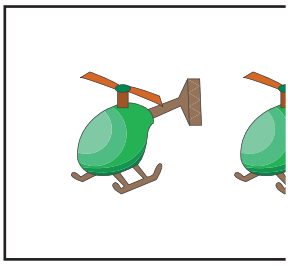

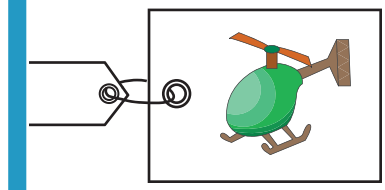

5) 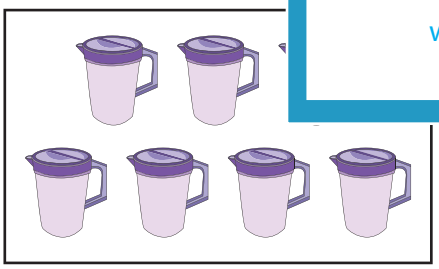

21 ÷ _____ = 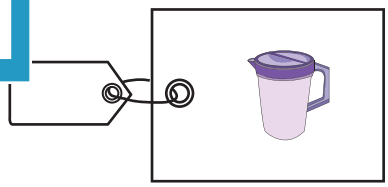

PREVIEW

Gain complete access to the largest collection of worksheets in all subjects!

Members, please log in to download this worksheet.

Not a member? Please sign up to gain complete access.

www.mathworksheets4kids.com

6) A pack of candies costs $12. If there are 3 candies in the pack, what is the price of each candy?

_____