Name : _____

Sides of a Rectangle

Sheet 1

Find the length of the remaining sides of each rectangle.

1)

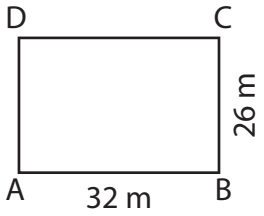

CD = _____ ; _____

2)

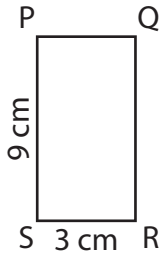

; QR = _____

3)

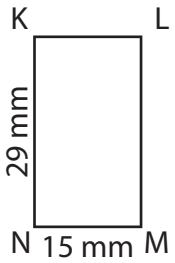

LM = _____ ;

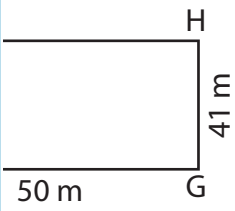

_____ ; EH = _____

5)

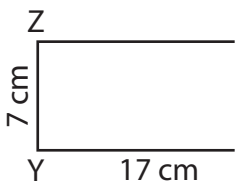

WX = _____ ; WZ = _____

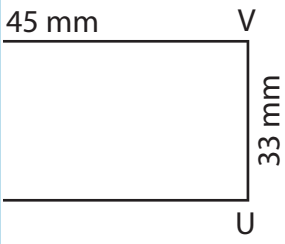

TU = _____ ; TW = _____

PREVIEW

Gain complete access to the largest collection of worksheets in all subjects!

Members, please log in to download this worksheet.

Not a member? Please sign up to gain complete access.

www.mathworksheets4kids.com

7)

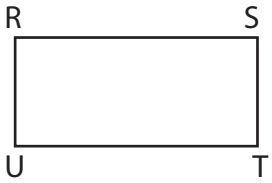

The lengths of $\overline{RS}$ and $\overline{ST}$ of a rectangle RSTU are 7 cm and 5 cm respectively. Find TU and RU.

_____