Name : _____

# Types of Polygons

Regular: S4

Write the number of sides and name each polygon.

1)

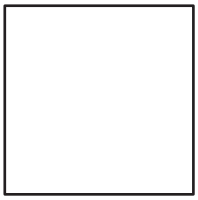

Number of sides _____

Polygon type _____

2)

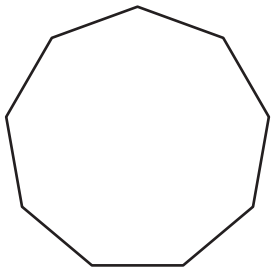

Number of sides _____

Polygon type _____

3)

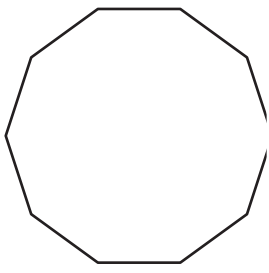

4)

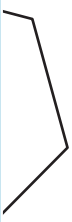

Number of sides _____

Polygon type _____

5)

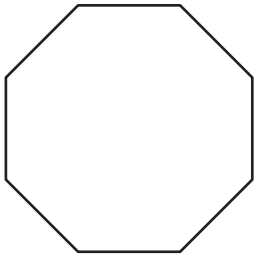

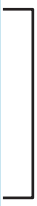

Number of sides _____

Polygon type _____

7)

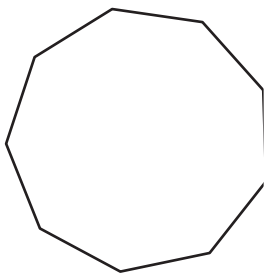

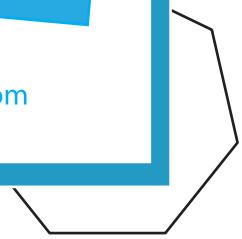

Number of sides _____

Polygon type _____

9)

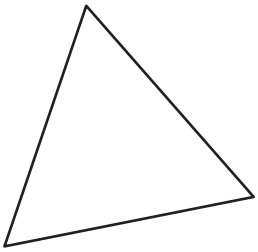

Number of sides _____

Polygon type _____

10)

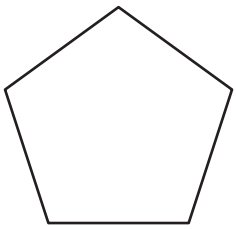

Number of sides _____

Polygon type _____

PREVIEW

Gain complete access to the largest collection of worksheets in all subjects!

Members, please log in to download this worksheet.

Not a member? Please sign up to gain complete access.

www.mathworksheets4kids.com