Name : _____

Bar Graph - Ice-Cream Flavors

Sheet 2

Mrs. Barbara, a third-grade teacher, recorded data on her students' favorite ice-cream flavors. Read the data and draw a bar graph. Answer the questions.

Chocolate	Pistachio	Vanilla	Strawberry	Butterscotch
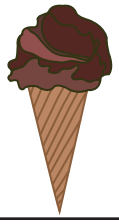	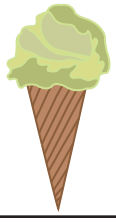	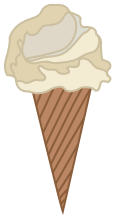	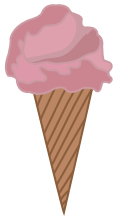	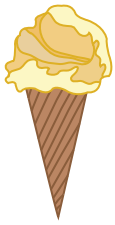
36	16	12	32	24

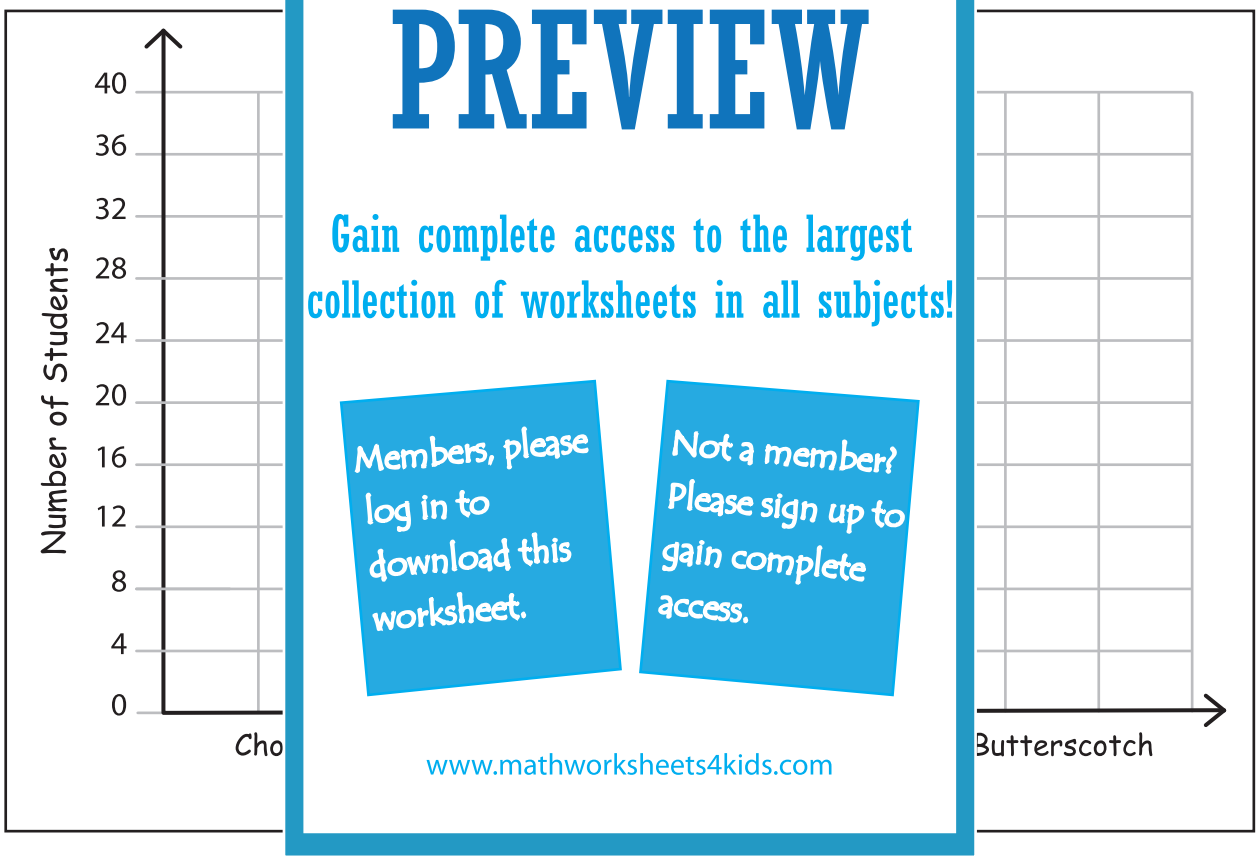

PREVIEW

Gain complete access to the largest collection of worksheets in all subjects!

Members, please log in to download this worksheet.

Not a member? Please sign up to gain complete access.

www.mathworksheets4kids.com

1) Which was more popular: chocolate or butterscotch? _____

2) How many fewer children liked pistachio than strawberry _____

3) Which flavor was the third most popular?

☐ Chocolate ☐ Pistachio ☐ Vanilla ☐ Strawberry ☐ Butterscotch

4) How many children participated in the survey? _____