Name : _____

Sheet 2

Making the Right Choice

Store 1 and Store 2 offer same products at different prices. Compare the price and figure out how much James saved or lost.

Store 1	Store 2
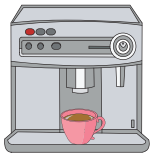 $22.48	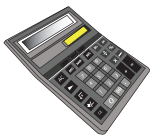 $11.46
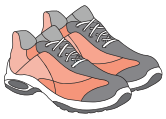 $35.96	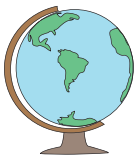 $18.08
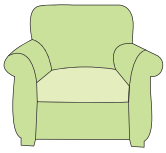 $75.40	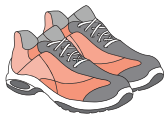 $36.68
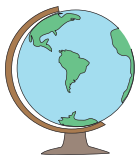 $17.59	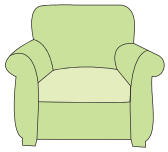 $75.58

Item			Amount Lost
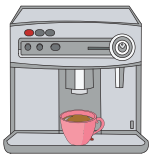			
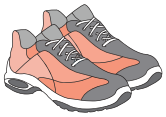			
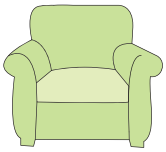			
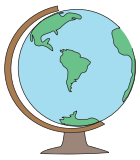	1		
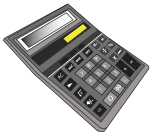	2		

PREVIEW

Gain complete access to the largest collection of worksheets in all subjects!

Members, please log in to download this worksheet.

Not a member? Please sign up to gain complete access.

www.mathworksheets4kids.com