Name : _____

Perimeter of a Square

T1L2S5

Find the perimeter of each square.

1)

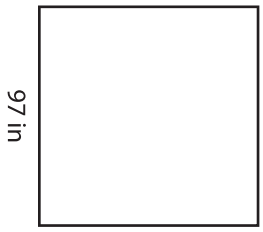

Perimeter = _____

2)

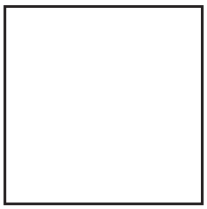

3)

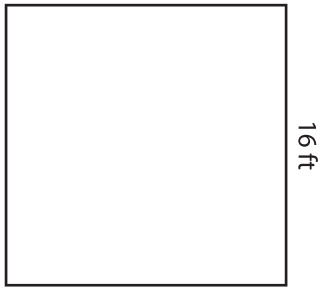

rimeter = _____

PREVIEW

Gain complete access to the largest collection of worksheets in all subjects!

Members, please log in to download this worksheet.

Not a member? Please sign up to gain complete access.

www.mathworksheets4kids.com

4)

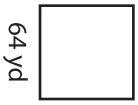

Perimeter = _____

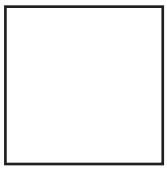

rimeter = _____

7)

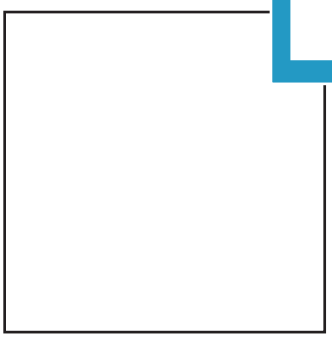

Perimeter = _____

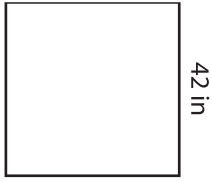

Perimeter = _____

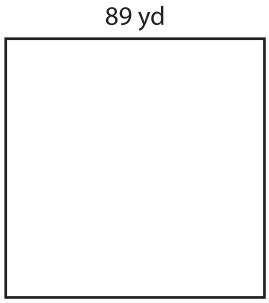

Perimeter = _____