Name : _____

Positive: S3

Showing Route

Help each person reach the destination by plotting the points and connecting them.

1)

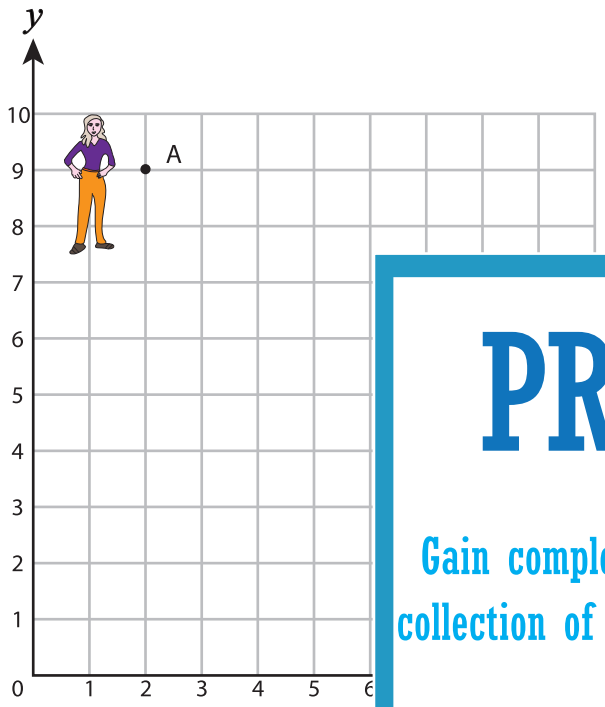

(5, 9), (5, 7), (6, 7), (6, 4), (6, 1)

2)

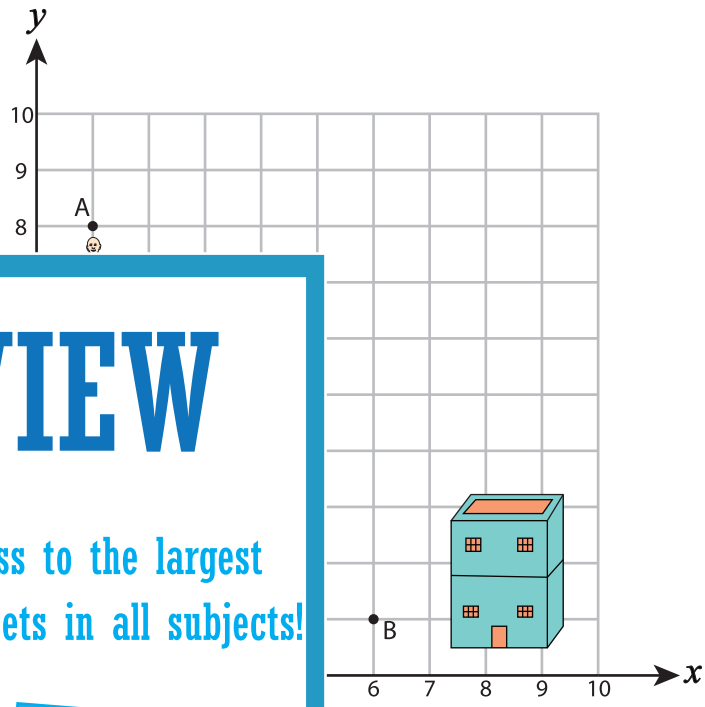

(2, 8), (2, 6), (4, 6), (4, 2), (6, 2)

3)

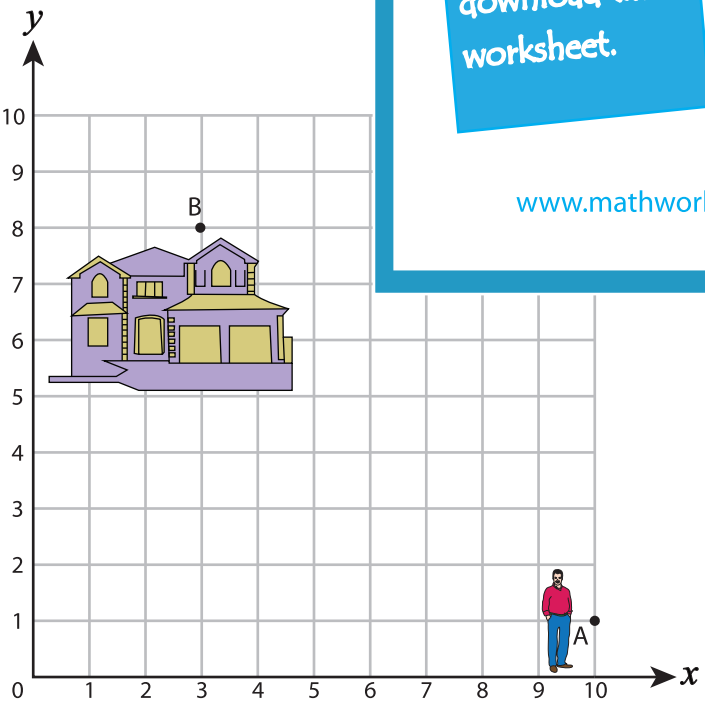

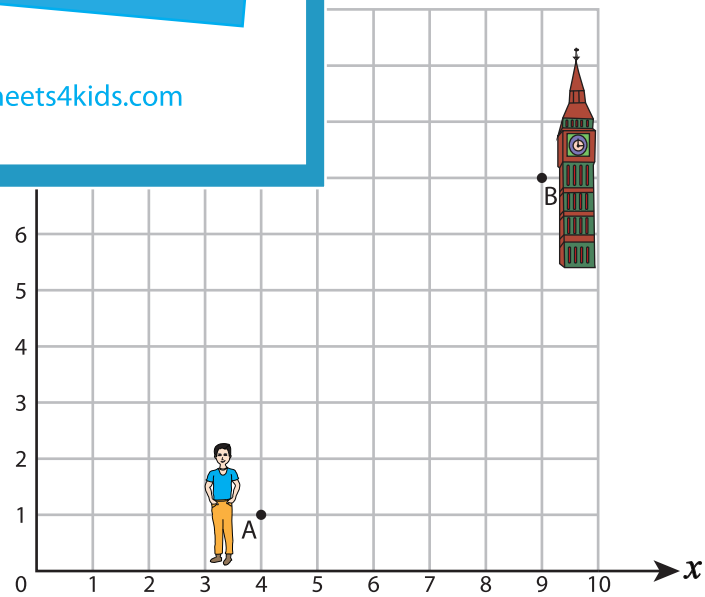

(10, 3), (8, 3), (8, 6), (5, 6 ... 8, 6), (8, 7)

PREVIEW

Gain complete access to the largest collection of worksheets in all subjects!

Members, please log in to download this worksheet.

Not a member? Please sign up to gain complete access.

www.mathworksheets4kids.com