Name : _____

Addition Sentence - Tenths

No regrouping: S1

Tens	Ones	Tenths

1) 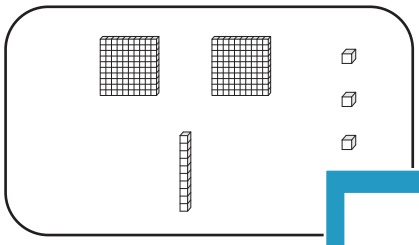 + 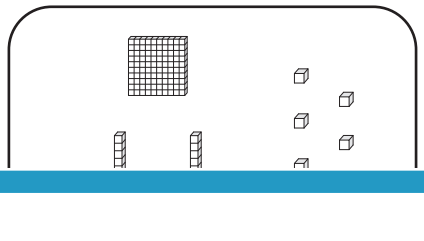 = 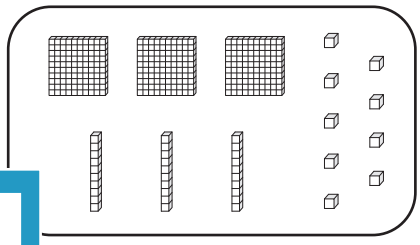

_____ _____

2) 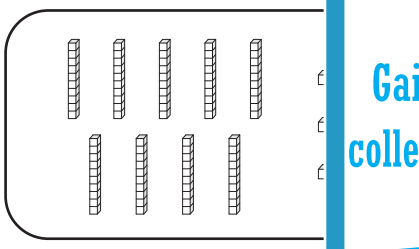 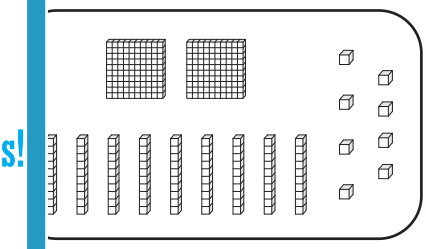

_____ _____

3) 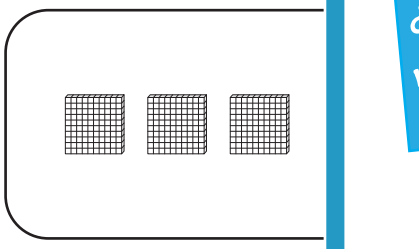 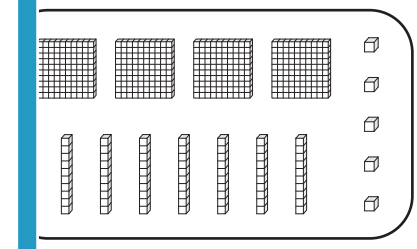

_____ _____ _____

4) 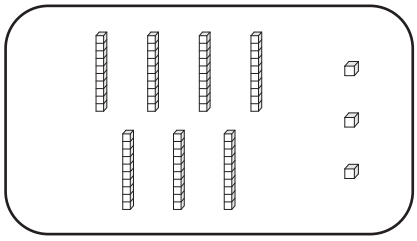 + 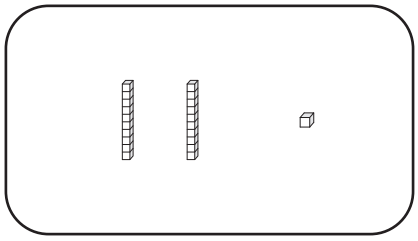 = 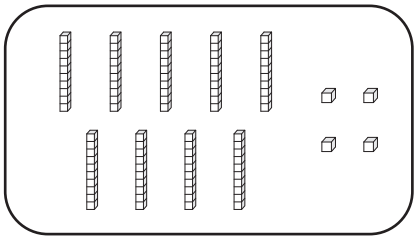

_____ + _____ = _____

PREVIEW

Gain complete access to the largest collection of worksheets in all subjects!

Members, please log in to download this worksheet.

Not a member? Please sign up to gain complete access.

www.mathworksheets4kids.com